Precalculus Practice N.CN.B.4: Graphing Complex Numbers

www.jmap.org

NAME:_____

1.

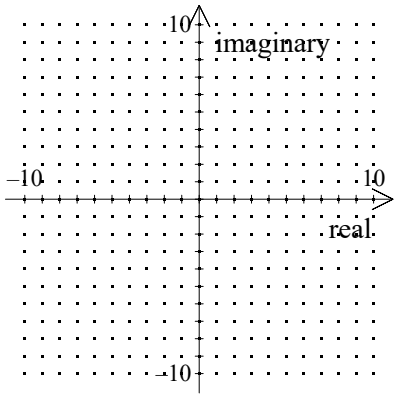

Graph the complex number. $-2+2i$

[1] _____

2.

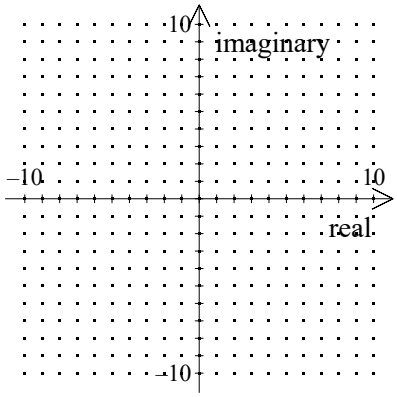

Graph the complex number. $4+7i$

[2] _____

3.

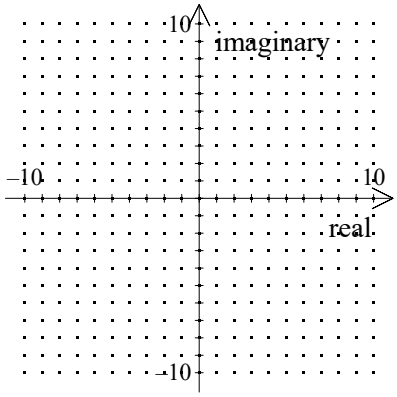

Graph the complex number. $9+9i$

[3] _____

4.

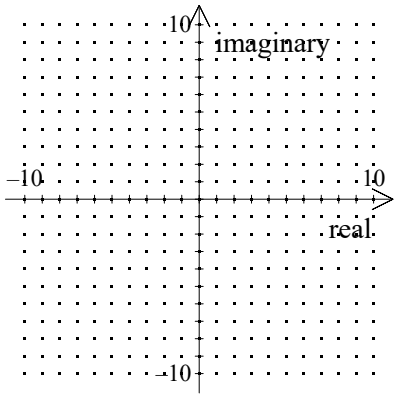

Graph the complex number. $-1+9i$

[4] _____

5.

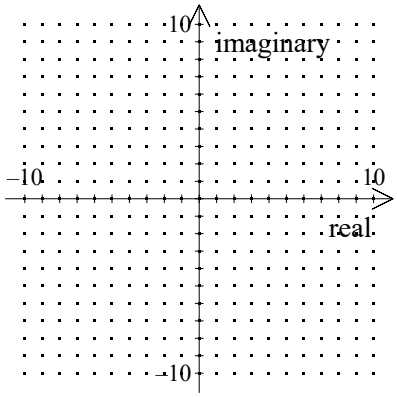

Graph the complex number. $5-8i$

[5] _____

6.

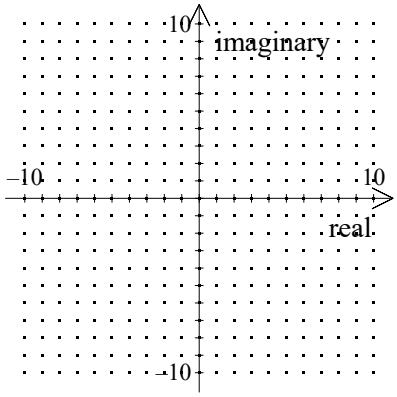

Graph the complex number. $3-6i$

[6] _____

 NAME:_____

7.

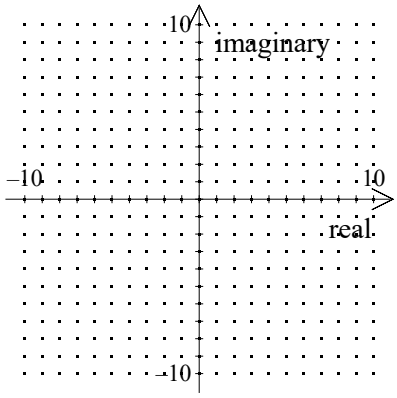

Graph the complex number. $-1-6i$

[7] _____

8.

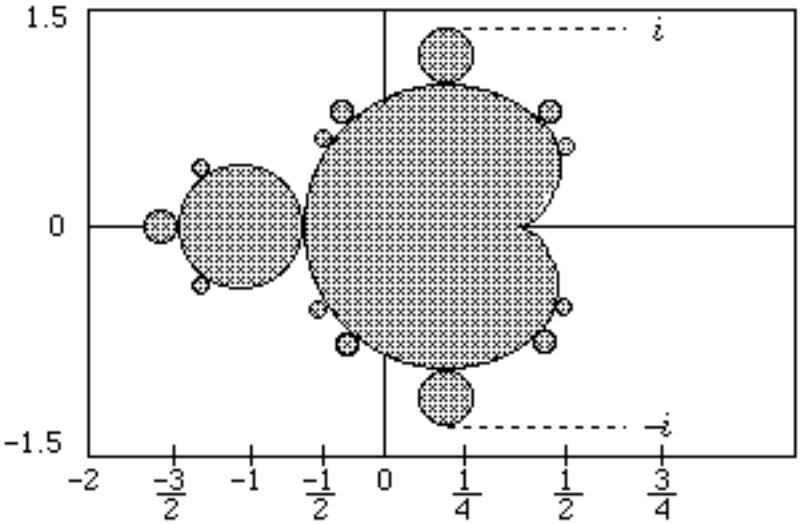

Graph the point $\frac{1}{4}-\frac{i}{2}$. Then compare your graph to the picture of the Mandelbrot set. Is it in the Mandelbrot set?

The Mandelbrot set is a set of complex numbers that behave in a certain way. When plotted in the complex plane, the points of the set are in the dark region. Points not in the set are in the white region.

[8] _____

Precalculus Practice N.CN.B.4: Graphing Complex Numbers
www.jmap.org

[1]

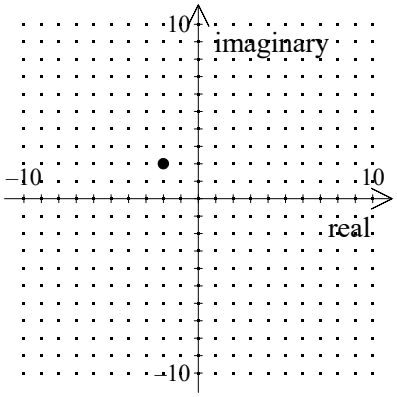

[2]

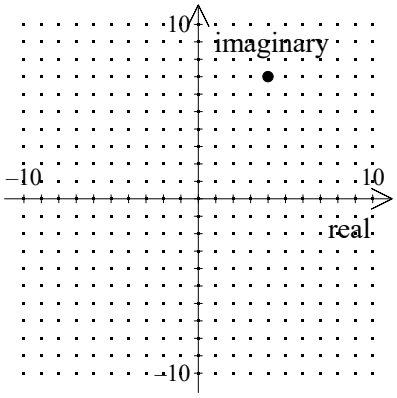

[3]

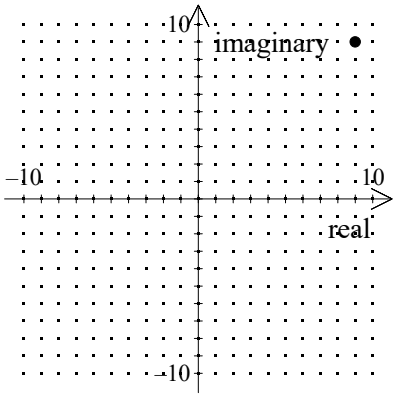

[4]

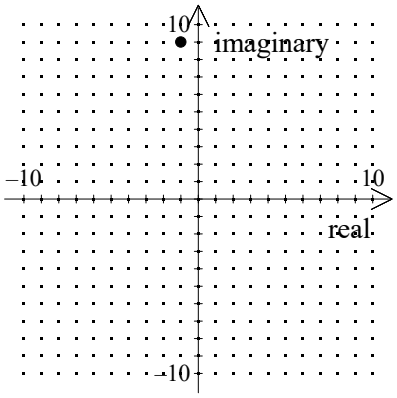

[5]

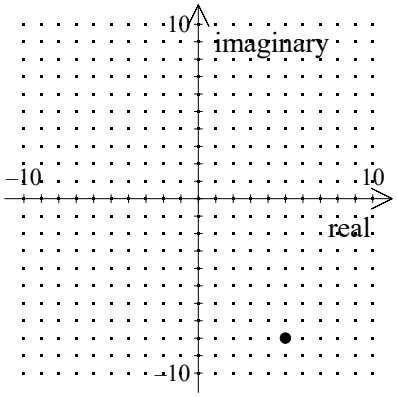

[6]

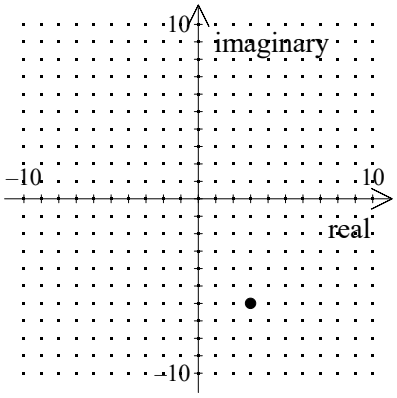

[7]

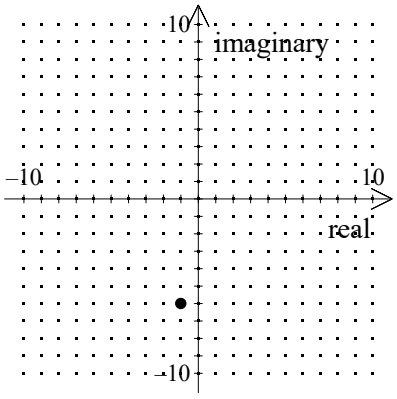

[8] yes; Check students' graphs.