JEFFERSON MATH PROJECT REGENTS BY TOPIC

All 650 Math A Regents exam questions from June 1999 to June 2005 sorted by topic

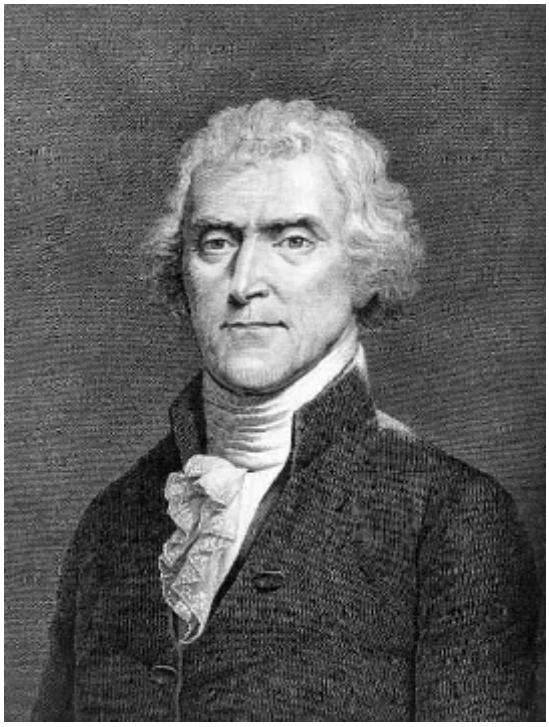

Dear Sir

I have to acknolege the reciept of your favor of May 14. in which you mention that you have finished the 6. first books of Euclid, plane trigonometry, surveying & algebra and ask whether I think a further pursuit of that branch of science would be useful to you. there are some propositions in the latter books of Euclid, & some of Archimedes, which are useful, & I have no doubt you have been made acquainted with them. trigonometry, so far as this, is most valuable to every man, there is scarcely a day in which he will not resort to it for some of the purposes of common life. the science of calculation also is indispensible as far as the extraction of the square & cube roots; Algebra as far as the quadratic equation & the use of logarithms are often of value in ordinary cases: but all beyond these is but a luxury; a delicious luxury indeed; but not to be indulged in by one who is to have a profession to follow for his subsistence. in this light I view the conic sections, curves of the higher orders, perhaps even spherical trigonometry, Algebraical operations beyond the 2d dimension, and fluxions.

Letter from Thomas Jefferson to William G. Munford, Monticello, June 18, 1799.

ALGEBRA			
TOPIC		# of ?s	PG
NUMBERS, PROPERTIES, OPERATIONS	Integers, Square Roots, Rational Numbers, Properties, Comparing Reals, Operations, Evaluating Expressions	54	1
STATISTICS, GRAPHS	Central Tendency, Graphical Representations of Data, Relating Graphs to Events, Venn Diagrams	42	5
PROBABILITY	Theoretical, Dependent/Independent Events, Geometric, Sample Space, Combinatorics	52	12
EQUATIONS	Two Step Equations, Combining Like Terms, Using the Distributive Property, Transforming Formulas	32	17
RATE	Modeling, Rate, Ratios, Scale, Fraction Madness, Percents	38	20
FUNCTIONS, LINEAR EQUATIONS	Modeling, Three Views of a Function, Fahrenheit Conversions, Graphing, Writing, Slope, Rate of Change, Direct Variation, $y = mx + b$, $Ax + By = C$, Parallel/Perpendicular Lines, Midpoint	35	23
LINEAR SYSTEMS	Writing, Solving, Linear Programming	30	28
INEQUALITIES	Solving, Graphing, Interpreting, Linear, Systems	16	32
QUADRATICS	Graphing, Solving, Systems	10	33
POWERS	Zero/Negative, Scientific Notation, Operations	28	35
POLYNOMIALS	Operations, Factoring, Solving	43	37
COMPLEX EQUATIONS	Radicals, Rationals	25	40
GEOMETRY			
ANGLES	Constructions, Complementary, Supplementary, Vertical, Parallel Lines	18	42
TRIANGLES	Interior/Exterior Angles, Classify, Inequalities, Perimeter, Area, Pythagoras, Distance, Trigonometry	59	45
OTHER POLYGONS	Interior/Exterior Angles, Classify, Properties, Perimeter, Area, Similarity	50	52
CIRCLES	Graphing, Equations, Pie Charts, Circumference, Area	25	58
SOLIDS	Classify, Volume	16	62
TRANSFORMATIONS	Translations, Rotations, Dilations, Reflections, Symmetry	32	64
LOGIC	Reasoning, Statements, Locus	45	69
	Total	650	

Check www.jmap.org for Math B materials and Math A information/updates, including Regents Books with the 650 questions sorted at Random, by Date, by NYS Performance Standard and by Prentice Hall Chapter.

This book was created using files available at www.jmap.org.

Please send us your comments at feedback@jmap.org.

NUMBERS, PROPERTIES, OPERATIONS

INTEGERS/ABSOLUTE VALUE

1. On February 18, from 9 a.m. until 2 p.m., the temperature rose from -14°F to 36°F. What was the total increase in temperature during this time period?

   [A] 32° [B] 50° [C] 22° [D] 36°

2. The expression $-|-7|$ is equivalent to

   [A] 7 [B] 1 [C] 0 [D] -7

3. If $r = 2$ and $s = -7$, what is the value of $|r| - |s|$?

   [A] 9 [B] 5 [C] -9 [D] -5

SQUARE ROOTS

4. The expression $\sqrt{93}$ is a number between

   [A] 8 and 9 [B] 9 and 10

   [C] 46 and 47 [D] 3 and 9

5. The amount of time, t, in seconds, it takes an object to fall a distance, d, in meters, is expressed by the formula $t = \sqrt{\frac{d}{4.9}}$.

   Approximately how long will it take an object to fall 75 meters?

   [A] 3.9 sec [B] 7.7 sec

   [C] 0.26 sec [D] 2.34 sec

RATIONAL NUMBERS

6. The number 0.14114111411114 . . . is

   [A] rational [B] whole

   [C] integral [D] irrational

7. Which number is rational?

   [A] $\sqrt{\frac{3}{2}}$ [B] $\boldsymbol{p}$ [C] $\sqrt{7}$ [D] $\frac{5}{4}$

8. Which number is irrational?

   [A] 0.3333 [B] $\frac{2}{3}$ [C] $\sqrt{8}$ [D] $\sqrt{9}$

9. Which expression represents an irrational number?

   [A] 0 [B] $\sqrt{2}$ [C] 0.17 [D] $\frac{1}{2}$

10. Which is an irrational number?

    [A] $\sqrt{3}$ [B] $\frac{3}{4}$ [C] $\sqrt{9}$ [D] 3.14

11. Which is an irrational number?

    [A] $\sqrt{9}$ [B] $\boldsymbol{p}$ [C] 0 [D] $-\frac{1}{3}$

12. Which is a rational number?

    [A] $5\sqrt{9}$ [B] $\boldsymbol{p}$ [C] $\sqrt{8}$ [D] $6\sqrt{2}$

13. Which expression is rational?

    [A] $\boldsymbol{p}$ [B] $\sqrt{\frac{1}{2}}$ [C] $\sqrt{3}$ [D] $\sqrt{\frac{1}{4}}$

14. Which number below is irrational?

    $\sqrt{\frac{4}{9}}$, $\sqrt{20}$, $\sqrt{121}$

    Why is the number you chose an irrational number?

15. Given: $\frac{\sqrt{99}}{11}$, $\sqrt{164}$, $\sqrt{196}$

    Identify the expression that is a rational number and explain why it is rational.

PROPERTIES OF INTEGERS (ODD/EVEN)

16. If the number represented by n-3 is an odd integer, which expression represents the next greater odd integer?

[A] n - 1 [B] n - 2 [C] n + 1 [D] n - 5

17. If n + 4 represents an odd integer, the next larger odd integer is represented by

[A] n + 3 [B] n + 5

[C] n + 6 [D] n + 2

18. If n represents an odd number, which computation results in an answer that is an even number?

[A] $3\times n-2$ [B] $3\times n+1$

[C] $2\times n+1$ [D] $2\times n-1$

19. If a is an odd number, b an even number, and c an odd number, which expression will always be equivalent to an odd number?

[A] $ac(b)^0$ [B] $a(bc)$

[C] $ac(b)^2$ [D] $ac(b)^1$

20. If *a* and *b* are both odd integers, which expression must always equal an odd integer?

[A] $a+b$ [B] $\frac{a}{b}$ [C] $a-b$ [D] $a\bullet b$

PROPERTIES OF REAL NUMBERS

21. Which equation illustrates the distributive property for real numbers?

[A] $(1.3\times0.07)\times0.63=1.3\times(0.07\times0.63)$

[B] $\frac{1}{3}+\frac{1}{2}=\frac{1}{2}+\frac{1}{3}$

[C] 3(5 + 7) = (-3)(5) + (-3)(7)

[D] $\sqrt{3}+0=\sqrt{3}$

22. Which expression must be added to 3x - 7 to equal 0?

[A] 0 [B] -3x-7 [C] -3x+7 [D] 3x+7

23. Tori computes the value of 8 x 95 in her head by thinking 8(100 - 5) = 8 x 100 - 8 x 5. Which number property is she using?

[A] associative [B] distributive

[C] closure [D] commutative

24. Which expression is an example of the associative property?

[A] (x + y) + z = x + (y + z)

[B] $x\bullet1=x$ [C] x(y + z) = xy + xz

[D] x + y + z = z + y + x

25. Which equation illustrates the associative property of addition?

[A] 3(x + 2) = 3x + 6

[B] 3 + x = 0 [C] x + y = y + x

[D] (3 + x) + y = 3 + (x + y)

26. What is the additive inverse of $\frac{2}{3}$?

[A] $\frac{3}{2}$ [B] $-\frac{3}{2}$ [C] $-\frac{2}{3}$ [D] $\frac{1}{3}$

27. Which property of real numbers is illustrated by the equation $-\sqrt{3}+\sqrt{3}=0$

[A] associative property of addition

[B] additive inverse [C] additive identity

[D] commutative property of addition

28. Which equation is an illustration of the additive identity property?

[A] $x+0=x$ [B] $x\bullet1=x$

[C] $x-x=0$ [D] $x\bullet\frac{1}{x}=1$

29. Which equation illustrates the multiplicative identity element?

[A] $x \bullet 1 = x$ [B] $x + 0 = x$

[C] $x - x = 0$ [D] $x \bullet \frac{1}{x} = 1$

30. If a and b are integers, which equation is always true?

[A] $a + b = b + a$ [B] $\frac{a}{b} = \frac{b}{a}$

[C] $a + 2b = b + 2a$ [D] $a - b = b - a$

31. If $a \neq 0$ and the sum of x and $\frac{1}{a}$ is 0, then

[A] x = $-\frac{1}{a}$ [B] x = a

[C] x = -a [D] x = 1 - a

32. What is the multiplicative inverse of $\frac{3}{4}$?

[A] $\frac{4}{3}$ [B] $-\frac{4}{3}$ [C] -1 [D] $-\frac{3}{4}$

33. Which equation illustrates the distributive property?

[A] $a + b = b + a$ [B] $5(a + b) = 5a + 5b$

[C] $a + (b + c) = (a + b) + c$

[D] $a + 0 = a$

34. The operation element @ is determined by the following table:

@	a	b	c
a	a	b	c
b	b	c	a
c	c	a	b

What is the identity element of this operation?

[A] c [B] a, only

[C] a and b [D] b, only

35. The operation * for the set {p,r,s,v} is defined in the accompanying table. What is the inverse element of r under the operation *?

*	p	r	s	v
p	s	v	p	r
r	v	p	r	s
s	p	r	s	v
v	r	s	v	p

[A] v [B] r [C] s [D] p

36. Which set is closed under division?

[A] {1} [B] counting numbers

[C] whole numbers [D] integers

37. Ramón said that the set of integers is not closed for one of the basic operations (addition, subtraction, multiplication, or division). You want to show Ramón that his statement is correct.
For the operation for which the set of integers is not closed, write an example using:
- o a positive even integer and a zero
- o a positive and a negative even integer
- o two negative even integers

Be sure to explain why *each* of your examples illustrates that the set of integers is *not* closed for that operation.

38. An addition table for a subset of real numbers is shown below. Which number is the identity element? Explain your answer.

+	0	1	2	3
0	0	1	2	3
1	1	2	3	4
2	2	3	4	0
3	3	4	0	1

39. In the addition table for a subset of real numbers shown below, which number is the inverse of 3? Explain your answer.

⊕	1	2	3	4
1	2	3	4	1
2	3	4	1	2
3	4	1	2	3
4	1	2	3	4

COMPARING REALS

40. If $t^2 < t < \sqrt{t}$, then t could be

[A] $\frac{1}{4}$ [B] 4 [C] $-\frac{1}{4}$ [D] 0

41. If $x^3 < x < \frac{1}{x}$, then x could be equal to

[A] 5 [B] 1 [C] $\frac{1}{5}$ [D] $\frac{6}{5}$

42. If a < b, c < d, and a, b, c, and d are all greater than 0, which expression is always true?

[A] a - c + b - d = 0 [B] a + c > b + d

[C] ac < bd [D] $\frac{a}{d} > \frac{b}{c}$

43. In which list are the numbers in order from least to greatest?

[A] $3.2, \pi, 3\frac{1}{3}, \sqrt{3}$ [B] $\sqrt{3}, 3.2, \pi, 3\frac{1}{3}$

[C] $\sqrt{3}, \pi, 3.2, 3\frac{1}{3}$ [D] $3.2, 3\frac{1}{3}, \sqrt{3}, \pi$

44. Let x and y be numbers such that $0 < x < y < 1$, and let $d = x - y$. Which graph could represent the location of d on the number line?

[A] 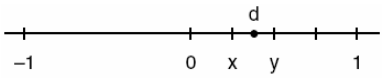

[B] 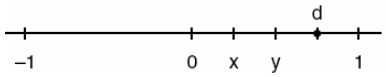

[C] 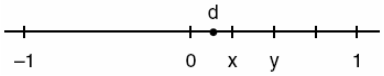

[D] 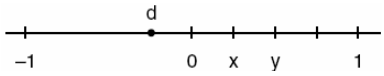

45. Which inequality is true if x = $\frac{3.04}{1.48}$, y = 1.99 + 0.33, and z = $(1.3)^3$?

[A] x < y < z [B] y < z < x

[C] y < x < z [D] x < z < y

46. Which number has the greatest value?

[A] $\sqrt{2}$ [B] $\frac{\pi}{2}$ [C] 1.5 [D] $1\frac{2}{3}$

47. Which expression has the *smallest* value?

[A] $-\sqrt{10}$ [B] $-\frac{16}{5}$

[C] -3.02 [D] $-\pi$

48.

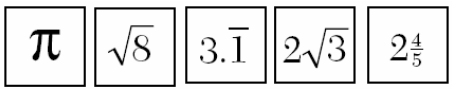

Kyoko's mathematics teacher gave her the accompanying cards and asked her to arrange the cards in order from least to greatest. In what order should Kyoko arrange the cards?

ORDER OF OPERATIONS

49. If the expression $3-4^2+\frac{6}{2}$ is evaluated, what would be done *last*?

[A] squaring [B] adding

[C] subtracting [D] dividing

50. The expression 15 - 3[2 + 6(-3)] simplifies to

[A] -45 [B] 63 [C] 192 [D] -33

EVALUATING VARIABLE EXPRESSIONS

51. If x = -4 and y = 3, what is the value of $x-3y^2$?

[A] -85 [B] -13 [C] -31 [D] -23

52. It t = -3, then $3t^2+5t+6$ equals

[A] -36 [B] 18 [C] 6 [D] -6

53. What is the value of $\frac{x^2-4y}{2}$, if x = 4 and y = -3?

[A] 14 [B] 2 [C] -2 [D] 10

54. Brett was given the problem: "Evaluate $2x^2+5$ when x = 3." Brett wrote that the answer was 41. Was Brett correct? Explain your answer.

STATISTICS, GRAPHS

MEASURES OF CENTRAL TENDENCY

55. From January 3 to January 7, Buffalo recorded the following daily high temperatures: 5°, 7°, 6°, 5°, and 7°. Which statement about the temperatures is true?

[A] mean = mode [B] median = mode

[C] mean = median [D] mean < median

56. The ages of five children in a family are 3, 3, 5, 8, and 18. Which statement is true for this group of data?

[A] median = mode [B] mean > median

[C] median > mean [D] mode > mean

57. Rosario and Enrique are in the same mathematics class. On the first five tests, Rosario received scores of 78, 77, 64, 86, and 70. Enrique received scores of 90, 61, 79, 73, and 87. How much higher was Enrique's average than Rosario's average?

[A] 3 points [B] 4 points

[C] 15 points [D] 2 points

58. On an English examination, two students received scores of 90, five students received 85, seven students received 75, and one student received 55. The average score on this examination was

[A] 77 [B] 75 [C] 76 [D] 79

59. What was the median high temperature in Middletown during the 7-day period shown in the table below?

Daily High Temperature in Middletown	
Day	Temperature (°F)
Sunday	68
Monday	73
Tuesday	73
Wednesday	75
Thursday	69
Friday	67
Saturday	63

[A] 70 [B] 75 [C] 69 [D] 73

60. The student scores on Mrs. Frederick's mathematics test are shown on the stem-and-leaf plot below.

4	3
6	0 5 5 7 9
7	2 5 6 8 9 9 9
9	0 1 2 5 9

Key: 4 | 3 = 43 points

Find the median of these scores.

61. Jorge made the accompanying stem-and-leaf plot of the weights, in pounds, of each member of the wrestling team he was coaching.

Stem	Leaf						
10	9						
11							
12	3	8					
13	2	4	4	6	8		
14	1	3	5	5	9		
15	2	3	7	7	9		
16	1	3	7	8	8	8	9
17	3	8					

Key: 16 | 1 = 161

What is the mode of the weights?

[A] 145 [B] 168 [C] 152 [D] 150

AVERAGE KNOWN, MISSING DATA

62. If 6 and x have the same mean (average) as 2, 4, and 24, what is the value of x?

[A] 36 [B] 5 [C] 14 [D] 10

63. During each marking period, there are five tests. If Vanita needs a 65 average to pass this marking period and her first four grades are 60, 72, 55, and 80, what is the *lowest* score she can earn on the last test to have a passing average?

[A] 100 [B] 80 [C] 65 [D] 58

64. The exact average of a set of six test scores is 92. Five of these scores are 90, 98, 96, 94, and 85. What is the other test score?

[A] 86 [B] 92 [C] 91 [D] 89

65. For five algebra examinations, Maria has an average of 88. What must she score on the sixth test to bring her average up to exactly 90?

[A] 94 [B] 100 [C] 98 [D] 92

66. The mean (average) weight of three dogs is 38 pounds. One of the dogs, Sparky, weighs 46 pounds. The other two dogs, Eddie and Sandy, have the same weight. Find Eddie's weight.

67. TOP Electronics is a small business with five employees. The mean (average) weekly salary for the five employees is $360. If the weekly salaries of four of the employees are $340, $340, $345, and $425, what is the salary of the fifth employee?

68. The students in Woodland High School's meteorology class measured the noon temperature every schoolday for a week. Their readings for the first 4 days were Monday, 56°; Tuesday, 72°; Wednesday, 67°; and Thursday, 61°. If the mean (average) temperature for the 5 days was exactly 63°, what was the temperature on Friday?

69. Tamika could not remember her scores from five mathematics tests. She did remember that the mean (average) was exactly 80, the median was 81, and the mode was 88. If all her scores were integers with 100 the highest score possible and 0 the lowest score possible, what was the *lowest* score she could have received on any one test?

70. Judy needs a mean (average) score of 86 on four tests to earn a midterm grade of B. If the mean of her scores for the first three tests was 83, what is the lowest score on a 100-point scale that she can receive on the fourth test to have a midterm grade of B?

71. On the first six tests in her social studies course, Jerelyn's scores were 92, 78, 86, 92, 95, and 91. Determine the median and the mode of her scores. If Jerelyn took a seventh test and raised the mean of her scores exactly 1 point, what was her score on the seventh test?

GRAPHICAL REPRESENTATIONS OF DATA

72.

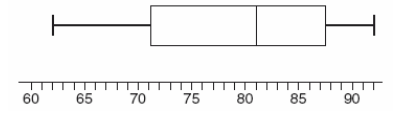

The accompanying diagram shows a box-and-whisker plot of student test scores on last year's Mathematics A midterm examination.

What is the median score?

[A] 71 [B] 92 [C] 62 [D] 81

73.

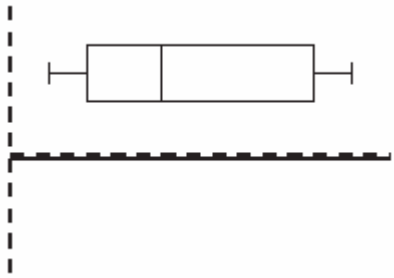

The accompanying diagram is an example of which type of graph?

[A] histogram [B] stem-and-leaf plot

[C] bar graph [D] box-and-whisker plot

74.

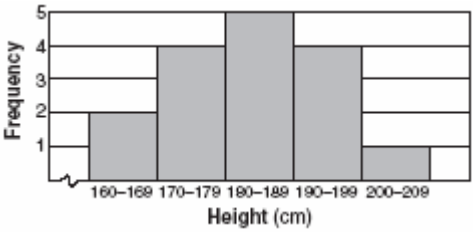

The accompanying histogram shows the heights of the students in Kyra's health class.

What is the total number of students in the class?

[A] 16 [B] 5 [C] 209 [D] 15

75. The test scores for 10 students in Ms. Sampson's homeroom were 61, 67, 81, 83, 87, 88, 89, 90, 98, and 100. Which frequency table is accurate for this set of data?

[A]

Interval	Frequency
61–70	2
71–80	0
81–90	6
91–100	2

[B]

Interval	Frequency
61–70	2
71–80	0
81–90	8
91–100	10

[C]

Interval	Frequency
61–70	2
71–80	2
81–90	7
91–100	10

[D]

Interval	Frequency
61–70	2
71–80	2
81–90	8
91–100	10

76.

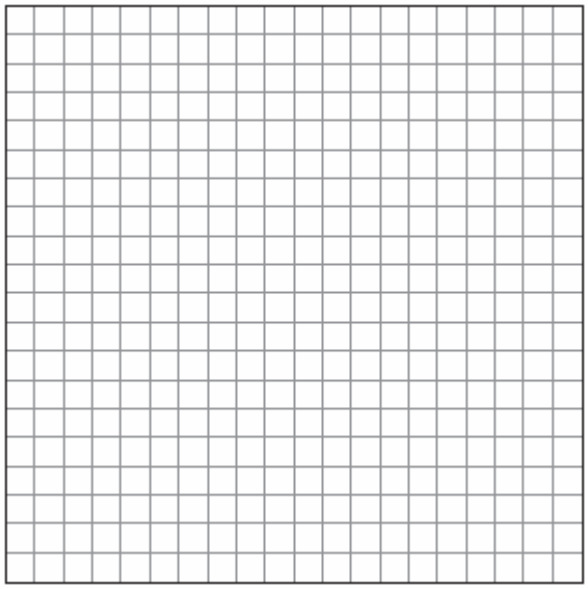

The following set of data represents the scores on a mathematics quiz:
58, 79, 81, 99, 68, 92, 76, 84, 53, 57, 81, 91, 77, 50, 65, 57, 51, 72, 84, 89
Complete the frequency table below and, on the accompanying grid, draw and label a frequency histogram of these scores.

Mathematics Quiz Scores

Interval	Tally	Frequency
50–59		
60–69		
70–79		
80–89		
90–99		

77.

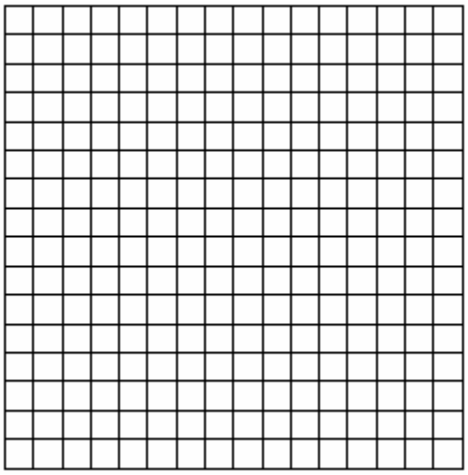

On a science quiz, 20 students received the following scores: 100, 95, 95, 90, 85, 85, 85, 80, 80, 80, 80, 75, 75, 75, 70, 70, 65, 65, 60, 55. Construct a statistical graph, such as a histogram or a stem-and-leaf plot, to display this data. [*Be sure to title the graph and label all axes or parts used*.]
If your type of plot requires a grid, show your work here.

If no grid is necessary, show your work here.

78.

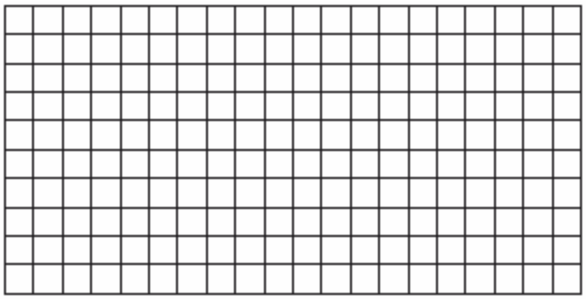

Sarah's mathematics grades for one marking period were 85, 72, 97, 81, 77, 93, 100, 75, 86, 70, 96, and 80.
a. Complete the tally sheet and frequency table below, and construct and label a frequency histogram for Sarah's grades using the accompanying grid.

Interval (grades)	Tally	Frequency
61–70		
71–80		
81–90		
91–100		

b. Which interval contains the 75th percentile (upper quartile)?

79.

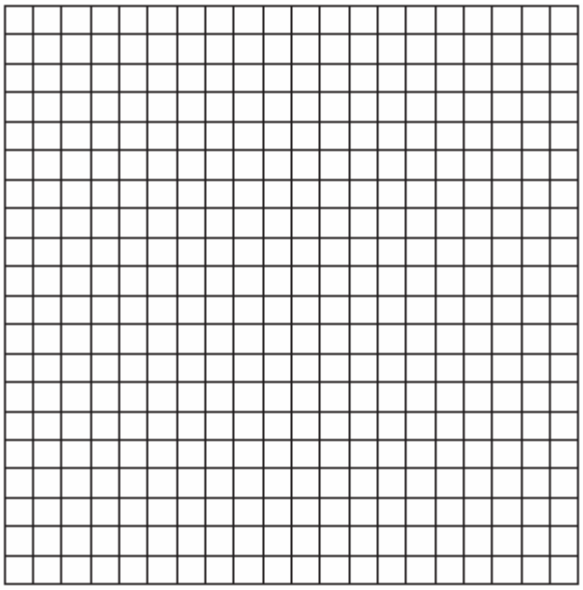

The scores on a mathematics test were 70, 55, 61, 80, 85, 72, 65, 40, 74, 68, and 84. Complete the accompanying table, and use the table to construct a frequency histogram for these scores.

Score	Tally	Frequency
40–49		
50–59		
60–69		
70–79		
80–89		

80. In the time trials for the 400-meter run at the state sectionals, the 15 runners recorded the times shown in the table below.

400-Meter Run	
Time (sec)	Frequency
50.0–50.9	
51.0–51.9	II
52.0–52.9	~~IIII~~ I
53.0–53.9	III
54.0–54.9	IIII

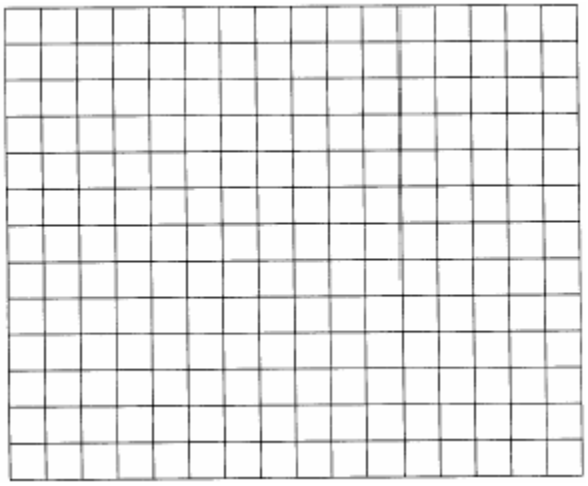

a Using the data from the frequency column, draw a frequency histogram on the grid provided below.

b What percent of the runners completed the time trial between 52.0 and 53.9 seconds?

81.

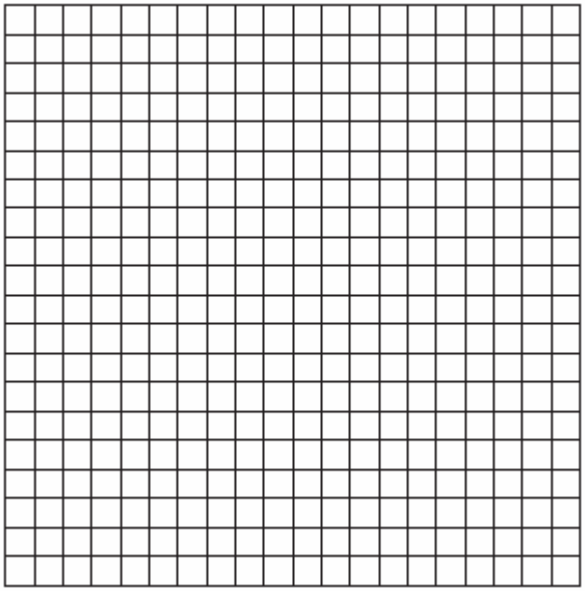

The following data consists of the weights, in pounds, of 30 adults:
195, 206, 100, 98, 150, 210, 195, 106, 195, 168, 180, 212, 104, 195, 100,
216, 195, 209, 112, 99, 206, 116, 195, 100, 142, 100, 135, 98, 160, 155
Using the data, complete the accompanying cumulative frequency table and construct a cumulative frequency histogram on the grid below.

Interval	Frequency	Cumulative Frequency
51–100		
101–150		
151–200		
201–250		

82.

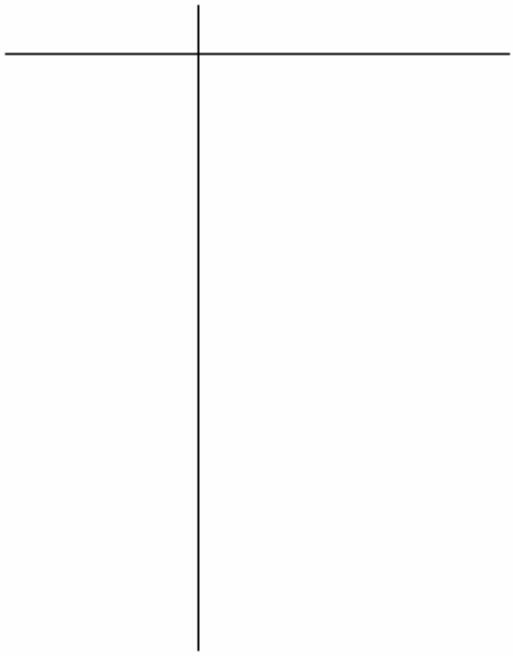

Construct a stem-and-leaf plot listing the scores below in order from lowest to highest.
15, 25, 28, 32, 39, 40, 43, 26, 50, 75, 65, 19, 55, 72, 50

RELATING GRAPHS TO EVENTS

83.

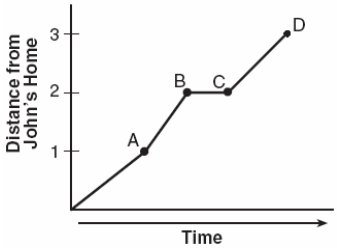

John left his home and walked 3 blocks to his school, as shown in the accompanying graph.

What is one possible interpretation of the section of the graph from point B to point C?

[A] John waited before crossing a busy street.

[B] John returned home to get his mathematics homework.

[C] John arrived at school and stayed throughout the day.

[D] John reached the top of a hill and began walking on level ground.

84.

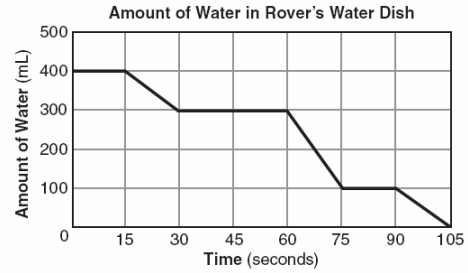

The accompanying graph shows the amount of water left in Rover's water dish over a period of time.

How long did Rover wait from the end of his first drink to the start of his second drink of water?

[A] 60 sec [B] 30 sec

[C] 75 sec [D] 10 sec

85.

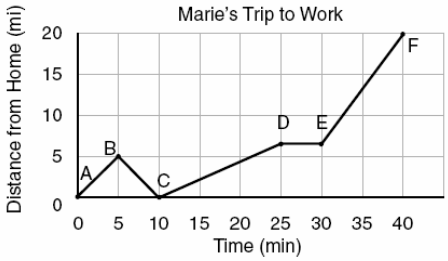

The accompanying graph shows Marie's distance from home (A) to work (F) at various times during her drive.

a Marie left her briefcase at home and had to return to get it. State which point represents when she turned back around to go home and explain how you arrived at that conclusion.
b Marie also had to wait at the railroad tracks for a train to pass. How long did she wait?

VENN DIAGRAMS

86. In a class of 450 students, 300 are taking a mathematics course and 260 are taking a science course. If 140 of these students are taking both courses, how many students are not taking either of these courses?

[A] 40 [B] 110 [C] 140 [D] 30

87.

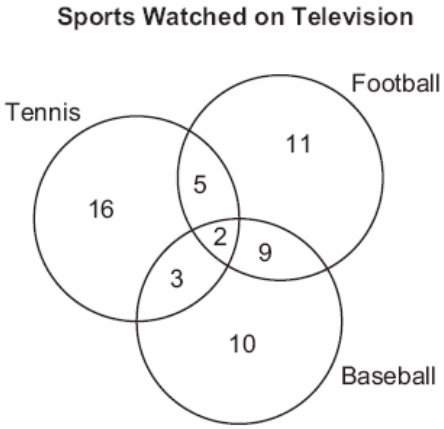

The accompanying diagram shows the results of a survey asking which sports the members of the Key Club watch on television.

Which statement or statements are true?
I The most watched sport is tennis.
II The least watched sport is baseball.
III More Key Club members watch tennis than football.

[A] II, only [B] I and II, only

[C] I, only [D] II and III, only

88. Seventy-eight students participate in one or more of three sports: baseball, tennis, and golf. Four students participate in all three sports; five play both baseball and golf, only; two play both tennis and golf, only; and three play both baseball and tennis, only. If seven students play only tennis and one plays only golf, what is the total number of students who play only baseball?

[A] 56 [B] 12 [C] 44 [D] 60

89. In a class of 50 students, 18 take music, 26 take art, and 2 take both art and music. How many students in the class are not enrolled in either music or art?

[A] 16 [B] 6 [C] 24 [D] 8

90. In Ms. Wright's English class, 16 students are in band, 7 students play sports, 3 students participate in both activities, and 9 students are not in band and do not play sports. How many students are in Ms. Wright's English class?

[A] 10 [B] 26 [C] 29 [D] 7

91. A school district offers hockey and basketball. The result of a survey of 300 students showed:
120 students play hockey, only
90 students play basketball, only
30 students do not participate in either sport
Of those surveyed, how many students play both hockey and basketball?

92. The senior class at South High School consists of 250 students. Of these students, 130 have brown hair, 160 have brown eyes, and 90 have both brown hair and brown eyes. How many members of the senior class have *neither* brown hair *nor* brown eyes?

93. In a telephone survey of 100 households, 32 households purchased Brand A cereal and 45 purchased Brand B cereal. If 10 households purchased both items, how many of the households surveyed did *not* purchase either Brand A or Brand B cereal?

94. A car dealer has 22 vehicles on his lot. If 8 of the vehicles are vans and 6 of the vehicles are red, and 10 vehicles are neither vans nor red, how many red vans does he have on his lot?

95. In a survey of 400 teenage shoppers at a large mall, 240 said they shopped at Abernathy's, 210 said they shopped at Bongo Republic, and 90 said they shopped at both stores. How many of the teenage shoppers surveyed did not shop at either store?

96.

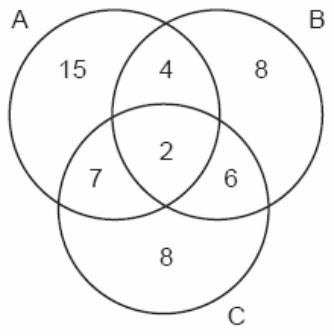

The accompanying Venn diagram shows the number of students who take various courses. All students in circle A take mathematics. All in circle B take science. All in circle C take technology. What percentage of the students take mathematics or technology?

PROBABILITY

THEORETICAL PROBABILITY

97. Mary chooses an integer at random from 1 to 6. What is the probability that the integer she chooses is a prime number?

[A] $\frac{4}{6}$ [B] $\frac{3}{6}$ [C] $\frac{5}{6}$ [D] $\frac{2}{6}$

98. A box contains six black balls and four white balls. What is the probability of selecting a black ball at random from the box?

[A] $\frac{1}{10}$ [B] $\frac{4}{6}$ [C] $\frac{6}{4}$ [D] $\frac{6}{10}$

99. A fair coin is thrown in the air four times. If the coin lands with the head up on the first three tosses, what is the probability that the coin will land with the head up on the fourth toss?

[A] 0 [B] $\frac{1}{8}$ [C] $\frac{1}{2}$ [D] $\frac{1}{16}$

100. A fair coin is tossed three times. What is the probability that the coin will land tails up on the second toss?

[A] $\frac{2}{3}$ [B] $\frac{1}{3}$ [C] $\frac{3}{4}$ [D] $\frac{1}{2}$

101. If the probability that it will rain on Thursday is $\frac{5}{6}$, what is the probability that it will not rain on Thursday?

[A] 1 [B] $\frac{5}{6}$ [C] 0 [D] $\frac{1}{6}$

102. The party registration of the voters in Jonesville is shown in the table below.

Registered Voters in Jonesville	
Party Registration	**Number of Voters Registered**
Democrat	6,000
Republican	5,300
Independent	3,700

If one of the registered Jonesville voters is selected at random, what is the probability that the person selected is *not* a Democrat?

[A] 0.667 [B] 0.400

[C] 0.333 [D] 0.600

PROBABILITY OF MULTIPLE EVENTS

103. Selena and Tracey play on a softball team. Selena has 8 hits out of 20 times at bat, and Tracey has 6 hits out of 16 times at bat. Based on their past performance, what is the probability that both girls will get a hit next time at bat?

[A] $\frac{48}{320}$ [B] $\frac{31}{40}$ [C] $\frac{14}{36}$ [D] 1

104. A student council has seven officers, of which five are girls and two are boys. If two officers are chosen at random to attend a meeting with the principal, what is the probability that the first officer chosen is a girl and the second is a boy?

[A] $\frac{7}{14}$ [B] $\frac{7}{13}$ [C] $\frac{10}{42}$ [D] $\frac{2}{7}$

105. The probability that the Cubs win their first game is $\frac{1}{3}$. The probability that the Cubs win their second game is $\frac{3}{7}$. What is the probability that the Cubs win both games?

[A] $\frac{2}{5}$ [B] $\frac{1}{7}$ [C] $\frac{16}{21}$ [D] $\frac{6}{7}$

106. Bob and Laquisha have volunteered to serve on the Junior Prom Committee. The names of twenty volunteers, including Bob and Laquisha, are put into a bowl. If two names are randomly drawn from the bowl without replacement, what is the probability that Bob's name will be drawn first and Laquisha's name will be drawn second?

[A] $\frac{2}{20!}$ [B] $\frac{1}{20} \bullet \frac{1}{20}$

[C] $\frac{2}{20}$ [D] $\frac{1}{20} \bullet \frac{1}{19}$

107. There are four students, all of different heights, who are to be randomly arranged in a line. What is the probability that the tallest student will be first in line and the shortest student will be last in line?

108. Mr. Yee has 10 boys and 15 girls in his mathematics class. If he chooses two students at random to work on the blackboard, what is the probability that both students chosen are girls?

109. A bookshelf contains six mysteries and three biographies. Two books are selected at random without replacement.
a What is the probability that both books are mysteries?
b What is the probability that one book is a mystery and the other is a biography?

GEOMETRIC PROBABILITY

110.

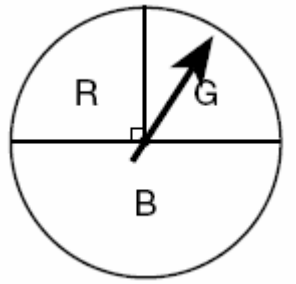

At a school fair, the spinner represented in the accompanying diagram is spun twice.

What is the probability that it will land in section G the first time and then in section B the second time?

[A] $\frac{1}{8}$ [B] $\frac{1}{16}$ [C] $\frac{1}{2}$ [D] $\frac{1}{4}$

111.

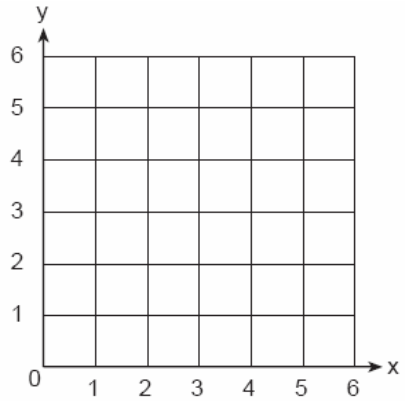

A square dartboard is represented in the accompanying diagram. The entire dartboard is the first quadrant from x = 0 to 6 and from y = 0 to 6. A triangular region on the dartboard is enclosed by the graphs of the equations y = 2, x = 6, and y = x. Find the probability that a dart that randomly hits the dartboard will land in the triangular region formed by the three lines.

SAMPLE SPACE

112. If Laquisha can enter school by any one of three doors and the school has two staircases to the second floor, in how many different ways can Laquisha reach a room on the second floor? Justify your answer by drawing a tree diagram or listing a sample space.

113. The Grimaldis have three children born in different years.
a Draw a tree diagram or list a sample space to show all the possible arrangements of boy and girl children in the Grimaldi family.
b Using your information from part a, what is the probability that the Grimaldis have three boys?

MULTIPLICATION COUNTING PRINCIPLE

114. A certain car comes in three body styles with a choice of two engines, a choice of two transmissions, and a choice of six colors. What is the minimum number of cars a dealer must stock to have one car of every possible combination?

[A] 13 [B] 42 [C] 36 [D] 72

115. How many different outfits consisting of a hat, a pair of slacks, and a sweater can be made from two hats, three pairs of slacks, and four sweaters?

[A] 29 [B] 12 [C] 24 [D] 9

116. Juan has three blue shirts, two green shirts, seven red shirts, five pairs of denim pants, and two pairs of khaki pants. How many different outfits consisting of one shirt and one pair of pants are possible?

[A] 130 [B] 84 [C] 420 [D] 19

117. In a school building, there are 10 doors that can be used to enter the building and 8 stairways to the second floor. How many different routes are there from outside the building to a class on the second floor?

[A] 80 [B] 18 [C] 1 [D] 10

118. The school cafeteria offers five sandwich choices, four desserts, and three beverages. How many different meals consisting of one sandwich, one dessert, and one beverage can be ordered?

[A] 3 [B] 60 [C] 12 [D] 1

119. A deli has five types of meat, two types of cheese, and three types of bread. How many different sandwiches, consisting of one type of meat, one type of cheese, and one type of bread, does the deli serve?

[A] 30 [B] 75 [C] 25 [D] 10

120. When Kimberly bought her new car, she found that there were 72 different ways her car could be equipped. Her choices included four choices of engine and three choices of transmission. If her only other choice was color, how many choices of color did she have?

[A] 65 [B] 12 [C] 6 [D] 60

121. Jeremy's bedroom has two doors leading into the hallway. His house has four doors leading to the outside. Using the doorways, in how many different ways can Jeremy leave his room and go outside?

[A] 4 [B] 6 [C] 5 [D] 8

122. Megan decides to go out to eat. The menu at the restaurant has four appetizers, three soups, seven entrees, and five desserts. If Megan decides to order an appetizer or a soup, and one entree, and two different desserts, how many different choices can she make?

123. Paloma has 3 jackets, 6 scarves, and 4 hats. Determine the number of different outfits consisting of a jacket, a scarf, and a hat that Paloma can wear.

PERMUTATIONS

124. The value of 5! is

[A] 5 [B] 20 [C] $\frac{1}{5}$ [D] 120

125. A locker combination system uses three digits from 0 to 9. How many different three-digit combinations with no digit repeated are possible?

[A] 1,000 [B] 504 [C] 30 [D] 720

126. How many different 6-letter arrangements can be formed using the letters in the word “ABSENT,” if each letter is used only once?

[A] 36 [B] 46,656 [C] 6 [D] 720

127. How many different 4-letter arrangements can be formed using the letters of the word "JUMP," if each letter is used only once?

[A] 4 [B] 12 [C] 16 [D] 24

128. How many different five-digit numbers can be formed from the digits 1, 2, 3, 4, and 5 if each digit is used only once?

[A] 20 [B] 24 [C] 60 [D] 120

129. All seven-digit telephone numbers in a town begin with 245. How many telephone numbers may be assigned in the town if the last four digits do *not* begin or end in a zero?

130. Six members of a school's varsity tennis team will march in a parade. How many different ways can the players be lined up if Angela, the team captain, is always at the front of the line?

131. There were seven students running in a race. How many different arrangements of first, second, and third place are possible?

132. The telephone company has run out of seven-digit telephone numbers for an area code. To fix this problem, the telephone company will introduce a new area code. Find the number of new seven-digit telephone numbers that will be generated for the new area code if both of the following conditions must be met:
o The first digit cannot be a zero or a one.
o The first three digits cannot be the emergency number (911) or the number used for information (411).

133. In Jackson County, Wyoming, license plates are made with two letters (A through Z) followed by three digits (0 through 9). The plates are made according to the following restrictions:
o the first letter must be J or W, and the second letter can be any of the 26 letters in the alphabet
o no digit can be repeated
How many different license plates can be made with these restrictions?

134. A certain state is considering changing the arrangement of letters and numbers on its license plates. The two options the state is considering are:
Option 1: three letters followed by a four-digit number with repetition of both letters and digits allowed
Option 2: four letters followed by a three-digit number without repetition of either letters or digits
[Zero may be chosen as the first digit of the number in either option.]
Which option will enable the state to issue more license plates? How many *more* different license plates will that option yield?

COMBINATIONS

135. How many different three-member teams can be selected from a group of seven students?

[A] 5,040 [B] 1 [C] 210 [D] 35

136. In a game, each player receives 5 cards from a deck of 52 different cards. How many different groupings of cards are possible in this game?

[A] ${}_{52}P_5$ [B] 5! [C] ${}_{52}C_5$ [D] $\frac{52!}{5!}$

137. How many different three-member teams can be formed from six students?

[A] 216 [B] 120 [C] 20 [D] 720

138. There are 12 people on a basketball team, and the coach needs to choose 5 to put into a game. How many different possible ways can the coach choose a team of 5 if each person has an equal chance of being selected?

[A] ${}_{12}P_5$ [B] ${}_{5}P_{12}$ [C] ${}_{5}C_{12}$ [D] ${}_{12}C_5$

139. How many different five-member teams can be made from a group of eight students, if each student has an equal chance of being chosen?

[A] 40 [B] 6,720 [C] 336 [D] 56

140. Five people have volunteered to work on an awards dinner at Madison High School. How many different committees of four can be formed from the five people?

[A] 10 [B] 20 [C] 1 [D] 5

141. If there are four teams in a league, how many games will have to be played so that each team plays every other team once?

[A] 16 [B] 8 [C] 3 [D] 6

142. On a bookshelf, there are five different mystery books and six different biographies. How many different sets of four books can Emilio choose if two of the books must be mystery books and two of the books must be biographies?

143. Alan, Becky, Jesus, and Mariah are four students in the chess club. If two of these students will be selected to represent the school at a national convention, how many combinations of two students are possible?

144. An algebra class of 21 students must send 5 students to meet with the principal. How many different groups of 5 students could be formed from this class?

145. Three roses will be selected for a flower vase. The florist has 1 red rose, 1 white rose, 1 yellow rose, 1 orange rose and 1 pink rose from which to choose.
a How many different three rose selections can be formed from the 5 roses?
b What is the probability that 3 roses selected at random will contain 1 red rose, 1 white rose, and 1 pink rose?
c What is the probability that 3 roses selected at random will *not* contain an orange rose?

146. Paul orders a pizza. Chef Carl randomly chooses two different toppings to put on the pizza from the following: pepperoni, onion, sausage, mushrooms, and anchovies. If Paul will not eat pizza with mushrooms, determine the probability that Paul will not eat the pizza Chef Carl has made.

147. Sal has a small bag of candy containing three green candies and two red candies. While waiting for the bus, he ate two candies out of the bag, one after another, without looking. What is the probability that both candies were the same color?

148. Alexi's wallet contains four $1 bills, three $5 bills, and one $10 bill. If Alexi randomly removes two bills without replacement, determine whether the probability that the bills will total $15 is greater than the probability that the bills will total $2.

EQUATIONS

SOLVING TWO STEP EQUATIONS

149. If 2x + 5 = -25 and -3m - 6 = 48, what is the product of x and m?

[A] -270 [B] 270 [C] 3 [D] -33

150. If $-2x+3=7$ and $3x+1=5+y$, the value of y is

[A] -10 [B] 0 [C] 1 [D] 10

151. How many times larger than $\frac{1}{4}x$ is $5x$?

[A] $\frac{5}{4}$ [B] 20 [C] 9 [D] $\frac{4}{5}$

152. At the beginning of her mathematics class, Mrs. Reno gives a warm-up problem. She says, "I am thinking of a number such that 6 less than the product of 7 and this number is 85." Which number is she thinking of?

[A] 13 [B] 84 [C] $11\frac{2}{7}$ [D] 637

153. Mr. Perez owns a sneaker store. He bought 350 pairs of basketball sneakers and 150 pairs of soccer sneakers from the manufacturers for $62,500. He sold all the sneakers and made a 25% profit. If he sold the soccer sneakers for $130 per pair, how much did he charge for one pair of basketball sneakers?

COMBINING LIKE TERMS

154. Ashanti and Maria went to the store to buy snacks for their back-to-school party. They bought bags of chips, pretzels, and nachos. They bought three times as many bags of pretzels as bags of chips, and two fewer bags of nachos than bags of pretzels. If x represents the number of bags of chips they bought, express, in terms of x, how many bags of snacks they bought in all.

155. At a concert, $720 was collected for hot dogs, hamburgers, and soft drinks. All three items sold for $1.00 each. Twice as many hot dogs were sold as hamburgers. Three times as many soft drinks were sold as hamburgers. The number of soft drinks sold was

[A] 360 [B] 120 [C] 480 [D] 240

156. What is the solution of the equation 3y - 5y + 10 = 36?

[A] 4.5 [B] 13 [C] 2 [D] -13

157. What is the solution set of the equation $\frac{x}{5}+\frac{x}{2}=14$?

[A] {10} [B] {49} [C] {20} [D] {4}

158. Sara's telephone service costs $21 per month plus $0.25 for each local call, and long-distance calls are extra. Last month, Sara's bill was $36.64, and it included $6.14 in long-distance charges. How many local calls did she make?

159. The sum of the ages of the three Romano brothers is 63. If their ages can be represented as consecutive integers, what is the age of the middle brother?

160. Mary and Amy had a total of 20 yards of material from which to make costumes. Mary used three times more material to make her costume than Amy used, and 2 yards of material was not used. How many yards of materials did Amy use for her costume?

161. If 3(x - 2) = 2x + 6, the value of x is

[A] 12 [B] 20 [C] 0 [D] 5

162. What is the value of x in the equation $\frac{3}{4}x+2=\frac{5}{4}x-6$?

[A] 4 [B] 16 [C] -4 [D] -16

163. If 2(x + 3) = x + 10, then x equals

[A] 4 [B] 5 [C] 7 [D] 14

164. If x + y = 9x + y, then x is equal to

[A] 8 [B] y [C] $\frac{1}{5}y$ [D] 0

165. If $9x + 2a = 3a - 4x$, then x equals

[A] $-a$ [B] a [C] $\frac{a}{13}$ [D] $\frac{5a}{12}$

166. If $7x+2a=3x+5a$, then x is equivalent to

[A] $\frac{7a}{4}$ [B] $\frac{3a}{4}$ [C] $\frac{7a}{10}$ [D] $\frac{3a}{10}$

167. The number of people on the school board is represented by x. Two subcommittees with an equal number of members are formed, one with $\frac{2}{3}x-5$ members and the other with $\frac{x}{4}$ members. How many people are on the school board?

[A] 12 [B] 20 [C] 8 [D] 4

168. A boy got 50% of the questions on a test correct. If he had 10 questions correct out of the first 12, and $\frac{1}{4}$ of the remaining questions correct, how many questions were on the test?

[A] 28 [B] 16 [C] 26 [D] 24

169. If one-half of a number is 8 less than two-thirds of the number, what is the number?

[A] 48 [B] 32 [C] 54 [D] 24

170. Solve for m: 0.6m + 3 = 2m + 0.2

171. Solve for x: 2(x - 3) = 1.2 - x

USING THE DISTRIBUTIVE PROPERTY

172. What is the value of n in the equation 0.6(n + 10) = 3.6?

[A] -0.4 [B] 4 [C] -4 [D] 5

173. Which equation illustrates the distributive property of multiplication over addition?

[A] 6(3a + 4b) = 18a + 4b

[B] 6(3a + 4b) = 6(4b + 3a)

[C] 6(3a + 4b) = 18a + 24b

[D] 6(3a + 4b) = (3a + 4b)6

174. Solve for x: 15x - 3(3x + 4) = 6

[A] $\frac{1}{3}$ [B] 1 [C] $-\frac{1}{2}$ [D] 3

175. Parking charges at Superior Parking Garage are $5.00 for the first hour and $1.50 for each additional 30 minutes. If Margo has $12.50, what is the maximum amount of time she will be able to park her car at the garage?

[A] 6 hours [B] $3\frac{1}{2}$ hours

[C] $2\frac{1}{2}$ hours [D] $6\frac{1}{2}$ hours

TRANSFORMING FORMULAS

176. The equation P = 2L + 2W is equivalent to

[A] $2L = \frac{P}{2W}$ [B] $L = \frac{P+2W}{2}$

[C] $L = P - W$ [D] $L = \frac{P-2W}{2}$

177. If 2m + 2p = 16, p equals

[A] 16 + 2m [B] 16 - m

[C] 9m [D] 8 - m

178. If bx - 2 = K, then x equals

[A] $\frac{K-2}{b}$ [B] $\frac{2-K}{b}$

[C] $\frac{K+2}{b}$ [D] $\frac{K}{b}+2$

179. If $x = 2a - b^2$, then a equals

[A] $x + b^2$ [B] $\frac{x+b^2}{2}$

[C] $\frac{b^2-x}{2}$ [D] $\frac{x-b^2}{2}$

180. Shoe sizes and foot length are related by the formula S = 3F - 24, where S represents the shoe size and F represents the length of the foot, in inches.

a Solve the formula for F.

b To the *nearest tenth of an inch*, how long is the foot of a person who wears a size $10\frac{1}{2}$ shoe?

RATE

MODELING

181. Which expression represents the number of yards in x feet?

[A] $\frac{x}{3}$ [B] $12x$ [C] $\frac{x}{12}$ [D] $3x$

182. If rain is falling at the rate of 2 inches per hour, how many inches of rain will fall in x minutes?

[A] $\frac{30}{x}$ [B] $\frac{x}{30}$ [C] $2x$ [D] $\frac{60}{x}$

183. A car travels 110 miles in 2 hours. At the same rate of speed, how far will the car travel in h hours?

[A] $220h$ [B] $\frac{h}{55}$ [C] $55h$ [D] $\frac{h}{220}$

RATE

184. In a molecule of water, there are two atoms of hydrogen and one atom of oxygen. How many atoms of hydrogen are in 28 molecules of water?

[A] 14 [B] 42 [C] 56 [D] 29

185. A cake recipe calls for 1.5 cups of milk and 3 cups of flour. Seth made a mistake and used 5 cups of flour. How many cups of milk should he use to keep the proportions correct?

[A] 2.25 [B] 2.5 [C] 1.75 [D] 2

186. Julio's wages vary directly as the number of hours that he works. If his wages for 5 hours are $29.75, how much will he earn for 30 hours?

187. If the instructions for cooking a turkey state "Roast turkey at 325° for 20 minutes per pound," how many hours will it take to roast a 20-pound turkey at 325°?

188. A girl can ski down a hill five times as fast as she can climb up the same hill. If she can climb up the hill and ski down in a total of 9 minutes, how many minutes does it take her to climb up the hill?

[A] 1.8 [B] 4.5 [C] 7.5 [D] 7.2

189. A truck travels 40 miles from point A to point B in exactly 1 hour. When the truck is halfway between point A and point B, a car starts from point A and travels at 50 miles per hour. How many miles has the car traveled when the truck reaches point B?

[A] 25 [B] 60 [C] 40 [D] 50

190. A rocket car on the Bonneville Salt Flats is traveling at a rate of 640 miles per hour. How much time would it take for the car to travel 384 miles at this rate?

[A] 256 minutes [B] 36 minutes

[C] 245 minutes [D] 1.7 hours

191. A truck traveling at a constant rate of 45 miles per hour leaves Albany. One hour later a car traveling at a constant rate of 60 miles per hour also leaves Albany traveling in the same direction on the same highway. How long will it take for the car to catch up to the truck, if both vehicles continue in the same direction on the highway?

192.

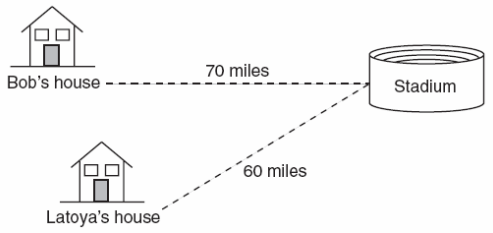

Bob and Latoya both drove to a baseball game at a college stadium. Bob lives 70 miles from the stadium and Latoya lives 60 miles from it, as shown in the accompanying diagram. Bob drove at a rate of 50 miles per hour, and Latoya drove at a rate of 40 miles per hour. If they both left home at the same time, who got to the stadium first?

193. Two trains leave the same station at the same time and travel in opposite directions. One train travels at 80 kilometers per hour and the other at 100 kilometers per hour. In how many hours will they be 900 kilometers apart?

RATIOS

194. A hockey team played n games, losing four of them and winning the rest. The ratio of games won to games lost is

[A] $\frac{n-4}{4}$ [B] $\frac{4}{n}$ [C] $\frac{4}{n-4}$ [D] $\frac{n}{4}$

195. A total of $450 is divided into equal shares. If Kate receives four shares, Kevin receives three shares, and Anna receives the remaining two shares, how much money did Kevin receive?

[A] $100 [B] $200

[C] $250 [D] $150

196. During a recent winter, the ratio of deer to foxes was 7 to 3 in one county of New York State. If there were 210 foxes in the county, what was the number of deer in the county?

[A] 90 [B] 280 [C] 147 [D] 490

197. Sterling silver is made of an alloy of silver and copper in the ratio of 37:3. If the mass of a sterling silver ingot is 600 grams, how much silver does it contain?

[A] 450 g [B] 48.65 g

[C] 200 g [D] 555 g

198. At the Phoenix Surfboard Company, $306,000 in profits was made last year. This profit was shared by the four partners in the ratio 3:3:5:7. How much *more* money did the partner with the largest share make than one of the partners with the smallest share?

199. There are 357 seniors in Harris High School. The ratio of boys to girls is 7:10. How many boys are in the senior class?

[A] 117 [B] 107 [C] 210 [D] 147

200. The profits in a business are to be shared by the three partners in the ratio of 3 to 2 to 5. The profit for the year was $176,500. Determine the number of dollars each partner is to receive.

SCALE

201. On a map, 1 centimeter represents 40 kilometers. How many kilometers are represented by 8 centimeters?

[A] 48 [B] 5 [C] 320 [D] 280

202. An image of a building in a photograph is 6 centimeters wide and 11 centimeters tall. If the image is similar to the actual building and the actual building is 174 meters wide, how tall is the actual building, in meters?

203. If a girl 1.2 meters tall casts a shadow 2 meters long, how many meters tall is a tree that casts a shadow 75 meters long at the same time?

204. A 12-foot tree casts a 16-foot shadow. How many feet tall is a nearby tree that casts a 20-foot shadow at the same time?

FRACTION MADNESS

205. In his will, a man leaves one-half of his money to his wife, one-half of what is then left to his older child, and one-half of what is then left to his younger child. His two cousins divide the remainder equally, each receiving $2,000. What was the total amount of money in the man's will?

[A] $32,000 [B] $40,000

[C] $24,000 [D] $16,000

206. There are 28 students in a mathematics class. If $\frac{1}{4}$ of the students are called to the guidance office, $\frac{1}{3}$ of the remaining students are called to the nurse, and, finally, $\frac{1}{2}$ of those left go to the library, how many students remain in the classroom?

207. In a town election, candidates A and B were running for mayor. There were 30,500 people eligible to vote, and $\frac{3}{4}$ of them actually voted. Candidate B received $\frac{1}{3}$ of the votes cast. How many people voted for candidate B? What percent of the votes cast, to the *nearest tenth of a percent*, did candidate A receive?

208. After an ice storm, the following headlines were reported in the Glacier County Times:
Monday: Ice Storm Devastates County - 8 out of every 10 homes lose electrical power
Tuesday: Restoration Begins - Power restored to $\frac{1}{2}$ of affected homes
Wednesday: More Freezing Rain - Power lost by 20% of homes that had power on Tuesday
Based on these headlines, what fractional portion of homes in Glacier County had electrical power on Wednesday?

PERCENT PROBLEMS

209. Twenty-five percent of 88 is the same as what percent of 22?

[A] 40% [B] $12\frac{1}{2}\%$

[C] 50% [D] 100%

210. Linda paid $48 for a jacket that was on sale for 25% of the original price. What was the original price of the jacket?

[A] $72 [B] $192 [C] $60 [D] $96

211. Ninety percent of the ninth grade students at Richbartville High School take algebra. If 180 ninth grade students take algebra, how many ninth grade students do *not* take algebra?

212. A painting that regularly sells for a price of $55 is on sale for 20% off. The sales tax on the painting is 7%. Will the final total cost of the painting differ depending on whether the salesperson deducts the discount before adding the sales tax or takes the discount after computing the sum of the original price and the sales tax on $55?

213. In bowling leagues, some players are awarded extra points called their "handicap." The "handicap" in Anthony's league is 80% of the difference between 200 and the bowler's average. Anthony's average is 145. What is Anthony's "handicap"?

214. Sue bought a picnic table on sale for 50% off the original price. The store charged her 10% tax and her final cost was $22.00. What was the original price of the picnic table?

215. Walter is a waiter at the Towne Diner. He earns a daily wage of $50, plus tips that are equal to 15% of the total cost of the dinners he serves. What was the total cost of the dinners he served if he earned $170 on Tuesday?

216. Rashawn bought a CD that cost $18.99 and paid $20.51, including sales tax. What was the rate of the sales tax?

[A] 8% [B] 3% [C] 5% [D] 2%

217. The world population was 4.2 billion people in 1982. The population in 1999 reached 6 billion. Find the percent of change from 1982 to 1999.

218. A factory packs CD cases into cartons for a music company. Each carton is designed to hold 1,152 CD cases. The Quality Control Unit in the factory expects an error of less than 5% over or under the desired packing number. What is the *least* number and the *most* number of CD cases that could be packed in a carton and still be acceptable to the Quality Control Unit?

FUNCTIONS, LINEAR EQUATIONS

MODELING RELATIONSHIPS

219. Tara buys two items that cost d dollars each. She gives the cashier $20. Which expression represents the change she should receive?

[A] 2d - 20 [B] 20 + 2d

[C] 20 - 2d [D] 20 - d

THREE VIEWS OF A FUNCTION

220. Which linear equation represents the data in the accompanying table?

c	d
0	20.00
1	21.50
2	23.00
3	24.50

[A] d = 20.00c + 1.50 [B] d = 1.50c

[C] d = 1.50c + 20.00 [D] d = 21.50c

221. Which equation could represent the relationship between the x and y values shown in the accompanying table?

x	y
0	2
1	3
2	6
3	11
4	18

[A] $y = x + 2$ [B] $y = x^2 + 2$

[C] $y = x^2$ [D] $y = 2^x$

222. If x and y are defined as indicated by the accompanying table, which equation correctly represents the relationship between x and y?

x	y
2	1
3	3
5	7
7	11

[A] y = 2x - 3 [B] y = x + 2

[C] y = 2x + 2 [D] y = 2x + 3

FAHRENHEIT CONVERSIONS

223. If the temperature in Buffalo is 23° Fahrenheit, what is the temperature in degrees Celsius? [Use the formula $C = \frac{5}{9}(F - 32)$.]

[A] -5 [B] 5 [C] -45 [D] 45

224. The formula $C = \frac{5}{9}(F - 32)$ can be used to find the Celsius temperature (C) for a given Fahrenheit temperature (F). What Celsius temperature is equal to a Fahrenheit temperature of 77°?

[A] 25° [B] 8° [C] 45° [D] 171°

225. The formula for changing Celsius (C) temperature to Fahrenheit (F) temperature is $F = \frac{9}{5}C + 32$. Calculate, to the *nearest degree*, the Fahrenheit temperature when the Celsius temperature is -8.

226.

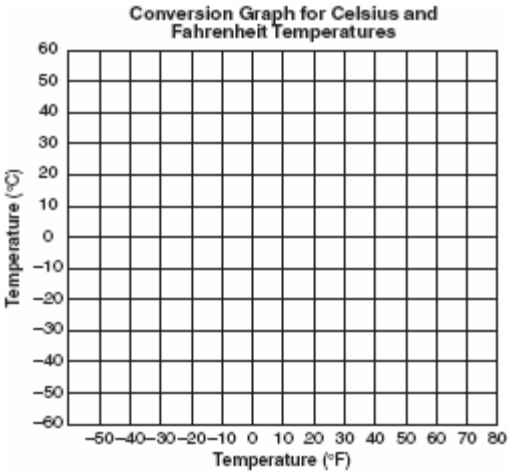

GRAPHING

Connor wants to compare Celsius and Fahrenheit temperatures by drawing a conversion graph. He knows that -40°C = -40°F and that 20°C = 68°F. On the accompanying grid, construct the conversion graph and, using the graph, determine the Celsius equivalent of 25°F.

227. Which graph represents the equation $x = 2$?

[A]
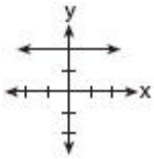

[B]
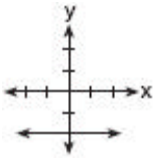

[C]
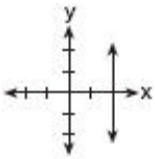

[D]
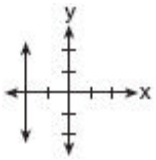

WRITING

228.

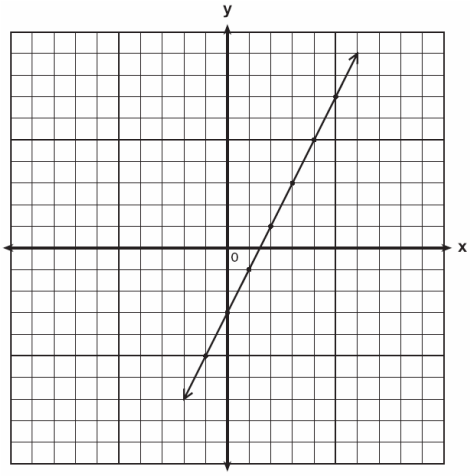

Write the equation for the line shown in the accompanying graph. Explain your answer.

229.

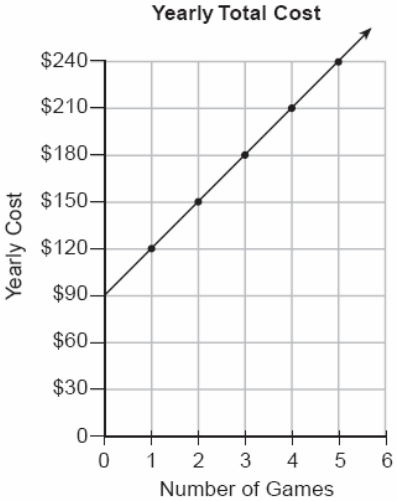

The accompanying graph represents the yearly cost of playing 0 to 5 games of golf at the Shadybrook Golf Course. What is the total cost of joining the club and playing 10 games during the year?

230. Line ℓ contains the points (0,4) and (2,0). Show that the point (-25,81) does or does not lie on line ℓ.

SLOPE, RATE OF CHANGE, DIRECT VARIATION

231. If the value of dependent variable y increases as the value of independent variable x increases, the graph of this relationship could be a

[A] horizontal line [B] vertical line

[C] line with a negative slope

[D] line with a positive slope

232.

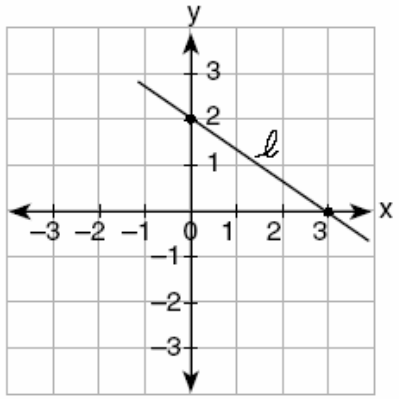

What is the slope of line ℓ in the accompanying diagram?

[A] $-\frac{3}{2}$ [B] $\frac{3}{2}$ [C] $\frac{2}{3}$ [D] $-\frac{2}{3}$

233.

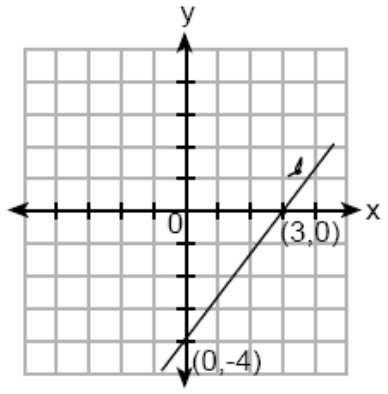

What is the slope of line ℓ shown in the accompanying diagram?

[A] $-\frac{4}{3}$ [B] $\frac{3}{4}$ [C] $\frac{4}{3}$ [D] $-\frac{3}{4}$

234.

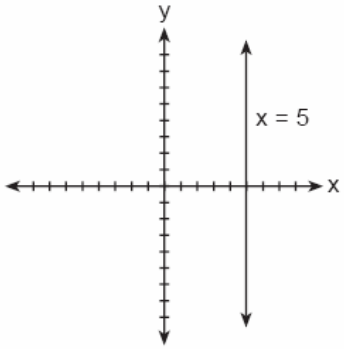

The accompanying figure shows the graph of the equation x = 5.

What is the slope of the line x = 5?

[A] -5 [B] 5 [C] 0 [D] undefined

235.

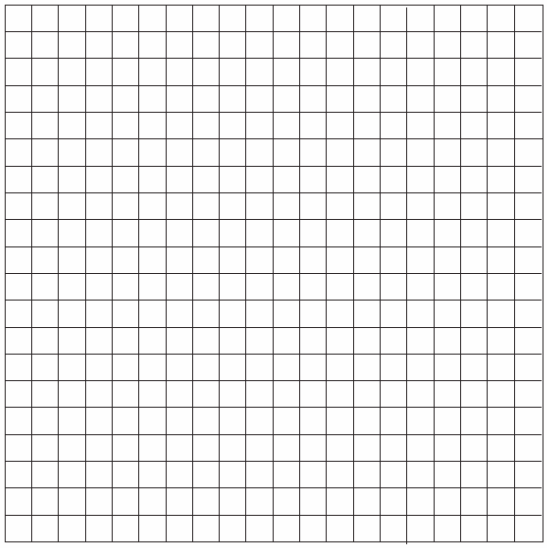

A straight line with slope 5 contains the points (1,2) and (3,K). Find the value of K. [The use of the accompanying grid is optional.]

236.

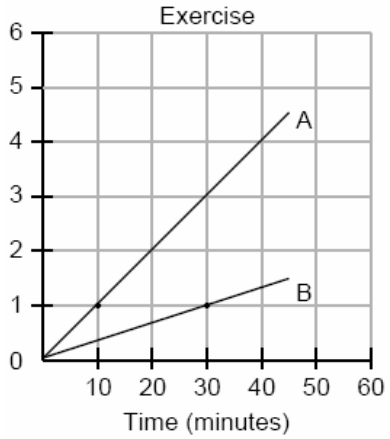

During a 45-minute lunch period, Albert (A) went running and Bill (B) walked for exercise. Their times and distances are shown in the accompanying graph. How much faster was Albert running than Bill was walking, in miles per hour?

237. Which table does not show an example of direct variation?

[A]

x	y
1	$\frac{1}{2}$
2	1
3	$\frac{3}{2}$
4	2

[B]

x	y
–4	–20
–3	–15
–2	–10
–1	–5

[C]

x	y
2	24
4	12
6	8
8	6

[D]

x	y
1	4
2	8
3	12
4	16

Y = MX + B

238. What is the slope of the line whose equation is 2y = 5x + 4?

[A] $\frac{2}{5}$ [B] 5 [C] 2 [D] $\frac{5}{2}$

239. An equation of the line that has a slope of 3 and a y-intercept of -2 is

[A] x = 3y - 2 [B] y = -2x + 3

[C] y = 3x - 2 [D] y = - x

240. If point (-1,0) is on the line whose equation is $y = 2x + b$, what is the value of b?

[A] 0 [B] 1 [C] 3 [D] 2

AX + BY = C

241. What is the slope of the line whose equation is 3x - 4y - 16 = 0?

[A] -4 [B] $\frac{3}{4}$ [C] 3 [D] $\frac{4}{3}$

242. What is the slope of the linear equation 5y - 10x = -15?

[A] 10 [B] -15 [C] -10 [D] 2

243. The line 3x - 2y = 12 has

[A] a slope of 3 and a y-intercept of -2

[B] a slope of $-\frac{3}{2}$ and a y-intercept of 6

[C] a slope of $\frac{3}{2}$ and a y-intercept of -6

[D] a slope of -3 and a y-intercept of -6

PARALLEL & PERPENDICULAR LINES

244. Which equation represents a line parallel to the line $y = 2x - 5$?

[A] $y = 5x - 2$ [B] $y = -\frac{1}{2}x - 5$

[C] $y = -2x - 5$ [D] $y = 2x + 5$

245. Which equation represents a line that is parallel to the line whose equation is $2x + 3y = 12$?

[A] $6y - 4x = 2$ [B] $4x - 6y = 2$

[C] $6x + 4y = -2$ [D] $6y + 4x = 2$

246. Which equation represents a line that is perpendicular to the line whose equation is $-2y = 3x + 7$?

[A] $2y = 3x - 3$ [B] $y = \frac{3}{2}x - 3$

[C] $y = x + 7$ [D] $y = \frac{2}{3}x - 3$

247. Line P and line C lie on a coordinate plane and have equal slopes. Neither line crosses the second or third quadrant. Lines P and C must

[A] be horizontal

[B] form an angle of 45°

[C] be perpendicular [D] be vertical

248. Which properties best describe the coordinate graph of two distinct parallel lines?

[A] same slopes and same intercepts

[B] different slopes and different intercepts

[C] same slopes and different intercepts

[D] different slopes and same intercepts

249. If two lines are parallel and the slope of one of the lines is m, what is the product of their slopes?

[A] $2m$ [B] m^2 [C] 0 [D] 1

250. Shanaya graphed the line represented by the equation y = x - 6.
Write an equation for a line that is parallel to the given line.
Write an equation for a line that is perpendicular to the given line.
Write an equation for a line that is identical to the given line but has different coefficients.

MIDPOINT

251.

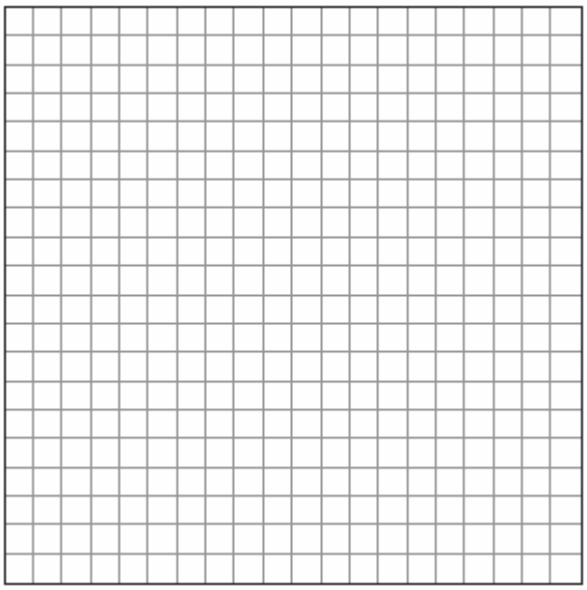

The coordinates of the midpoint of $\overline{AB}$ are (2,4), and the coordinates of point B are (3,7). What are the coordinates of point A? [The use of the accompanying grid is optional.]

252.

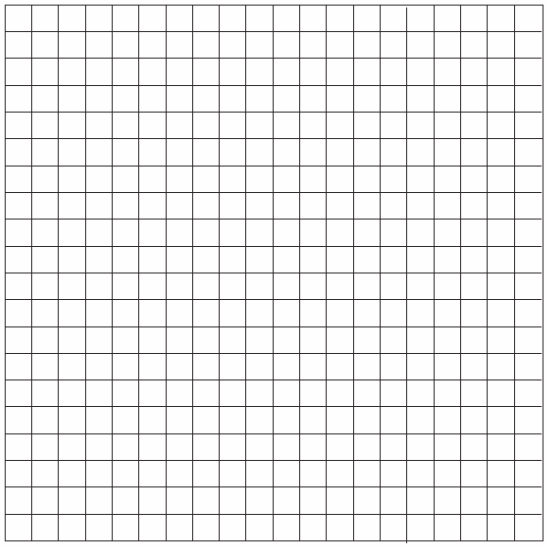

The midpoint M of line segment AB has coordinates (-3,4). If point A is the origin, (0,0), what are the coordinates of point B? [The use of the accompanying grid is optional.]

253. M is the midpoint of $\overline{AB}$. If the coordinates of A are (-1,5) and the coordinates of M are (3,3), what are the coordinates of B?

[A] (1,4) [B] (2,8)

[C] (-5,7) [D] (7,1)

LINEAR SYSTEMS

SOLVING

254. Which ordered pair is the solution of the following system of equations?
$3x + 2y = 4$
$-2x + 2y = 24$

[A] (-4,8) [B] (-4,-8)

[C] (2,-5) [D] (2,-1)

255. What point is the intersection of the graphs of the lines $2x - y = 3$ and $x + y = 3$?

[A] (3, 3) [B] (1, 2)

[C] (3, 0) [D] (2, 1)

256. What is the value of y in the following system of equations?
$2x + 3y = 6$
$2x + y = -2$

[A] 2 [B] 1 [C] 4 [D] -3

WRITING - PRICE OF ONE?

257. Tanisha and Rachel had lunch at the mall. Tanisha ordered three slices of pizza and two colas. Rachel ordered two slices of pizza and three colas. Tanisha's bill was $6.00, and Rachel's bill was $5.25. What was the price of one slice of pizza? What was the price of one cola?

258. When Tony received his weekly allowance, he decided to purchase candy bars for all his friends. Tony bought three Milk Chocolate bars and four Creamy Nougat bars, which cost a total of $4.25 without tax. Then he realized this candy would not be enough for all his friends, so he returned to the store and bought an additional six Milk Chocolate bars and four Creamy Nougat bars, which cost a total of $6.50 without tax. How much did *each* type of candy bar cost?

259. Alexandra purchases two doughnuts and three cookies at a doughnut shop and is charged $3.30. Briana purchases five doughnuts and two cookies at the same shop for $4.95. All the doughnuts have the same price and all the cookies have the same price. Find the cost of one doughnut and find the cost of one cookie.

260. Ramón rented a sprayer and a generator. On his first job, he used each piece of equipment for 6 hours at a total cost of $90. On his second job, he used the sprayer for 4 hours and the generator for 8 hours at a total cost of $100. What was the hourly cost of *each* piece of equipment?

WRITING - HOW MANY OF EACH?

261. Seth has one less than twice the number of compact discs (CDs) that Jason has. Raoul has 53 more CDs than Jason has. If Seth gives Jason 25 CDs, Seth and Jason will have the same number of CDs. How many CDs did *each* of the three boys have to begin with?

262. Three times as many robins as cardinals visited a bird feeder. If a total of 20 robins and cardinals visited the feeder, how many were robins?

[A] 10 [B] 20 [C] 5 [D] 15

263. A group of 148 people is spending five days at a summer camp. The cook ordered 12 pounds of food for each adult and 9 pounds of food for each child. A total of 1,410 pounds of food was ordered.
a Write an equation or a system of equations that describes the above situation and define your variables.
b Using your work from part a, find:
(1) the total number of adults in the group
(2) the total number of children in the group

264. Arielle has a collection of grasshoppers and crickets. She has 561 insects in all. The number of grasshoppers is twice the number of crickets. Find the number of *each* type of insect that she has.

265. Ben had twice as many nickels as dimes. Altogether, Ben had $4.20. How many nickels *and* how many dimes did Ben have?

266. Using only 32-cent and 20-cent stamps, Charlie put $3.36 postage on a package he sent to his sister. He used twice as many 32-cent stamps as 20-cent stamps. Determine how many of *each* type of stamp he used.

267. The owner of a movie theater was counting the money from 1 day's ticket sales. He knew that a total of 150 tickets were sold. Adult tickets cost $7.50 each and children's tickets cost $4.75 each. If the total receipts for the day were $891.25, how many of *each* kind of ticket were sold?

268. There were 100 more balcony tickets than main-floor tickets sold for a concert. The balcony tickets sold for $4 and the main-floor tickets sold for $12. The total amount of sales for both types of tickets was $3,056.
a Write an equation or a system of equations that describes the given situation. Define the variables.
b Find the number of balcony tickets that were sold.

269. The ninth graders at a high school are raising money by selling T-shirts and baseball caps. The number of T-shirts sold was three times the number of caps. The profit they received for each T-shirt sold was $5.00, and the profit on each cap was $2.50. If the students made a total profit of $210, how many T-shirts *and* how many caps were sold?

270. The tickets for a dance recital cost $5.00 for adults and $2.00 for children. If the total number of tickets sold was 295 and the total amount collected was $1,220, how many adult tickets were sold? [Only an algebraic solution can receive full credit.]

271. A ribbon 56 centimeters long is cut into two pieces. One of the pieces is three times longer than the other. Find the lengths, in centimeters, of both pieces of ribbon.

WRITING - RATIO

272. The ratio of Tariq's telephone bill to Pria's telephone bill was 7:5. Tariq's bill was $14 more than Pria's bill. What was Tariq's bill?

[A] $21 [B] $28 [C] $35 [D] $49

273. Two numbers are in the ratio 2:5. If 6 is subtracted from their sum, the result is 50. What is the larger number?

[A] 55 [B] 35 [C] 45 [D] 40

WRITING - MISCELLANEOUS

274. Jamie is 5 years older than her sister Amy. If the sum of their ages is 19, how old is Jamie?

[A] 14 [B] 7 [C] 12 [D] 5

275. A total of 600 tickets were sold for a concert. Twice as many tickets were sold in advance than were sold at the door. If the tickets sold in advance cost $25 each and the tickets sold at the door cost $32 each, how much money was collected for the concert?

WRITING - BREAK-EVEN

276. A hotel charges $20 for the use of its dining room and $2.50 a plate for each dinner. An association gives a dinner and charges $3 a plate but invites four nonpaying guests. If each person has one plate, how many paying persons must attend for the association to collect the exact amount needed to pay the hotel?

[A] 60 [B] 20 [C] 44 [D] 40

277.

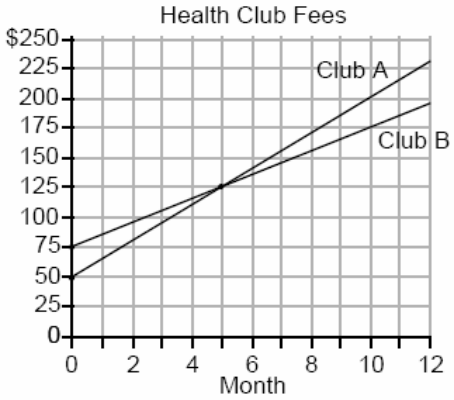

Two health clubs offer different membership plans. The graph below represents the total cost of belonging to Club A and Club B for one year.

a If the yearly cost includes a membership fee plus a monthly charge, what is the membership fee for Club A?
b (1) What is the number of the month when the total cost is the same for both clubs?
(2) What is the total cost for Club A when both plans are the same?
c What is the monthly charge for Club B?

278. Juan has a cellular phone that costs $12.95 per month plus 25¢ per minute for each call. Tiffany has a cellular phone that costs $14.95 per month plus 15¢ per minute for each call. For what number of minutes do the two plans cost the same?

279. At Ron's Rental, a person can rent a big-screen television for $10 a month plus a one-time "wear-and-tear" fee of $100. At Josie's Rental, the charge is $20 a month and an additional charge of $20 for delivery with no "wear-and-tear" fee.
a If c equals the cost, write one equation representing the cost of the rental for m months at Ron's Rental and one equation representing the cost of the rental for m months at Josie's Rental.

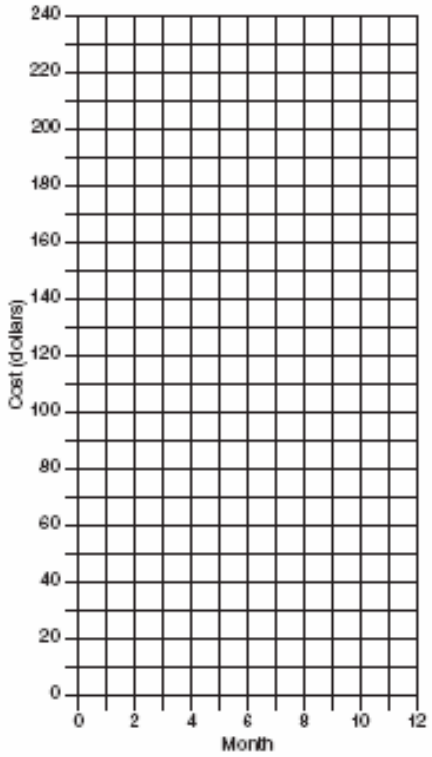

b On the accompanying grid, graph and label each equation.
c From your graph, determine in which month Josie's cost will equal Ron's cost.

280.

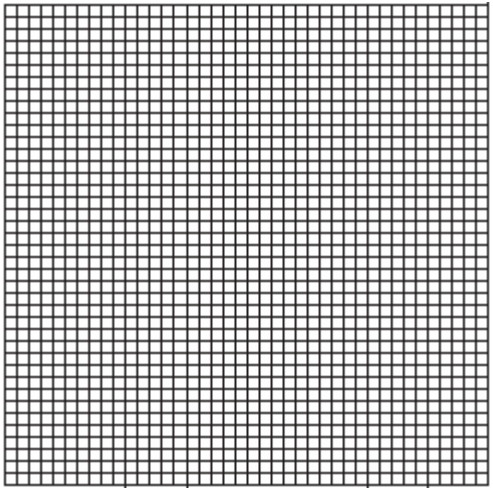

The senior class is sponsoring a dance. The cost of a student disk jockey is $40, and tickets sell for $2 each. Write a linear equation and, on the accompanying grid, graph the equation to represent the relationship between the number of tickets sold and the profit from the dance. Then find how many tickets must be sold to break even.

281.

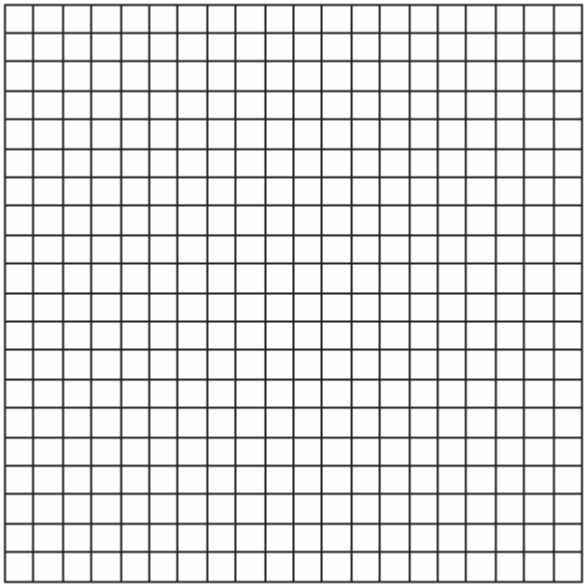

Currently, Tyrone has $60 and his sister has $135. Both get an allowance of $5 each week. Tyrone decides to save his entire allowance, but his sister spends all of hers each week plus an additional $10 each week. After how many weeks will they each have the same amount of money?
[The use of the grid is optional.]

282. The Excel Cable Company has a monthly fee of $32.00 and an additional charge of $8.00 for each premium channel. The Best Cable Company has a monthly fee of $26.00 and additional charge of $10.00 for each premium channel. The Horton family is deciding which of these two cable companies to subscribe to.
a For what number of premium channels will the total monthly subscription fee for the Excel and Best Cable companies be the same?
b The Horton family decides to subscribe to 2 premium channels for a period of one year.
(1) Which cable company should they subscribe to in order to spend less money?
(2) How much money will the Hortons save in one year by using the less expensive company?

LINEAR PROGRAMMING

283.

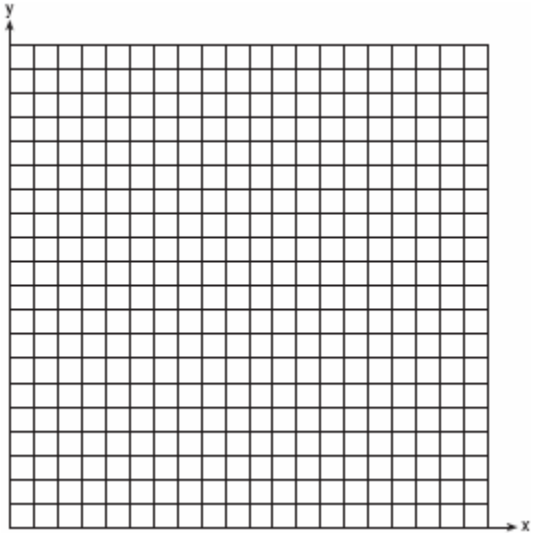

A company manufactures bicycles and skateboards. The company's daily production of bicycles cannot exceed 10, and its daily production of skateboards must be less than or equal to 12. The combined number of bicycles and skateboards cannot be more than 16. If x is the number of bicycles and y is the number of skateboards, graph on the accompanying set of axes the region that contains the number of bicycles and skateboards the company can manufacture daily.

INEQUALITIES

SOLVING, GRAPHING

284. The inequality $\frac{1}{2}x+3<2x-6$ is equivalent to

[A] $x<-\frac{5}{6}$ [B] $x<6$

[C] $x>-\frac{5}{6}$ [D] $x>6$

285.

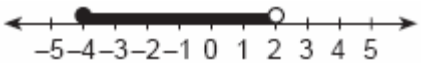

Which inequality is represented in the graph below?

[A] $-4\le x\le 2$ [B] $-4<x<2$

[C] $-4\le x<2$ [D] $-4<x\le 2$

286.

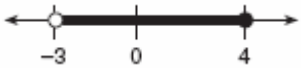

Which inequality is represented in the accompanying graph?

[A] $-3\le x\le 4$ [B] $-3<x\le 4$

[C] $-3<x<4$ [D] $-3\le x<4$

287. Which graph represents the solution set for $2x-4\le 8$ and $x+5\ge 7$?

[A]
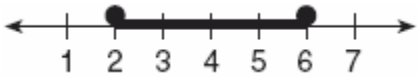

[B]
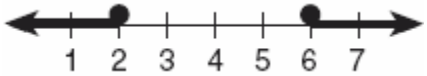

[C]
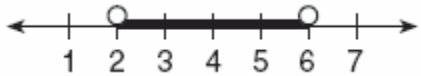

[D]
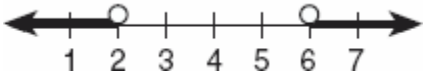

288. If a + b is less than c + d, and d + e is less than a + b, then e is

[A] greater than d [B] equal to c

[C] less than d [D] less than c

289. On June 17, the temperature in New York City ranged from 90° to 99°, while the temperature in Niagara Falls ranged from 60° to 69°. The difference in the temperatures in these two cities must be between

[A] 20° and 30° [B] 30° and 40°

[C] 20° and 40° [D] 25° and 35°

290.

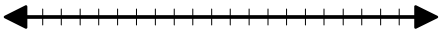

The manufacturer of Ron's car recommends that the tire pressure be at least 26 pounds per square inch and less than 35 pounds per square inch. On the accompanying number line, graph the inequality that represents the recommended tire pressure.

INTERPRETING SOLUTIONS

291. In the set of positive integers, what is the solution set of the inequality 2x - 3 < 5?

[A] {0, 1, 2, 3} [B] {1, 2, 3}

[C] {0, 1, 2, 3, 4} [D] {1, 2, 3, 4}

292. Which number is in the solution set of the inequality 5x + 3 > 38?

[A] 8 [B] 5 [C] 7 [D] 6

293. There are 461 students and 20 teachers taking buses on a trip to a museum. Each bus can seat a maximum of 52. What is the least number of buses needed for the trip?

[A] 9 [B] 8 [C] 10 [D] 11

294. In a hockey league, 87 players play on seven different teams. Each team has at least 12 players. What is the largest possible number of players on any one team?

[A] 13 [B] 14 [C] 15 [D] 21

295. Find all negative odd integers that satisfy the following inequality:
$-3x+1 \le 17$

296. A doughnut shop charges $0.70 for each doughnut and $0.30 for a carryout box. Shirley has $5.00 to spend. At most, how many doughnuts can she buy if she also wants them in one carryout box?

297. A swimmer plans to swim at least 100 laps during a 6-day period. During this period, the swimmer will increase the number of laps completed each day by one lap. What is the *least* number of laps the swimmer must complete on the first day?

LINEAR INEQUALITIES

298. In the graph of $y \le -x$, which quadrant is completely shaded?

[A] III [B] II [C] IV [D] I

299.

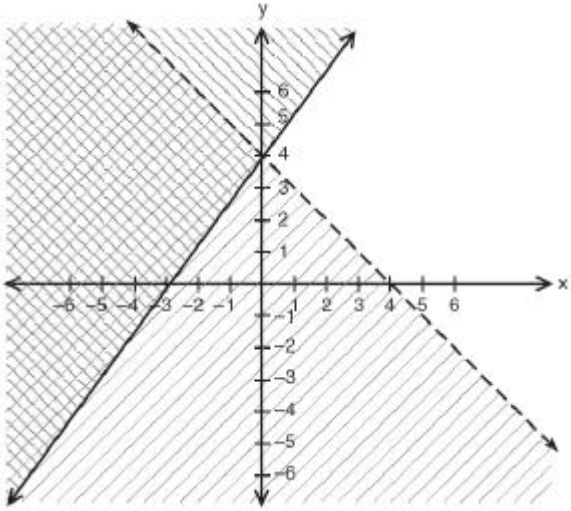

Which point is in the solution set of the system of inequalities shown in the accompanying graph?

[A] (0, 4) [B] (4, -1)

[C] (2, 4) [D] (-4, 1)

QUADRATICS

GRAPHING

300.

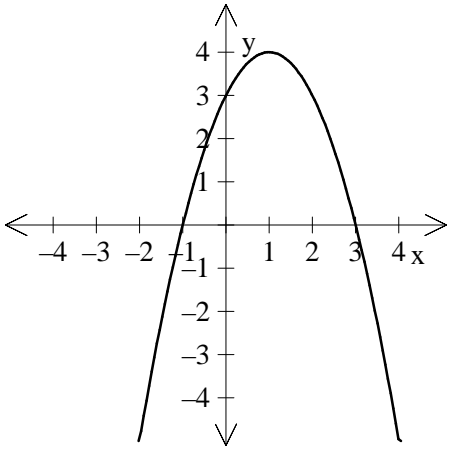

Which is an equation of the parabola shown in the accompanying diagram?

[A] $y=-x^2+2x+3$ [B] $y=x^2+2x+3$

[C] $y=-x^2-2x+3$ [D] $y=x^2-2x+3$

301. Amy tossed a ball in the air in such a way that the path of the ball was modeled by the equation $y = -x^2 + 6x$. In the equation, y represents the height of the ball in feet and x is the time in seconds.

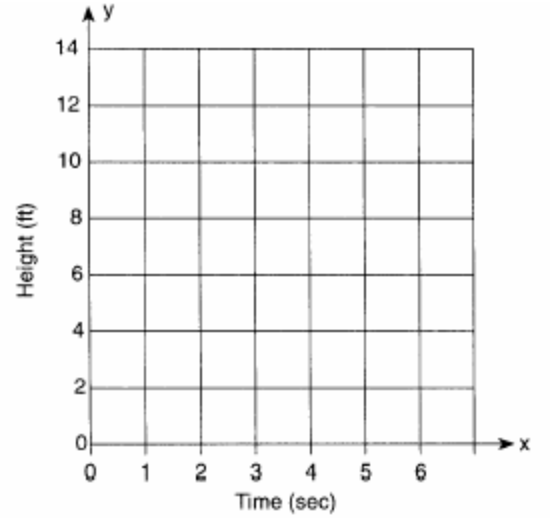

a Graph $y = -x^2 + 6x$ for $0 \le x \le 6$ on the grid provided below.

b At what time, x, is the ball at its highest point?

302.

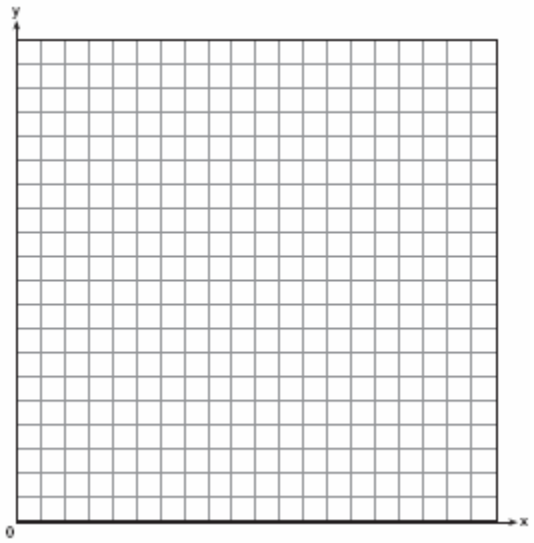

An architect is designing a museum entranceway in the shape of a parabolic arch represented by the equation $y = -x^2 + 20x$, where $0 \le x \le 20$ and all dimensions are expressed in feet. On the accompanying set of axes, sketch a graph of the arch and determine its maximum height, in feet.

303. Tom throws a ball into the air. The ball travels on a parabolic path represented by the equation $h = -8t^2 + 40t$, where h is the height, in feet, and t is the time, in seconds.
a.

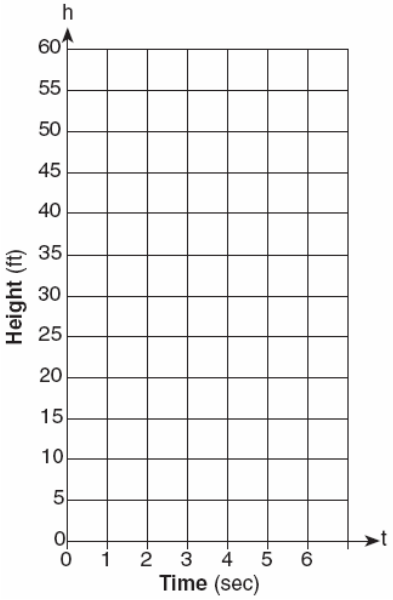

On the accompanying set of axes, graph the equation from t = 0 to t = 5 seconds, including all integral values of t from 0 to 5.

b. What is the value of t at which h has its greatest value?

304. An arch is built so that it is 6 feet wide at the base. Its shape can be re presented by a parabola with the equation $y = -2x^2 + 12x$, where y is the height of the arch.

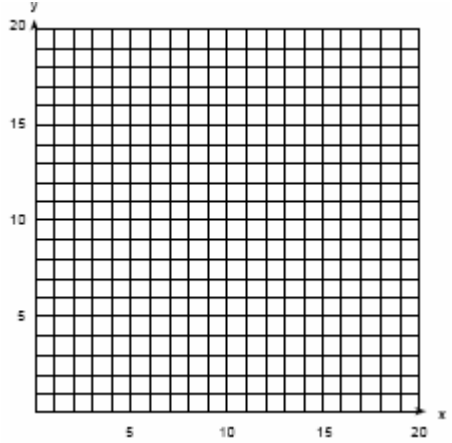

a Graph the parabola from x = 0 to x = 6 on the grid below.

b Determine the maximum height, y, of the arch .

SOLVING

305. What is the solution set of the equation $3x^2 = 48$?

[A] {4, 4} [B] {4, -4}

[C] {-2, -8} [D] {2, 8}

306.

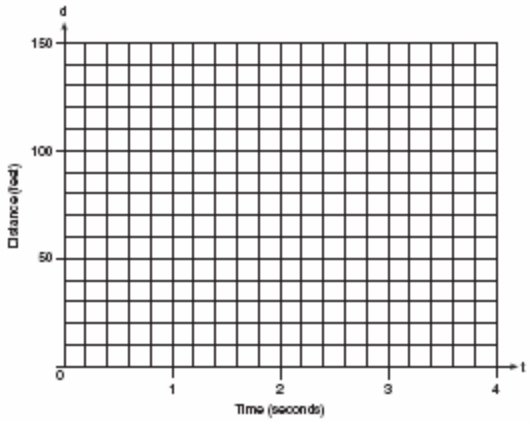

Greg is in a car at the top of a roller-coaster ride. The distance, d, of the car from the ground as the car descends is determined by the equation $d = 144 - 16t^2$, where t is the number of seconds it takes the car to travel down to each point on the ride. How many seconds will it take Greg to reach the ground?
For an algebraic solution show your work here.
For a graphic solution show your work here.

SYSTEMS

307.

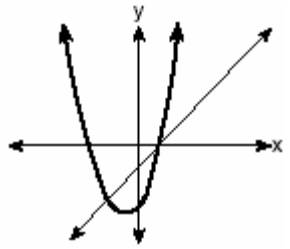

The accompanying diagram shows the graphs of a linear equation and a quadratic equation.

How many solutions are there to this system of equations?

[A] 3 [B] 2 [C] 0 [D] 1

308. The graphs of the equations $y = x^2 + 4x - 1$ and $y + 3 = x$ are drawn on the same set of axes. At which point do the graphs intersect?

[A] (-2, 1) [B] (-2, -5)

[C] (1, -2) [D] (1, 4)

309.

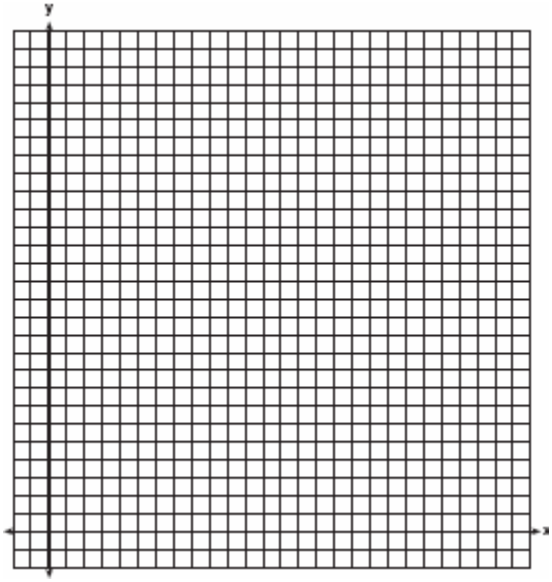

A rocket is launched from the ground and follows a parabolic path represented by the equation $y = -x^2 + 10x$. At the same time, a flare is launched from a height of 10 feet and follows a straight path represented by the equation y = -x + 10. Using the accompanying set of axes, graph the equations that represent the paths of the rocket and the flare, and find the coordinates of the point or points where the paths intersect.

POWERS

ZERO AND NEGATIVE

310. What is the value of 3^{-2}?

[A] $\frac{1}{9}$ [B] $-\frac{1}{9}$ [C] 9 [D] -9

311. Which expression is equaivalent to $x^{-1} \bullet y^2$?

[A] $\frac{y^2}{x}$ [B] xy^2 [C] xy^{-2} [D] $\frac{x}{y^2}$

312. Which expression is equivalent to x^{-4}?

[A] $\frac{1}{x^4}$ [B] 0 [C] x^4 [D] $-4x$

WRITING IN SCIENTIFIC NOTATION

313. Expressed in decimal notation, 4.726×10^{-3} is

[A] 4,726 [B] 0.004726
[C] 0.04726 [D] 472.6

314. The number 8.375×10^{-3} is equivalent to

[A] 0.008375 [B] 0.08375
[C] 0.0008375 [D] 8,375

315. The number 1.56×10^{-2} is equivalent to

[A] 156 [B] 0.0156
[C] 0.00156 [D] 0.156

316. Which expression is equivalent to 6.02×10^{23}?

[A] 0.602×10^{21} [B] 60.2×10^{21}
[C] 6020×10^{21} [D] 602×10^{21}

317. If 0.0347 is written by a scientist in the form 3.47×10^{n}, the value of n is

[A] 3 [B] -3 [C] 2 [D] -2

318. The distance from Earth to the Sun is approximately 93 million miles. A scientist would write that number as

[A] 93×10^{10} [B] 93×10^{7}
[C] 9.3×10^{7} [D] 9.3×10^{6}

319. The approximate number of seconds in a year is 32,000,000. When this number is written in scientific notation, the numerical value of the exponent is

[A] 8 [B] 7 [C] -7 [D] 6

320. The mass of an orchid seed is approximately 0.0000035 gram. Written in scientific notation, that mass is equivalent to 3.5×10^{n}. What is the value of *n*?

[A] -8 [B] -6 [C] -5 [D] -7

USING SCIENTIFIC NOTATION

321. If 3.85×10^{6} is divided by 385×10^{4}, the result is

[A] 0.01 [B] 3.85×10^{10}
[C] 1 [D] 3.85×10^{4}

322. What is the value of $\frac{6.3\times10^{8}}{3\times10^{4}}$ in scientific notation?

[A] 2.1×10^{-4} [B] 2.1×10^{4}
[C] 2.1×10^{-2} [D] 2.1×10^{2}

323. If the number of molecules in 1 mole of a substance is 6.02×10^{23}, then the number of molecules in 100 moles is

[A] 6.02×10^{25} [B] 6.02×10^{21}
[C] 6.02×10^{22} [D] 6.02×10^{24}

324. If the mass of a proton is 1.67×10^{-24} gram, what is the mass of 1,000 protons?

[A] 1.67×10^{-21} [B] 1.67×10^{-23}
[C] 1.67×10^{-22} [D] 1.67×10^{-27}

325. The distance from Earth to the imaginary planet Med is 1.7×10^{7} miles. If a spaceship is capable of traveling 1,420 miles per hour, how many days will it take the spaceship to reach the planet Med? Round your answer to the *nearest day*.

MULTIPLYING

326. The expression $8^{-4}\bullet8^{6}$ is equivalent to

[A] 8^{10} [B] 8^{2} [C] 8^{-2} [D] 8^{-24}

327. The expression $3^2 \bullet 3^3 \bullet 3^4$ is equivalent to

[A] 3^9 [B] 3^{24} [C] 27^9 [D] 27^{24}

328. The expression $2^3 \bullet 4^2$ is equivalent to

[A] 8^6 [B] 2^{12} [C] 8^5 [D] 2^7

329. The expression $(x^2z^3)(xy^2z)$ is equivalent to

[A] $x^2y^2z^3$ [B] $x^4y^2z^5$

[C] $x^3y^3z^4$ [D] $x^3y^2z^4$

330. The product of $2x^3$ and $6x^5$ is

[A] $12x^{15}$ [B] $10x^{15}$

[C] $10x^8$ [D] $12x^8$

331. The product of $3x^2y$ and $-4xy^3$ is

[A] $-12x^2y^3$ [B] $12x^2y^3$

[C] $-12x^3y^4$ [D] $12x^3y^4$

332. The product of $3x^5$ and $2x^4$ is

[A] $6x^{20}$ [B] $6x^9$ [C] $5x^{20}$ [D] $5x^9$

333. The product of $4x^2y$ and $2xy^3$ is

[A] $8x^2y^3$ [B] $8x^2y^4$

[C] $8x^3y^4$ [D] $8x^3y^3$

DIVIDING

334. When $-9x^5$ is divided by $-3x^3$, $x \neq 0$, the quotient is

[A] $3x^2$ [B] $-27x^{15}$

[C] $-3x^2$ [D] $27x^8$

335. The quotient of $-\frac{15x^8}{5x^2}$, $x \neq 0$, is

[A] $-10x^4$ [B] $-3x^6$

[C] $-3x^4$ [D] $-10x^6$

336. If $x \neq 0$, then $\frac{(x^2)^3}{x^5} \bullet 1000$ is equivalent to

[A] $1000x$ [B] $1000 + x$

[C] 0 [D] 1000

RAISING

337. Expressed in its simplest form, $(3x^3)(2y)^2(4x^4)$ is equivalent to

[A] $48x^{12}y^2$ [B] $48x^7y^2$

[C] $24x^7y^2$ [D] $24x^{12}y^2$

POLYNOMIALS

OPERATIONS

338. The sum of $3x^2 + x + 8$ and $x^2 - 9$ can be expressed as

[A] $4x^2 + x - 1$ [B] $4x^2 + x - 17$

[C] $3x^4 + x - 1$ [D] $4x^4 + x - 1$

339. The sum of $3x^2 + 4x - 2$ and $x^2 - 5x + 3$ is

[A] $4x^2 - x + 1$ [B] $4x^2 - x - 1$

[C] $4x^2 + x - 1$ [D] $4x^2 + x + 1$

340. If $2x^2 - 4x + 6$ is subtracted from $5x^2 + 8x - 2$, the difference is

[A] $-3x^2 + 4x + 4$ [B] $-3x^2 - 12x + 8$

[C] $3x^2 + 12x - 8$ [D] $3x^2 + 4x + 4$

341. The expression $(3x^2 + 2xy + 7) - (6x^2 - 4xy + 3)$ is equivalent to

[A] $-3x^2 - 2xy + 4$ [B] $-3x^2 + 6xy + 4$

[C] $3x^2 - 6xy - 4$ [D] $3x^2 - 2xy + 4$

342. When $3a^2 - 2a + 5$ is subtracted from $a^2 + a - 1$, the result is

[A] $-2a^2 + 3a - 6$ [B] $2a^2 - 3a - 6$

[C] $2a^2 - 3a + 6$ [D] $-2a^2 + 3a + 6$

343. When $3x^2 - 2x + 1$ is subtracted from $2x^2 + 7x + 5$, the result will be

[A] $x^2 - 9x - 4$ [B] $-x^2 + 9x + 4$

[C] $x^2 + 5x + 6$ [D] $-x^2 + 5x + 6$

344. When $-2x^2 + 4x + 2$ is subtracted from $x^2 + 6x - 4$, the result is

[A] $3x^2 + 2x - 6$ [B] $-x^2 + 10x - 2$

[C] $-3x^2 - 2x + 6$ [D] $2x^2 - 2x - 6$

345. If $2x^2 - x + 6$ is subtracted from $x^2 + 3x - 2$, the result is

[A] $x^2 - 4x + 8$ [B] $x^2 + 2x - 8$

[C] $-x^2 + 2x - 8$ [D] $-x^2 + 4x - 8$

346. When $3x^2 - 8x$ is subtracted from $2x^2 + 3x$, the difference is

[A] $-x^2 - 11x$ [B] $-x^2 - 5x$

[C] $x^2 - 5x$ [D] $-x^2 + 11x$

347. The expression $(x^2 - 5x - 2) - (-6x^2 - 7x - 3)$ is equivalent to

[A] $7x^2 - 2x + 1$ [B] $7x^2 + 2x - 5$

[C] $7x^2 + 2x + 1$ [D] $7x^2 - 12x - 5$

348. The expression $(a^2 + b^2)^2$ is equivalent to

[A] $a^4 + 4a^2b^2 + b^4$ [B] $a^4 + a^2b^2 + b^4$

[C] $a^4 + b^4$ [D] $a^4 + 2a^2b^2 + b^4$

349. The expression $(x - 6)^2$ is equivalent to

[A] $x^2 + 12x + 36$ [B] $x^2 + 36$

[C] $x^2 - 36$ [D] $x^2 - 12x + 36$

350. Subtract $5x^2 - 7x - 6$ from $9x^2 + 3x - 4$.

FACTORING

351. If $3x$ is one factor of $3x^2 - 9x$, what is the other factor?

[A] $x^2 - 6x$ [B] $3x$

[C] $x + 3$ [D] $x - 3$

352. If one factor of $56x^4y^3 - 42x^2y^6$ is $14x^2y^3$, what is the other factor?

[A] $4x^2 - 3y^2$ [B] $4x^2y - 3xy^2$

[C] $4x^2y - 3xy^3$ [D] $4x^2 - 3y^3$

353. When $3x^2 - 6x$ is divided by $3x$, the result is

[A] $2x$ [B] $x + 2$

[C] $-2x$ [D] $x - 2$

354. Which expression is a factor of $x^2 + 2x - 15$

[A] (x + 15) [B] (x - 3)

[C] (x - 5) [D] (x + 3)

355. What are the factors of $x^2 - 10x - 24$?

[A] (x - 4)(x - 6) [B] (x - 12)(x + 2)

[C] (x - 4)(x + 6) [D] (x + 12)(x - 2)

356. Which expression is a factor of $n^2 + 3n - 54$?

[A] $n + 9$ [B] $n^2 + 9$

[C] $n + 6$ [D] $n - 9$

357. What is a common factor of $x^2 - 9$ and $x^2 - 5x + 6$?

[A] $x - 3$ [B] $x + 3$

[C] x^2 [D] $x - 2$

358. Expressed in factored form, the binomial $4a^2 - 9b^2$ is equivalent to

[A] (2a + 3b)(2a - 3b)

[B] (2a - 9b)(2a + b) [C] (4a - 3b)(a + 3b)

[D] (2a - 3b)(2a - 3b)

359. One of the factors of $4x^2 - 9$ is

[A] (x - 3) [B] (4x - 3)

[C] (x + 3) [D] (2x + 3)

360. Factor completely: $3x^2 - 27$

[A] $3(x+3)(x-9)$ [B] $3(x-3)^2$

[C] $3(x^2 - 27)$ [D] $3(x+3)(x-3)$

361. Written in simplest factored form, the binomial $2x^2 - 50$ can be expressed as

[A] (x - 5)(x + 5) [B] 2x(x - 50)

[C] 2(x- 5)(x - 5) [D] 2(x - 5)(x + 5)

362. Factor completely: $3x^2 + 12x - 42$

363. Factor completely: $3ax^2 - 27a$

SOLVING

364. If $(x-4)$ is a factor of $x^2 - x - w = 0$, then the value of w is

[A] -3 [B] -12 [C] 12 [D] 3

365. One root of the equation $2x^2 - x - 15 = 0$ is

[A] $\frac{3}{2}$ [B] $\frac{5}{2}$ [C] 3 [D] -3

366. If $2ax - 5x = 2$, then x is equivalent to

[A] $\frac{1}{a-5}$ [B] $7 - 2a$

[C] $\frac{2+5a}{2a}$ [D] $\frac{2}{2a-5}$

367. The larger root of the equation (x + 4)(x - 3) = 0 is

[A] -3 [B] -4 [C] 3 [D] 4

368. What is the solution set of the equation $3x^2 - 34x - 24 = 0$?

[A] $\{-2,6\}$ [B] $\left\{-12, \frac{2}{3}\right\}$

[C] $\left\{-\frac{2}{3}, 12\right\}$ [D] $\{-6,2\}$

369. The solution set for the equation $x^2 - 2x - 15 = 0$ is

[A] {5,3} [B] {-5,3}

[C] {5,-3} [D] {-5,-3}

370. What is the solution set of $m^2 - 3m - 10 = 0$?

[A] {2,-5} [B] {5,-2}

[C] {3,10} [D] {3,-10}

371. What is the solution set of the equation $x^2 - 5x - 24 = 0$?

[A] {-3,8} [B] {3,8}

[C] {3,-8} [D] {-3,-8}

372. What is the solution set for the equation $x^2 - 5x + 6 = 0$

[A] {6,-1} [B] {-6,1}

[C] {-2,-3} [D] {2,3}

373. What is the solution set of the equation $x^2 + 11x + 28 = 0$?

[A] {3,4} [B] {-7,4}

[C] {-3,-4} [D] {-7,-4}

374. Solve for x: $x^2 + 3x - 40 = 0$

375. Solve for x: $x^2 + 3x - 28 = 0$

376.

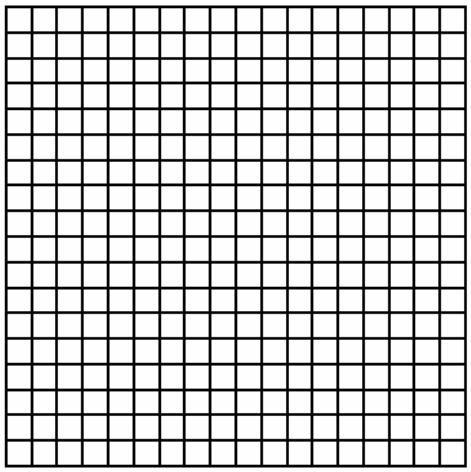

Solve the following system of equations algebraically or graphically for x and y:
$y = x^2 + 2x - 1$
$y = 3x + 5$
For an algebraic solution, show your work here .
For a graphic solution, show your work here.

377. Solve the following system of equations algebraically.
$y = x^2 + 4x - 2$
$y = 2x + 1$

378. Three brothers have ages that are consecutive even integers. The product of the first and third boys' ages is 20 more than twice the second boy's age. Find the age of *each* of the three boys.

379. Find three consecutive odd integers such that the product of the first and the second exceeds the third by 8.

380.

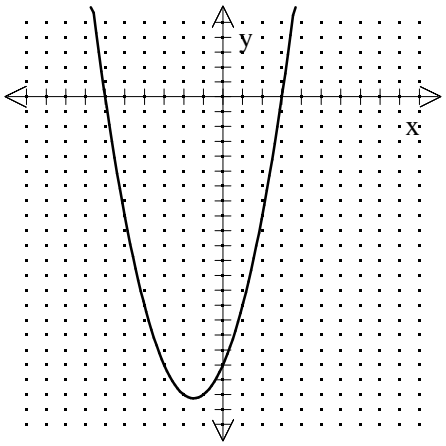

The graph of a quadratic equation is shown in the accompanying diagram. The scale on the axes is a unit scale. Write an equation of this graph in standard form.

RADICALS, RATIONALS

RADICALS

381. The expression $\sqrt{50}$ can be simplified to

[A] $5\sqrt{2}$ [B] $5\sqrt{10}$
[C] $2\sqrt{25}$ [D] $25\sqrt{2}$

382. If x > 0, the expression $\left(\sqrt{x}\right)\left(\sqrt{2x}\right)$ is equivalent to

[A] $x\sqrt{2}$ [B] $\sqrt{2x}$
[C] $2x$ [D] $x^2\sqrt{2}$

383. If a > 0, then $\sqrt{9a^2 + 16a^2}$ equals

[A] $5a$ [B] $\sqrt{7a}$ [C] $7a$ [D] $5\sqrt{a}$

384. When $\sqrt{72}$ is expressed in simplest $a\sqrt{b}$ from, what is the value of a?

[A] 6 [B] 8 [C] 3 [D] 2

385. The sum of $\sqrt{18}$ and $\sqrt{72}$ is

[A] $6\sqrt{3}$ [B] $3\sqrt{10}$
[C] $9\sqrt{2}$ [D] $\sqrt{90}$

386. The sum of $\sqrt{75}$ and $\sqrt{3}$ is

[A] 18 [B] $6\sqrt{3}$ [C] 15 [D] $\sqrt{78}$

387. The expression $\sqrt{27}+\sqrt{12}$ is equivalent to

[A] $5\sqrt{3}$ [B] $13\sqrt{3}$

[C] $\sqrt{39}$ [D] $5\sqrt{6}$

388. The expression $2\sqrt{50}-\sqrt{2}$ is equivalent to

[A] $9\sqrt{2}$ [B] 10

[C] $49\sqrt{2}$ [D] $2\sqrt{48}$

389. The expression $\sqrt{90}\bullet\sqrt{40}-\sqrt{8}\bullet\sqrt{18}$ simplifies to

[A] 864 [B] 3,456 [C] 48 [D] 22.9

390. The expression $\sqrt{50}+\sqrt{32}$ is equivalent to

[A] 18 [B] $9\sqrt{2}$ [C] $\sqrt{82}$ [D] 6

391. Simplify: $\sqrt{50r^2s^4}$

RATIONALS

392. For which value of x is the expression $\frac{x-7}{x+2}$ undefined?

[A] 0 [B] 2 [C] -2 [D] 7

393. For which value of x is the expression $\frac{3x-6}{x-4}$ undefined?

[A] 0 [B] 4 [C] -4 [D] 2

394. If $x \neq 0$, the expression $\frac{x^2+2x}{x}$ is equivalent to

[A] x + 2 [B] 3x [C] 2 [D] 4

395. Which polynomial is the quotient of $\frac{6x^3+9x^2+3x}{3x}$?

[A] $2x+3$ [B] $2x^2+3x$

[C] $2x^2+3x+1$ [D] $6x^2+9x$

396. Which expression is equivalent to $\frac{a}{x}+\frac{b}{2x}$?

[A] $\frac{a+b}{3x}$ [B] $\frac{2a+b}{2x}$

[C] $\frac{a+b}{2x}$ [D] $\frac{2a+b}{x}$

397. Expressed as a single fraction, what is $\frac{1}{x+1}+\frac{1}{x}$, $x \neq 0,-1$?

[A] $\frac{2x+3}{x^2+x}$ [B] $\frac{3}{x^2}$

[C] $\frac{2}{2x+1}$ [D] $\frac{2x+1}{x^2+x}$

398. The sum of $\frac{3}{x}+\frac{2}{5}$, $x \neq 0$, is

[A] $\frac{2x+15}{x+5}$ [B] $\frac{5}{x+5}$

[C] $\frac{1}{x}$ [D] $\frac{2x+15}{5x}$

399. What is the sum of $\frac{2}{x}$ and $\frac{x}{2}$?

[A] $\frac{4+x}{2x}$ [B] 1

[C] $\frac{2+x}{2x}$ [D] $\frac{4+x^2}{2x}$

400. The expression $\frac{y}{x}-\frac{1}{2}$ is equivalent to

[A] $\frac{1-y}{2x}$ [B] $\frac{y-1}{x-2}$

[C] $\frac{2y-x}{2x}$ [D] $\frac{x-2y}{2x}$

401. What is the least common denominator of $\frac{1}{2}, \frac{2}{7x}, and\ \frac{5}{x}$?

[A] $14x^2$ [B] $9x$ [C] $2x$ [D] $14x$

402. Simplify: $\frac{9x^2-15xy}{9x^2-25y^2}$

403. Perform the indicated operation and express the result in simplest terms:
$\frac{x}{x+3} \div \frac{3x}{x^2-9}$

404. Solve for all values of x that satisfy the equation $\frac{x}{x+3}=\frac{5}{x+7}$.

405. Solve algebraically for x: $\frac{1}{x}=\frac{x+1}{6}$

ANGLES

CONSTRUCTIONS

406.

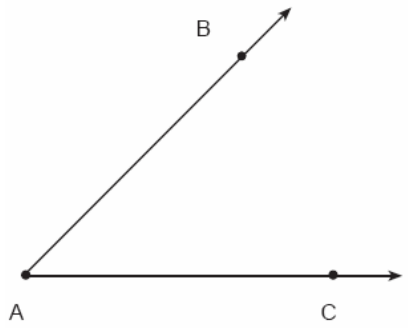

Using only a ruler and compass, construct the bisector of angle BAC in the accompanying diagram.

407.

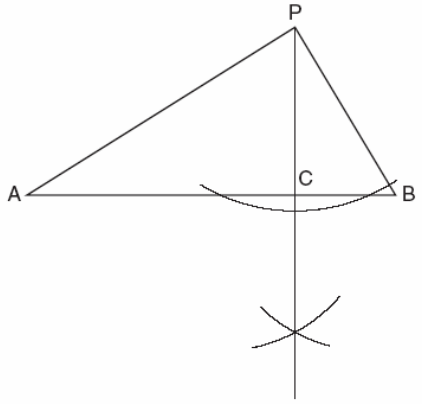

In the accompanying diagram of a construction, what does $\overline{PC}$ represent?

[A] the perpendicular bisector of $\overline{AB}$

[B] an altitude drawn to $\overline{AB}$

[C] the bisector of $\angle APB$

[D] a median drawn to $\overline{AB}$

408.

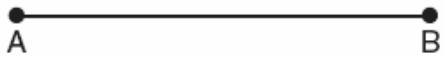

Using only a compass and a straightedge, construct the perpendicular bisector of $\overline{AB}$ and label it *c*. [Leave all construction marks.]

409.

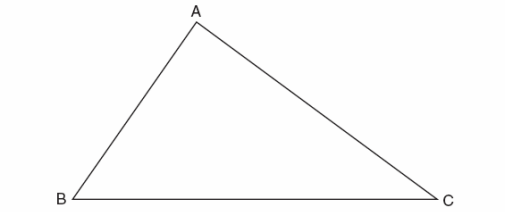

On the accompanying diagram of ΔABC, use a compass and a straightedge to construct a median from A to $\overline{BC}$.

410.

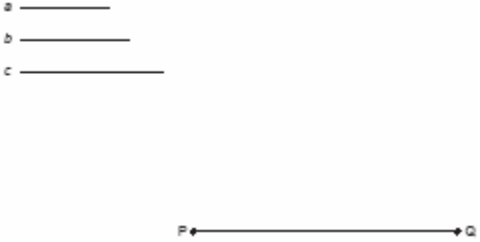

Construct a triangle with sides of lengths a, b, and c, as shown below. Be sure the longest side of your triangle lies on and that point P is one of the triangle's vertices. [*Show all arcs necessary for a valid construction.*]

COMPLEMENTARY, SUPPLEMENTARY, VERTICAL

411. If the measure of an angle is represented by 2x, which expression represents the measure of its complement?

[A] 90 - 2x [B] 180 - 2x

[C] 88x [D] 90 + 2x

412. Two angles are complementary. One angle has a measure that is five times the measure of the other angle. What is the measure, in degrees, of the larger angle?

413. The ratio of two supplementary angles is 2:7. What is the measure of the *smaller* angle?

[A] 20° [B] 10° [C] 40° [D] 14°

414.

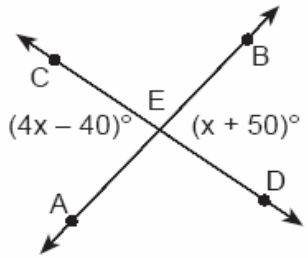

In the accompanying diagram, $\overline{AB}$ and $\overline{CD}$ intersect at E. If $m\angle AEC = 4x - 40$ and $m\angle BED = x + 50$, find the number of degrees in $\angle AEC$.

415.

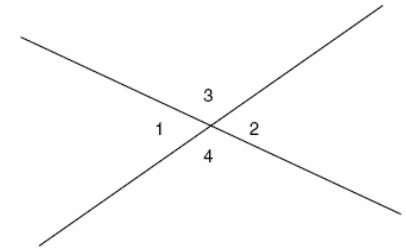

In the accompanying figure, two lines intersect, $m\angle 3 = 6t + 30$, and $m\angle 2 = 8t - 60$. Find the number of degrees in m$\angle 4$.

416. $\overline{AB}$ and $\overline{CD}$ intersect at point E, $m\angle AEC = 6x + 20$, and $m\angle DEB = 10x$. What is the value of x?

[A] $4\frac{3}{8}$ [B] 10 [C] $21\frac{1}{4}$ [D] 5

PARALLEL LINES

417.

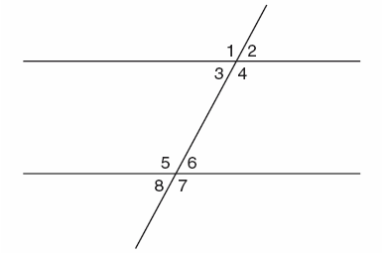

In the accompanying figure, what is one pair of alternate interior angles?

[A] $\angle 4$ and $\angle 5$ [B] $\angle 4$ and $\angle 6$

[C] $\angle 1$ and $\angle 2$ [D] $\angle 6$ and $\angle 8$

418.

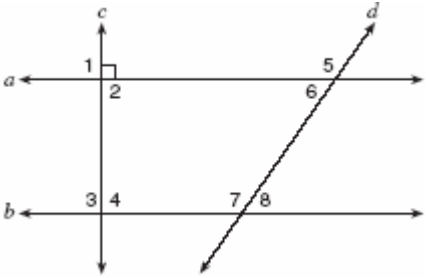

In the accompanying diagram, lines a and b are parallel, and lines c and d are transversals.

Which angle is congruent to angle 8?

[A] 3 [B] 6 [C] 4 [D] 5

419.

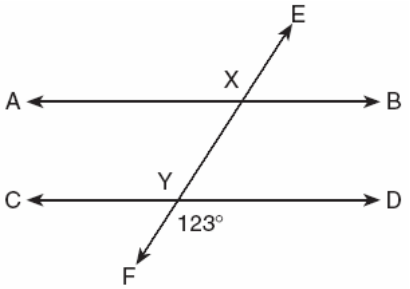

In the accompanying diagram, parallel lines $\overline{AB}$ and $\overline{CD}$ are intersected by transversal $\overline{EF}$ at points X and Y, and $m\angle FYD = 123$. Find $m\angle AXY$.

420.

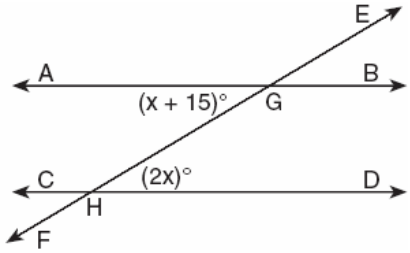

In the accompanying diagram, parallel lines $\overline{AB}$ and $\overline{CD}$ are intersected by transversal $\overline{EF}$ at points G and H, respectively, $m\angle AGH = x + 15$, and $m\angle GHD = 2x$.

Which equation can be used to find the value of x?

[A] 2x = x + 15 [B] 2x(x + 15) = 0

[C] 2x + x + 15 = 90

[D] 2x + x + 15 = 180

421.

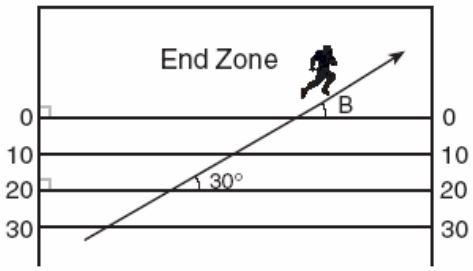

The accompanying diagram shows a football player crossing the 20-yard line at an angle of 30° and continuing along the same path.

What is the measure of angle B, where the player crosses into the end zone?

[A] 180° [B] 60° [C] 150° [D] 30°

422.

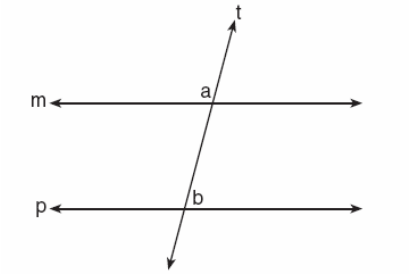

In the accompanying diagram, line m is parallel to line p, line t is a transversal, $m\angle a = 3x + 12$, and $m\angle b = 2x + 13$. Find the value of x.

423.

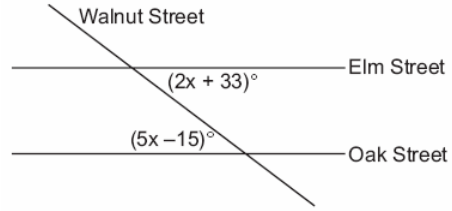

Two parallel roads, Elm Street and Oak Street, are crossed by a third, Walnut Street, as shown in the accompanying diagram. Find the number of degrees in the acute angle formed by the intersection of Walnut Street and Elm Street.

TRIANGLES

INTERIOR AND EXTERIOR ANGLES OF TRIANGLES

424.

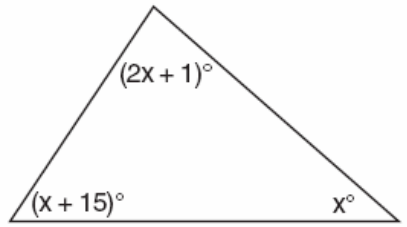

What is the measure of the largest angle in the accompanying triangle?

[A] 83 [B] 56 [C] 41 [D] 46.5

425. In ΔABC, the measure of $\angle B$ is 21 less than four times the measure of $\angle A$, and the measure of $\angle C$ is 1 more than five times the measure of $\angle A$. Find the measure, in degrees, of *each* angle of ΔABC.

426.

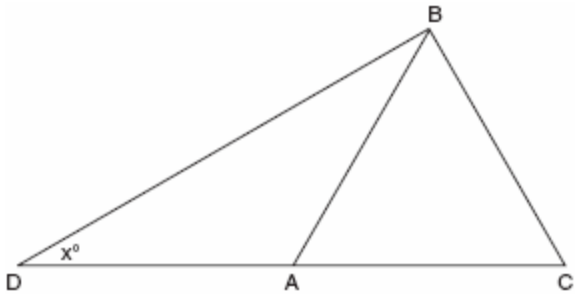

In the accompanying diagram of ΔBCD, ΔABC is an equilateral triangle and AD = AB. What is the value of *x*, in degrees?

427.

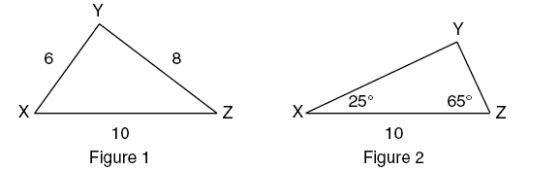

In which of the accompanying figures are segments XY and YZ perpendicular?

[A] both figure 1 and figure 2

[B] figure 1, only [C] figure 2 only

[D] neither figure 1 nor figure 2

428.

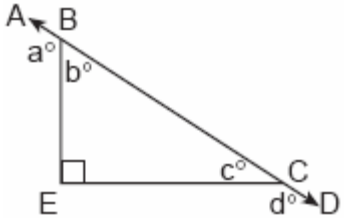

In the accompanying diagram, $\overline{ABCD}$ is a straight line, and angle E in triangle BEC is a right angle.

What does a° + d° equal?

[A] 135° [B] 270°

[C] 180° [D] 160°

429.

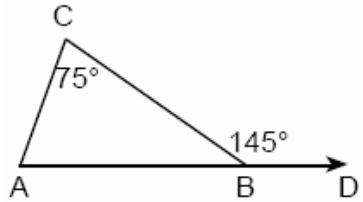

In the accompanying diagram of ΔABC, $\overline{AB}$ is extended to D, exterior angle CBD measures 145°, and $m\angle C = 75$.

What is $m\angle CAB$?

[A] 70 [B] 110 [C] 35 [D] 220

430.

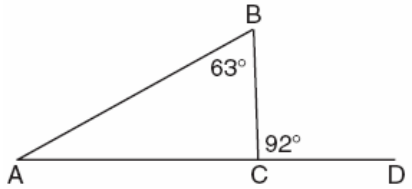

Triangle ABC, with side $\overline{AC}$ extended to D, is shown in the accompanying diagram. If $m\angle ABC = 63$ and $m\angle BCD = 92$, what is $m\angle BAC$?

431.

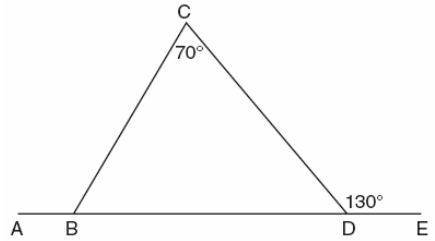

In the accompanying diagram of ΔBCD, $m\angle C = 70$, $m\angle CDE = 130$, and side $\overline{BD}$ is extended to A and to E. Find $m\angle CBA$.

CLASSIFY TRIANGLES

432. Which phrase does *not* describe a triangle?

[A] isosceles right [B] obtuse right

[C] acute scalene

[D] equilateral equiangular

433. In right triangle ABC, $m\angle C = 3y - 10$, $m\angle B = y + 40$, and $m\angle A = 90$. What type of right triangle is triangle ABC?

[A] scalene [B] isosceles

[C] obtuse [D] equilateral

ISOSCELES TRIANGLES

434. In isosceles triangle DOG, the measure of the vertex angle is three times the measure of one of the base angles. Which statement about ΔDOG is true?

[A] ΔDOG is an obtuse triangle.

[B] ΔDOG is a scalene triangle.

[C] ΔDOG is an acute triangle.

[D] ΔDOG is a right triangle.

435. Dylan says that all isosceles triangles are acute triangles. Mary Lou wants to prove that Dylan is *not* correct. Sketch an isosceles triangle that Mary Lou could use to show that Dylan's statement is not true. In your sketch, state the measure of *each* angle of the isosceles triangle.

436. Hersch says if a triangle is an obtuse triangle, then it cannot also be an isosceles triangle. Using a diagram, show that Hersch is incorrect, and indicate the measures of all the angles and sides to justify your answer.

437. Vertex angle A of isosceles triangle ABC measures 20° more than three times $m\angle B$. Find $m\angle C$.

438.

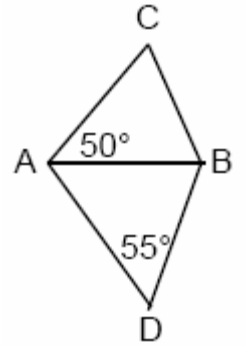

In the accompanying diagram, ΔABC and ΔABD are isosceles triangles with $m\angle CAB = 50$ and $m\angle BDA = 55$. If AB=AC and AB=BD, what is $m\angle CBD$?

439.

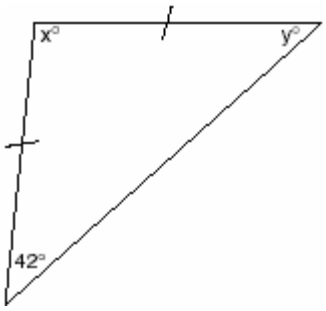

Tina wants to sew a piece of fabric into a scarf in the shape of an isosceles triangle, as shown in the accompanying diagram.

What are the values of x and y?

[A] $x = 96$ and $y = 42$

[B] $x = 69$ and $y = 69$

[C] $x = 42$ and $y = 96$

[D] $x = 90$ and $y = 48$

TRIANGLE INEQUALITIES

440. If the lengths of two sides of a triangle are 4 and 10, what could be the length of the third side?

[A] 6 [B] 14 [C] 16 [D] 8

441. If two sides of a triangle are 1 and 3, the third side may be

[A] 5 [B] 2 [C] 3 [D] 4

442. Which set can *not* represent the lengths of the sides of a triangle?

[A] {7,7,12} [B] {4,5,6}

[C] {8,8,8} [D] {5,5,11}

443. Which set could *not* represent the lengths of the sides of a triangle?

[A] {3,4,5} [B] {5,10,12}

[C] {7,9,11} [D] {2,5,9}

444.

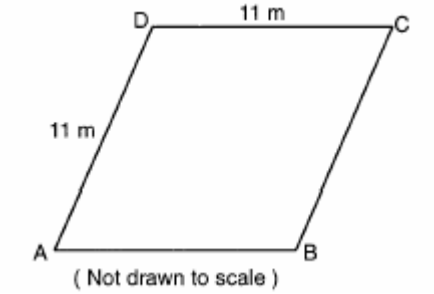

A plot of land is in the shape of rhombus ABCD as shown below.

Which can not be the length of diagonal AC?

[A] 11 m [B] 4 m

[C] 24 m [D] 18 m

445. The direct distance between city A and city B is 200 miles. The direct distance between city B and city C is 300 miles. Which could be the direct distance between city C and city A?

[A] 550 miles [B] 50 miles

[C] 350 miles [D] 650 miles

446. José wants to build a triangular pen for his pet rabbit. He has three lengths of boards already cut that measure 7 feet, 8 feet, and 16 feet. Explain why José cannot construct a pen in the shape of a triangle with sides of 7 feet, 8 feet, and 16 feet.

PERIMETER AND AREA OF TRIANGLES

447. What is the perimeter of an equilateral triangle whose height is $2\sqrt{3}$?

[A] $12\sqrt{3}$ [B] 6 [C] 12 [D] $6\sqrt{3}$

448. Sean knows the length of the base, b, and the area, A, of a triangular window in his bedroom. Which formula could he use to find the height, h, of this window?

[A] $h = \frac{A}{2b}$ [B] $h = \frac{2A}{b}$

[C] $h = 2A - b$ [D] $h = (2A)(b)$

449. If the midpoints of the sides of a triangle are connected, the area of the triangle formed is what part of the area of the original triangle?

[A] $\frac{1}{3}$ [B] $\frac{1}{4}$ [C] $\frac{1}{2}$ [D] $\frac{3}{8}$

450.

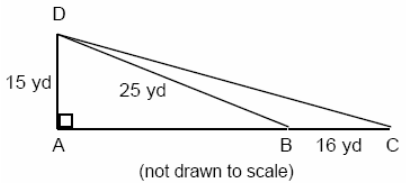

Mr. Gonzalez owns a triangular plot of land BCD with DB = 25 yards and BC = 16 yards. He wishes to purchase the adjacent plot of land in the shape of right triangle ABD, as shown in the accompanying diagram, with AD = 15 yards. If the purchase is made, what will be the total number of square yards in the area of his plot of land, ΔACD?

451.

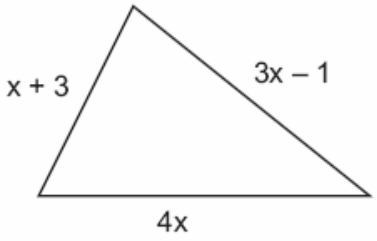

The plot of land illustrated in the accompanying diagram has a perimeter of 34 yards. Find the length, in yards, of *each* side of the figure. Could these measures actually represent the measures of the sides of a triangle? Explain your answer.

452.

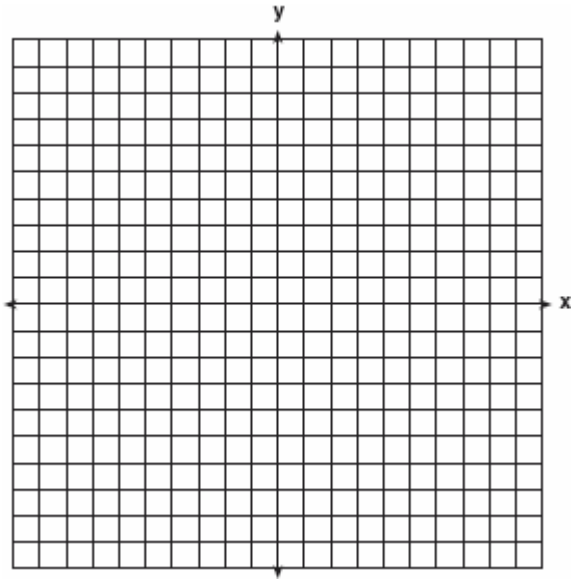

On the accompanying set of axes, graph and label the following lines:

$y = 5$

$x = -4$

$y = \frac{5}{4}x + 5$

Calculate the area, in square units, of the triangle formed by the three points of intersection.

453.

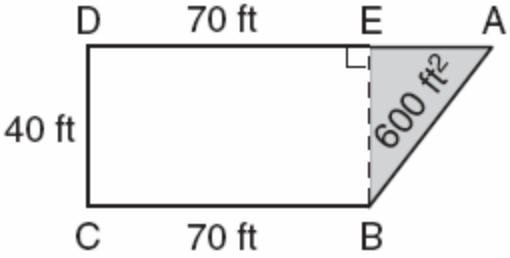

The plan of a parcel of land is represented by trapezoid ABCD in the accompanying diagram. If the area of ΔABE is 600 square feet, find the minimum number of feet of fence needed to completely enclose the entire parcel of land, ABCD.

454.

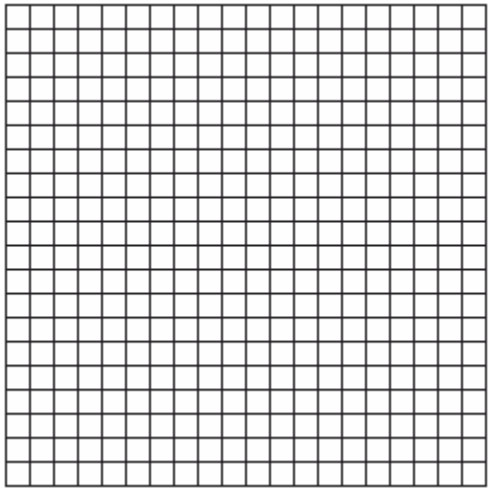

On the accompanying grid, draw and label quadrilateral ABCD with points A(1,2), B(6,1), C(7,6), and D(3,7). On the same set of axes, plot and label quadrilateral A'B'C'D', the reflection of quadrilateral ABCD in the y-axis. Determine the area, in square units, of quadrilateral A'B'C'D'.

PYTHAGORAS

455.

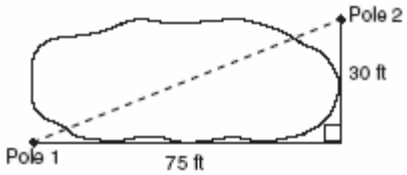

The NuFone Communications Company must run a telephone line between two poles at opposite ends of a lake, as shown in the accompanying diagram. The length and width of the lake are 75 feet and 30 feet, respectively.

What is the distance between the two poles, to the nearest foot?

[A] 45 [B] 105 [C] 69 [D] 81

456. A woman has a ladder that is 13 feet long. If she sets the base of the ladder on level ground 5 feet from the side of a house, how many feet above the ground will the top of the ladder be when it rests against the house?

[A] 9 [B] 11 [C] 8 [D] 12

457. If the length of the legs of a right triangle are 5 and 7, what is the length of the hypotenuse?

[A] $2\sqrt{3}$ [B] $2\sqrt{6}$

[C] $\sqrt{2}$ [D] $\sqrt{74}$

458. The set of integers {3,4,5} is a Pythagorean triple. Another such set is

[A] {6,8,12} [B] {6,12,13}

[C] {6,7,8} [D] {8,15,17}

459.

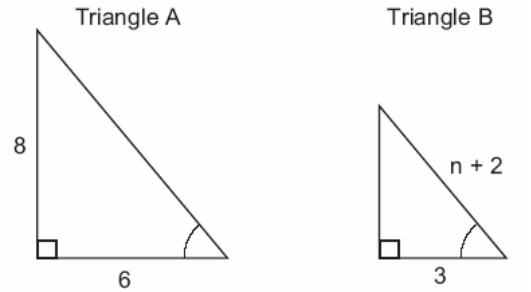

In the accompanying diagram, triangle A is similar to triangle B. Find the value of n.

460.

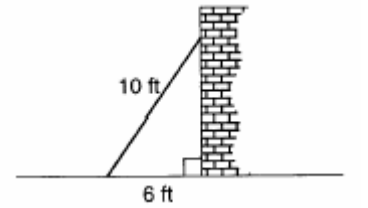

A wall is supported by a brace 10 feet long, as shown in the diagram below. If one end of the brace is placed 6 feet from the base of the wall, how many feet up the wall does the brace reach?

461. How many feet from the base of a house must a 39-foot ladder be placed so that the top of the ladder will reach a point on the house 36 feet from the ground?

462.

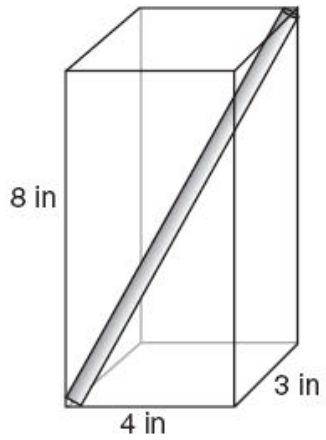

A straw is placed into a rectangular box that is 3 inches by 4 inches by 8 inches, as shown in the accompanying diagram. If the straw fits exactly into the box diagonally from the bottom left front corner to the top right back corner, how long is the straw, to the *nearest tenth of an inch*?

DISTANCE

463. The coordinates of point R are (-3,2) and the coordinates of point T are (4,1). What is the length of $\overline{RT}$?

[A] $\sqrt{10}$ [B] $5\sqrt{2}$

[C] $2\sqrt{2}$ [D] $4\sqrt{3}$

464.

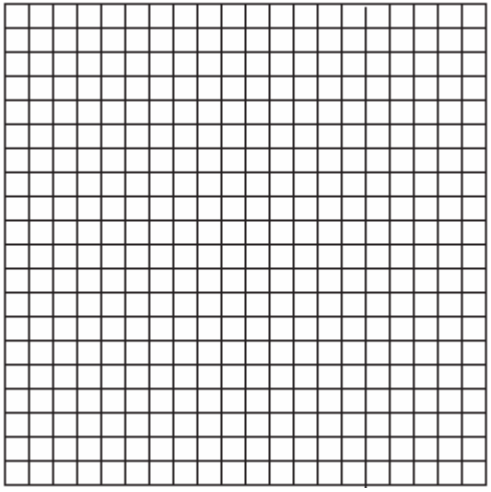

Determine the distance between point A(-1,-3) and point B(5,5). Write an equation of the perpendicular bisector of $\overline{AB}$. [The use of the accompanying grid is optional.]

465.

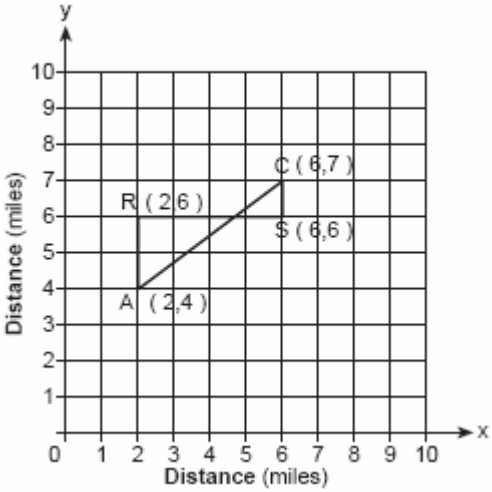

Jerry and Jean Jogger start at the same time from point A shown on the accompanying set of axes. Jerry jogs at a rate of 5 miles per hour traveling from point A to point R to point S and then to point C. Jean jogs directly from point A to point C on $\overline{AC}$ at the rate of 3 miles per hour. Which jogger reaches point C first? Explain or show your reasoning.

466.

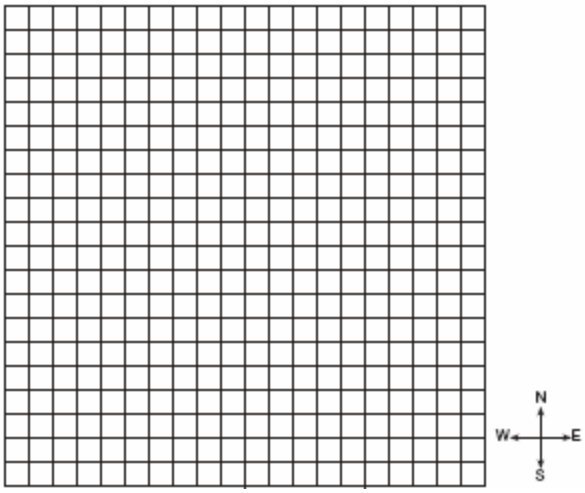

To get from his high school to his home, Jamal travels 5.0 miles east and then 4.0 miles north. When Sheila goes to her home from the same high school, she travels 8.0 miles east and 2.0 miles south. What is the measure of the shortest distance, to the nearest tenth of a mile, between Jamal's home and Sheila's home? [The use of the accompanying grid is optional.]

467. Katrina hikes 5 miles north, 7 miles east, and then 3 miles north again. To the *nearest tenth of a mile*, how far, in a straight line, is Katrina from her starting point?

TRIGONOMETRY

468.

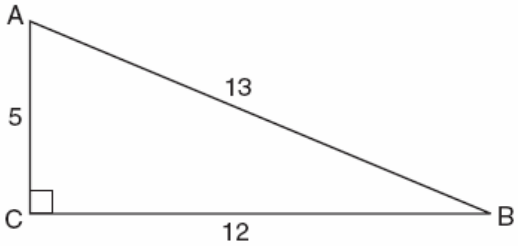

Which ratio represents cos A in the accompanying diagram of ΔABC?

[A] $\frac{12}{13}$ [B] $\frac{12}{5}$ [C] $\frac{5}{13}$ [D] $\frac{13}{5}$

469.

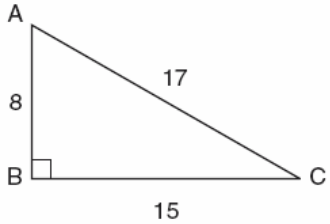

In the accompanying diagram of right triangle ABC, AB = 8, BC = 15, AC = 17, and m $\angle$ABC = 90.

What is tan $\angle$C?

[A] $\frac{8}{17}$ [B] $\frac{17}{15}$ [C] $\frac{8}{15}$ [D] $\frac{15}{17}$

470. The angle of elevation from a point 25 feet from the base of a tree on level ground to the top of the tree is 30°. Which equation can be used to find the height of the tree?

[A] $\cos 30° = \frac{x}{25}$ [B] $\sin 30° = \frac{x}{25}$

[C] $\tan 30° = \frac{x}{25}$ [D] $30^2 + 25^2 = x^2$

471.

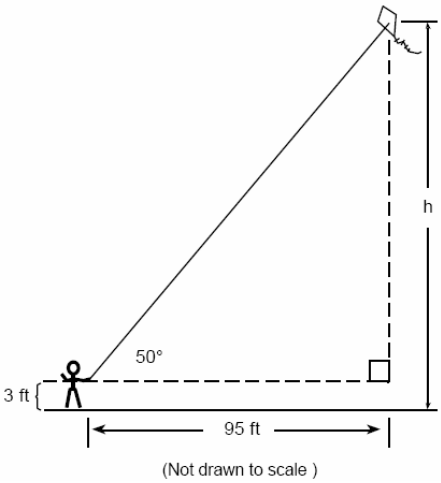

Joe is holding his kite string 3 feet above the ground, as shown in the accompanying diagram. The distance between his hand and a point directly under the kite is 95 feet. If the angle of elevation to the kite is 50°, find the height, *h*, of his kite, to the *nearest foot*.

472.

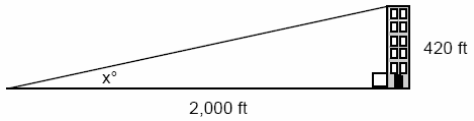

A person standing on level ground is 2,000 feet away from the foot of a 420-foot-tall building, as shown in the accompanying diagram. To the *nearest degree*, what is the value of x?

473.

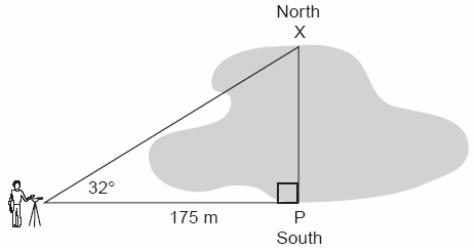

A surveyor needs to determine the distance across the pond shown in the accompanying diagram. She determines that the distance from her position to point P on the south shore of the pond is 175 meters and the angle from her position to point X on the north shore is 32°. Determine the distance, PX, across the pond, rounded to the *nearest meter*.

474. A 10-foot ladder is to be placed against the side of a building. The base of the ladder must be placed at an angle of 72° with the level ground for a secure footing. Find, to the *nearest inch*, how far the base of the ladder should be from the side of the building and how far up the side of the building the ladder will reach.

475.

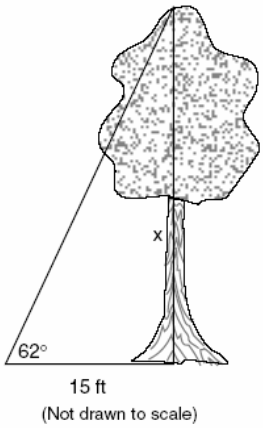

Find, to the *nearest tenth of a foot*, the height of the tree represented in the accompanying diagram.

476.

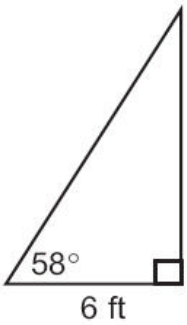

In the accompanying diagram, a ladder leaning against a building makes an angle of 58° with level ground. If the distance from the foot of the ladder to the building is 6 feet, find, to the *nearest foot*, how far up the building the ladder will reach.

477. Draw and label a diagram of the path of an airplane climbing at an angle of 11° with the ground. Find, to the *nearest foot*, the ground distance the airplane has traveled when it has attained an altitude of 400 feet.

478. A ship on the ocean surface detects a sunken ship on the ocean floor at an angle of depression of 50°. The distance between the ship on the surface and the sunken ship on the ocean floor is 200 meters. If the ocean floor is level in this area, how far above the ocean floor, to the *nearest meter*, is the ship on the surface?

479.

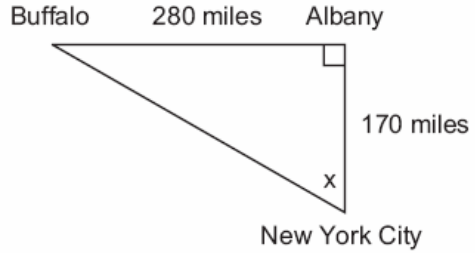

As seen in the accompanying diagram, a person can travel from New York City to Buffalo by going north 170 miles to Albany and then west 280 miles to Buffalo.

a If an engineer wants to design a highway to connect New York City directly to Buffalo, at what angle, x, would she need to build the highway? Find the angle to the *nearest degree*.
b To the *nearest mile*, how many miles would be saved by traveling directly from New York City to Buffalo rather than by traveling first to Albany and then to Buffalo?

480.

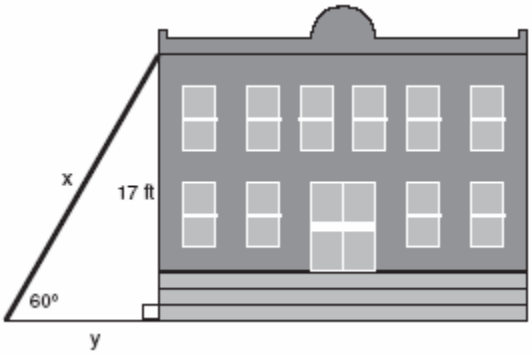

In the accompanying diagram, x represents the length of a ladder that is leaning against a wall of a building, and y represents the distance from the foot of the ladder to the base of the wall. The ladder makes a 60° angle with the ground and reaches a point on the wall 17 feet above the ground. Find the number of feet in x and y.

481.

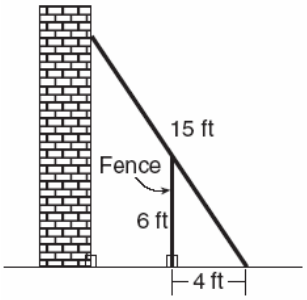

In the accompanying diagram, the base of a 15-foot ladder rests on the ground 4 feet from a 6-foot fence.

a. If the ladder touches the top of the fence and the side of a building, what angle, to the *nearest degree*, does the ladder make with the ground?
b. Using the angle found in part a, determine how far the top of the ladder reaches up the side of the building, to the *nearest foot*.

482.

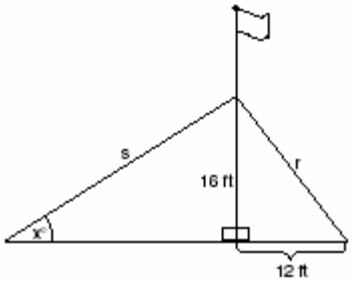

The accompanying diagram shows a flagpole that stands on level ground. Two cables, *r* and *s*, are attached to the pole at a point 16 feet above the ground. The combined length of the two cables is 50 feet. If cable *r* is attached to the ground 12 feet from the base of the pole, what is the measure of the angle, *x*, to the *nearest degree*, that cable *s* makes with the ground?

OTHER POLYGONS

INTERIOR AND EXTERIOR ANGLES

483. What is the sum, in degrees, of the measures of the interior angles of a stop sign, which is in the shape of an octagon?

[A] 1,080 [B] 360

[C] 1,880 [D] 1,440

484. The sum of the measures of the interior angles of an octagon is

[A] 1,080° [B] 360°

[C] 540° [D] 180°

485. What is the sum, in degrees, of the measures of the interior angles of a pentagon?

[A] 360 [B] 180 [C] 900 [D] 540

486.

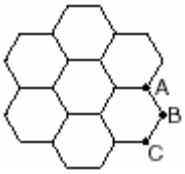

The accompanying figure represents a section of bathroom floor tiles shaped like regular hexagons.

What is the measure of angle ABC?

[A] 90° [B] 150°

[C] 120° [D] 60°

487. What is the measure, in degrees, of each exterior angle of a regular hexagon?

[A] 135 [B] 60 [C] 45 [D] 120

488. Melissa is walking around the outside of a building that is in the shape of a regular polygon. She determines that the measure of one exterior angle of the building is 60°. How many sides does the building have?

[A] 9 [B] 6 [C] 12 [D] 3

CLASSIFY

489. Which statement about quadrilaterals is true?

[A] All quadrilaterals have four sides.

[B] All quadrilaterals are parallelograms.

[C] All quadrilaterals have equal sides.

[D] All quadrilaterals have four right angles.

490. Which statement is not always true about a parallelogram?

[A] The opposite sides are parallel.

[B] The opposite angles are congruent.

[C] The opposite sides are congruent.

[D] The diagonals are congruent.

491. Al says, "If ABCD is a parallelogram, then ABCD is a rectangle." Sketch a quadrilateral ABCD that shows that Al's statement is not always true. Your sketch must show the length of each side and the measure of each angle for the quadrilateral you draw.

492.

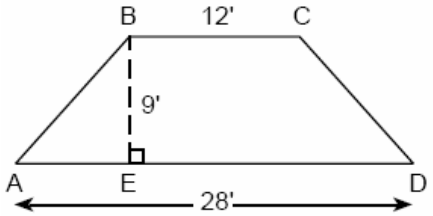

The cross section of an attic is in the shape of an isosceles trapezoid, as shown in the accompanying figure. If the height of the attic is 9 feet, BC = 12 feet, and AD = 28 feet, find the length of $\overline{AB}$ to the *nearest foot*.

PROPERTIES OF PARALLELOGRAMS

493.

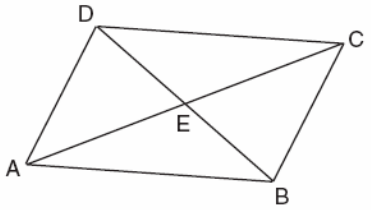

In the accompanying diagram of parallelogram ABCD, diagonals $\overline{AC}$ and $\overline{DB}$ intersect at E, AE = 3x - 4, and EC = x + 12.

What is the value of x?

[A] 40 [B] 8 [C] 16 [D] 20

494.

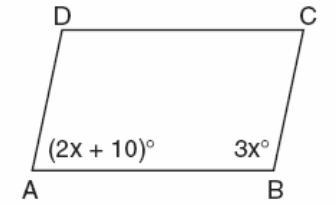

In the accompanying diagram of parallelogram ABCD, $m\angle A = (2x+10)$ and $m\angle B = 3x$. Find the number of degrees in $m\angle B$.

495. Which quadrilateral must have diagonals that are congruent and perpendicular?

[A] rhombus [B] trapezoid

[C] parallelogram [D] square

496.

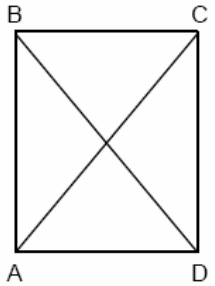

In the accompanying diagram of rectangle ABCD, $m\angle BAC = 3x+4$ and $m\angle ACD = x+28$.

What is $m\angle CAD$?

[A] 37 [B] 50 [C] 12 [D] 40

497. In rectangle ABCD, AC = $3x$+15 and BD = $4x$-5. Find the length of $\overline{AC}$.

498. Ashanti is surveying for a new parking lot shaped like a parallelogram. She knows that three of the vertices of parallelogram ABCD are A(0,0), B(5,2), and C(6,5). Find the coordinates of point D and sketch parallelogram ABCD on the accompanying set of axes. Justify mathematically that the figure you have drawn is a parallelogram.

PERIMETER & AREA OF SQUARES, RECTANGLES, OTHER POLYGONS

499. The Pentagon building in Washington, D.C., is shaped like a regular pentagon. If the length of one side of the Pentagon is represented by n + 2, its perimeter would be represented by

[A] 5n + 10 [B] 5n + 2

[C] 10n [D] n + 10

500. If the area of a square garden is 48 square feet, what is the length, in feet, of one side of the garden?

[A] $4\sqrt{3}$ [B] $4\sqrt{6}$

[C] $12\sqrt{2}$ [D] $16\sqrt{3}$

501. What is the area of a square whose perimeter is represented by 12x?

[A] $144x^2$ [B] $6x\sqrt{2}$

[C] $12x^2$ [D] $9x^2$

502. The length of a side of a square window in Jessica's bedroom is represented by $2x-1$. Which expression represents the area of the window?

[A] $2x^2+1$ [B] $4x^2+4x-1$

[C] $4x^2-4x+1$ [D] $4x^2+1$

503. A farmer has a rectangular field that measures 100 feet by 150 feet. He plans to increase the area of the field by 20%. He will do this by increasing the length and width by the same amount, x. Which equation represents the area of the new field?

[A] (100 + 2x)(150 + x) = 18,000

[B] 2(100 + x) + 2(150 + x) = 15,000

[C] (100 + x)(150 + x) = 15,000

[D] (100 + x)(150 + x) = 18,000

504.

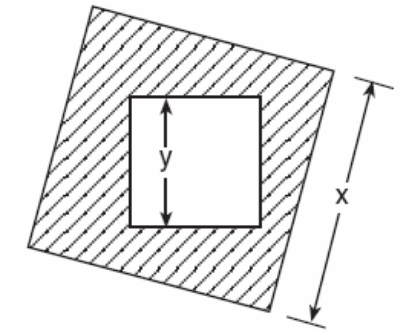

The accompanying diagram shows a square with side y inside a square with side x.

Which expression represents the area of the shaded region?

[A] $y^2 - x^2$ [B] $x^2 - y^2$

[C] x^2 [D] y^2

505.

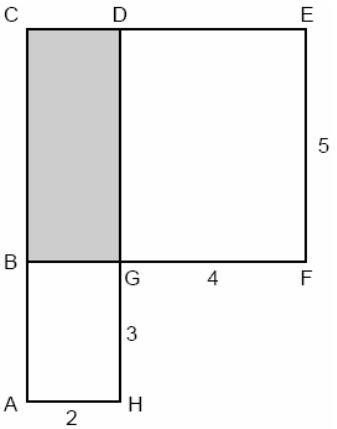

In the accompanying figure, ACDH and BCEF are rectangles, AH=2, GH=3, GF=4, and FE=5.

What is the area of BCDG?

[A] 10 [B] 6 [C] 8 [D] 20

506. An engineer measured the dimensions for a rectangular site by using a wooden pole of unknown length x. The length of the rectangular site is 2 pole measures increased by 3 feet, while the width is 1 pole measure decreased by 4 feet. Write an algebraic representation, in terms of x, for the perimeter of the site.

507. Jack is building a rectangular dog pen that he wishes to enclose. The width of the pen is 2 yards less than the length. If the area of the dog pen is 15 square yards, how many yards of fencing would he need to completely enclose the pen?

508. The area of the rectangular playground enclosure at South School is 500 square meters. The length of the playground is 5 meters longer than the width. Find the dimensions of the playground, in meters. [*Only an algebraic solution will be accepted.*]

509. Javon's homework is to determine the dimensions of his rectangular backyard. He knows that the length is 10 feet more than the width, and the total area is 144 square feet. Write an equation that Javon could use to solve this problem. Then find the dimensions, in feet, of his backyard.

510. A rectangular park is three blocks longer than it is wide. The area of the park is 40 square blocks. If w represents the width, write an equation in terms of w for the area of the park. Find the length and the width of the park.

511.

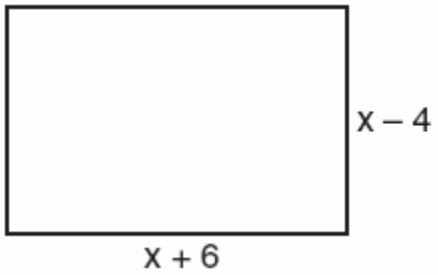

Express both the perimeter and the area of the rectangle shown in the accompanying diagram as polynomials in simplest form.

512. Mr. Santana wants to carpet exactly half of his rectangular living room. He knows that the perimeter of the room is 96 feet and that the length of the room is 6 feet longer than the width. How many square feet of carpeting does Mr. Santana need?

513. Kerry is planning a rectangular garden that has dimensions of 4 feet by 6 feet. Kerry wants one-half of the garden to have roses, and she says that the rose plot will have dimensions of 2 feet by 3 feet. Is she correct? Explain.

514.

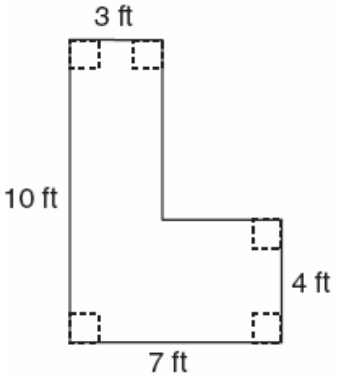

Keesha wants to tile the floor shown in the accompanying diagram. If each tile measures 1 foot by 1 foot and costs $2.99, what will be the total cost, including an 8% sales tax, for tiling the floor?

515.

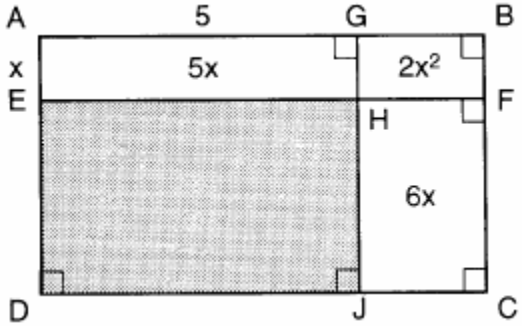

In the figure below, the large rectangle, ABCD, is divided into four smaller rectangles. The area of rectangle $AEHG = 5x$, the area of rectangle $GHFB = 2x^2$, the area of rectangle $HJCF = 6x$, segment AG = 5, and segment AE = x.

a Find the area of the shaded region.
b Write an expression for the area of the rectangle ABCD in terms of x.

516.

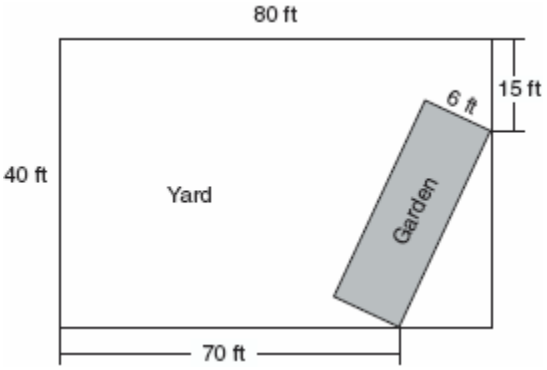

A rectangular garden is going to be planted in a person's rectangular backyard, as shown in the accompanying diagram. Some dimensions of the backyard and the width of the garden are given. Find the area of the garden to the *nearest square foot*.

517. Mr. James wanted to plant a garden that would be in the shape of a rectangle. He was given 80 feet of fencing to enclose his garden. He wants the length to be 10 feet more than twice the width. What are the dimensions, in feet, for a rectangular garden that will use exactly 80 feet of fencing?

SIMILAR FIGURES

518. A triangle has sides whose lengths are 5, 12, and 13. A similar triangle could have sides with lengths of

[A] 10, 24, and 26 [B] 6, 8, and 10

[C] 7, 24, and 25 [D] 3, 4, and 15

519.

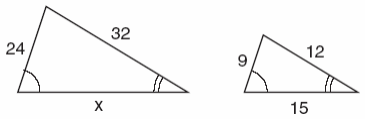

The accompanying diagram shows two similar triangles.

Which proportion could be used to solve for x?

[A] $\frac{24}{9} = \frac{15}{x}$ [B] $\frac{32}{12} = \frac{15}{x}$

[C] $\frac{x}{24} = \frac{9}{15}$ [D] $\frac{32}{x} = \frac{12}{15}$

520.

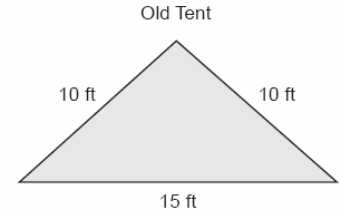

The Rivera family bought a new tent for camping. Their old tent had equal sides of 10 feet and a floor width of 15 feet, as shown in the accompanying diagram.

If the new tent is similar in shape to the old tent and has equal sides of 16 feet, how wide is the floor of the new tent?

521.

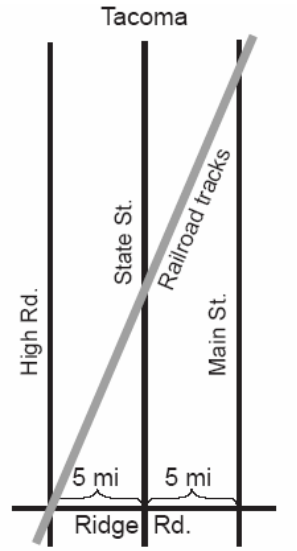

The accompanying diagram shows a section of the city of Tacoma. High Road, State Street, and Main Street are parallel and 5 miles apart. Ridge Road is perpendicular to the three parallel streets. The distance between the intersection of Ridge Road and State Street and where the railroad tracks cross State Street is 12 miles. What is the distance between the intersection of Ridge Road and Main Street and where the railroad tracks cross Main Street?

522. Fran's favorite photograph has a length of 6 inches and a width of 4 inches. She wants to have it made into a poster with dimensions that are similar to those of the photograph. She determined that the poster should have a length of 24 inches. How many inches wide will the poster be?

PERIMETER & AREA OF SIMILAR FIGURES

523. The perimeter of $\Delta A'B'C'$, the image of ΔABC, is twice as large as the perimeter of ΔABC. What type of transformation has taken place?

[A] translation [B] reflection

[C] dilation [D] rotation

524. Delroy's sailboat has two sails that are similar triangles. The larger sail has sides of 10 feet, 24 feet, and 26 feet. If the shortest side of the smaller sail measures 6 feet, what is the perimeter of the *smaller* sail?

[A] 60 ft [B] 36 ft

[C] 15 ft [D] 100 ft

525. Two triangles are similar. The lengths of the sides of the smaller triangle are 3, 5, and 6, and the length of the longest side of the larger triangle is 18. What is the perimeter of the larger triangle?

[A] 42 [B] 18 [C] 24 [D] 14

526. The perimeter of an equilateral triangle varies directly as the length of a side. When the length of a side is doubled, the perimeter of the triangle is

[A] halved [B] multiplied by 3

[C] doubled [D] divided by 3

527. On a scale drawing of a new school playground, a triangular area has sides with lengths of 8 centimeters, 15 centimeters, and 17 centimeters. If the triangular area located on the playground has a perimeter of 120 meters, what is the length of its longest side?

[A] 24 m [B] 40 m

[C] 45 m [D] 51 m

528. The ratio of the corresponding sides of two similar squares is 1 to 3. What is the ratio of the area of the smaller square to the area of the larger square ?

[A] 1:3 [B] 1:6 [C] $1:\sqrt{3}$ [D] 1:9

529. The lengths of the sides of two similar rectangular billboards are in the ratio 5:4. If 250 square feet of material is needed to cover the larger billboard, how much material, in square feet, is needed to cover the smaller billboard?

530.

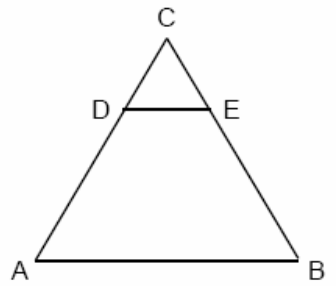

In the accompanying diagram of equilateral triangle ABC, DE = 5 and $\overline{DE} \parallel \overline{AB}$.

If AB is three times as long as DE, what is the perimeter of quadrilateral ABED?

[A] 30 [B] 20 [C] 35 [D] 40

531. If the circumference of a circle is doubled, the diameter of the circle

[A] is multiplied by 4

[B] increases by 2 [C] remains the same

[D] is doubled

532. If the length of a rectangular prism is doubled, its width is tripled, and its height remains the same, what is the volume of the new rectangular prism?

[A] triple the original volume

[B] double the original volume

[C] nine times the original volume

[D] six times the original volume

CIRCLES

GRAPHS

533. What is the greatest possible number of points of intersection of a triangle and a circle?

[A] 6 [B] 2 [C] 4 [D] 3

534. In the coordinate plane, the points (2,2) and (2,12) are the endpoints of a diameter of a circle. What is the length of the radius of the circle?

[A] 6 [B] 10 [C] 7 [D] 5

535.

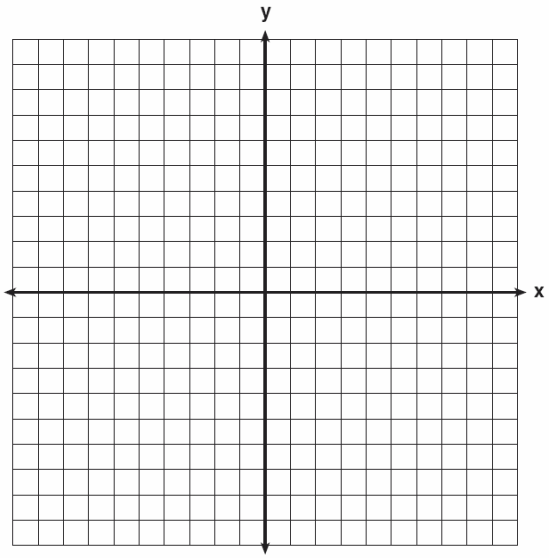

a On the set of axes provided below, sketch a circle with a radius of 3 and center at (2,1) and also sketch the graph of the line 2x + y = 8.

b What is the total number of points of intersection of the two graphs?

536.

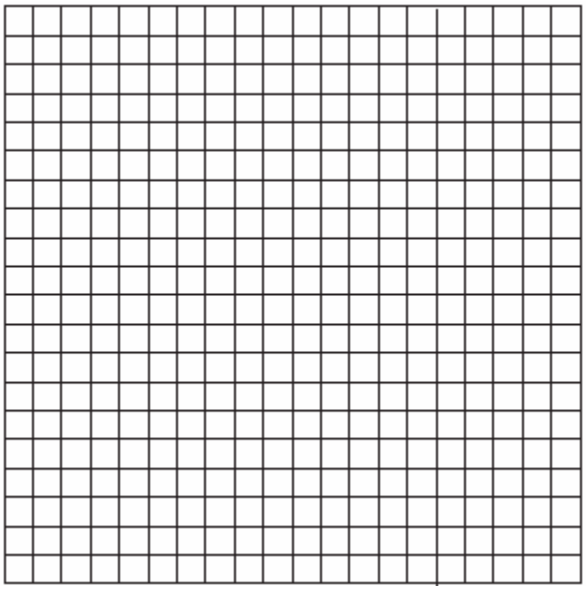

On the accompanying grid, graph a circle whose center is at (0,0) and whose radius is 5. Determine if the point (5,-2) lies on the circle.

EQUATIONS

537. Which equation represents a circle whose center is (3,-2)?

[A] $(x+2)^2+(y-3)^2=4$

[B] $(x-3)^2+(y+2)^2=4$

[C] $(x+3)^2+(y-2)^2=4$

[D] $(x-2)^2+(y+3)^2=4$

538. Which equation represents the locus of points 4 units from the origin?

[A] $x^2+y^2=4$ [B] $x+y=16$

[C] $x=4$ [D] $x^2+y^2=16$

539. What is the total number of points of intersection in the graphs of the equations $x^2+y^2=16$ and y = 4?

[A] 0 [B] 3 [C] 2 [D] 1

540. John uses the equation $x^2+y^2=9$ to represent the shape of a garden on graph paper.

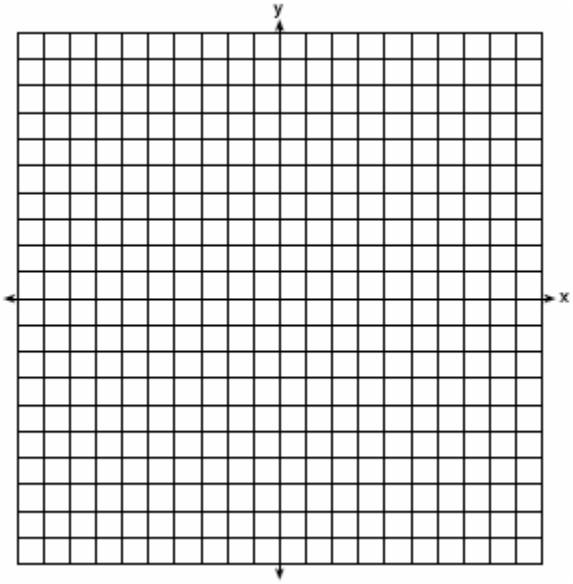

a Graph $x^2+y^2=9$ on the accompanying grid.

b What is the area of the garden to the *nearest square unit*?

541.

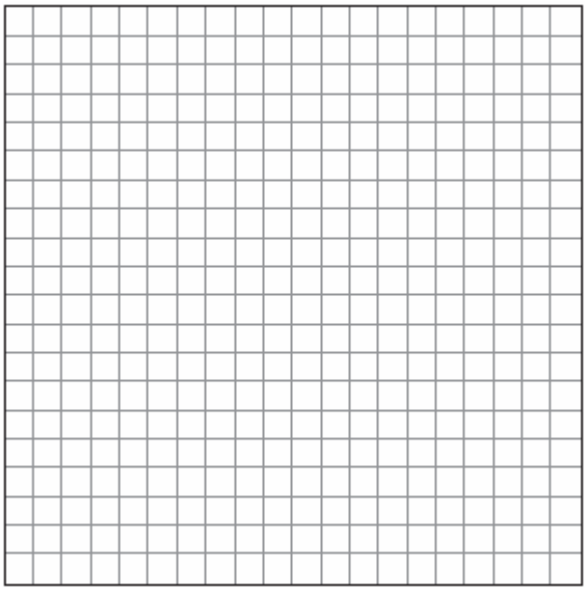

Solve the following system of equations algebraically or graphically:

$x^2+y^2=25$

$3y-4x=0$

[The use of the accompanying grid is optional.]

PIE CHARTS

542.

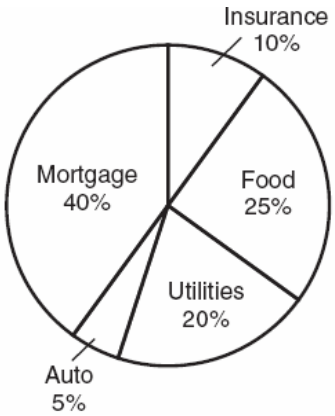

The accompanying circle graph shows how the Marino family spends its income each month.

What is the measure, in degrees, of the central angle that represents the percentage of income spent on food?

[A] 90 [B] 25 [C] 360 [D] 50

543.

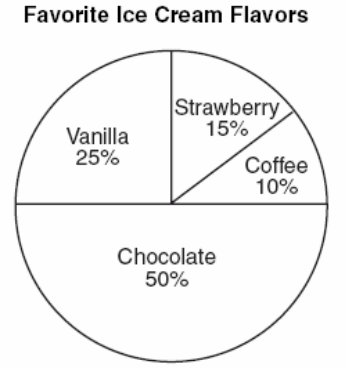

Mr. Smith's class voted on their favorite ice cream flavors, and the results are shown in the accompanying diagram. If there are 20 students in Mr. Smith's class, how many students chose coffee ice cream as their favorite flavor?

544.

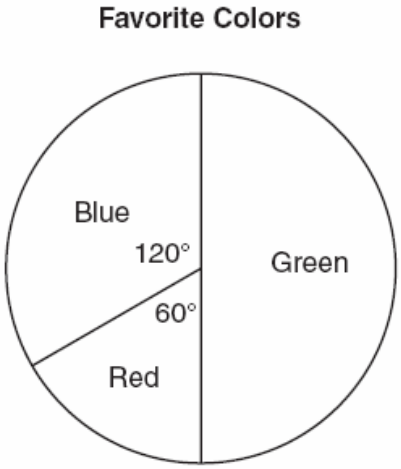

The accompanying circle graph shows the favorite colors of the 300 students in the ninth grade. How many students chose red as their favorite color?

545.

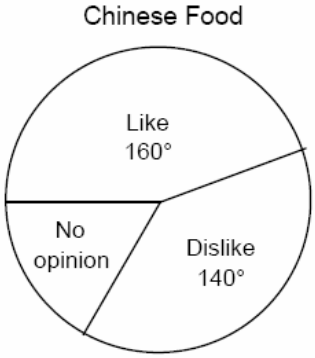

In a recent poll, 600 people were asked whether they liked Chinese food. A circle graph was constructed to show the results. The central angles for two of the three sectors are shown in the accompanying diagram How many people had no opinion?

546.

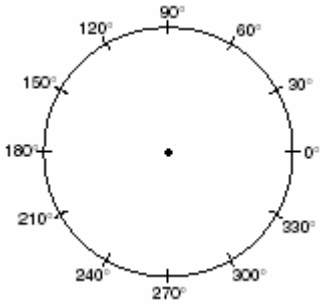

In a class of 24 students, 10 have brown hair, 8 have black hair, 4 have blond hair, and 2 have red hair. On the accompanying diagram, construct a circle graph to show the students' hair color.

CIRCUMFERENCE

547. What is the approximate circumference of a circle with radius 3?

[A] 28.27 [B] 9.42

[C] 18.85 [D] 7.07

548. What is the diameter of a circle whose circumference is 5?

[A] $\frac{2.5}{p^2}$ [B] $\frac{2.5}{p}$ [C] $\frac{5}{p}$ [D] $\frac{5}{p^2}$

549. A wheel has a radius of 5 feet. What is the minimum number of *complete* revolutions that the wheel must make to roll at least 1,000 feet?

550. To measure the length of a hiking trail, a worker uses a device with a 2-foot-diameter wheel that counts the number of revolutions the wheel makes. If the device reads 1,100.5 revolutions at the end of the trail, how many miles long is the trail, to the *nearest tenth of a mile*?

AREA

551. If the circumference of a circle is $10p$ inches, what is the area, in square inches, of the circle?

[A] $10p$ [B] $25p$

[C] $50p$ [D] $100p$

552.

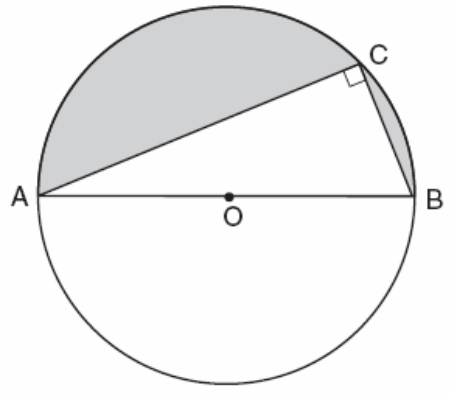

In the accompanying diagram, right triangle ABC is inscribed in circle O, diameter AB = 26, and CB = 10. Find, to the *nearest square unit*, the area of the shaded region.

553.

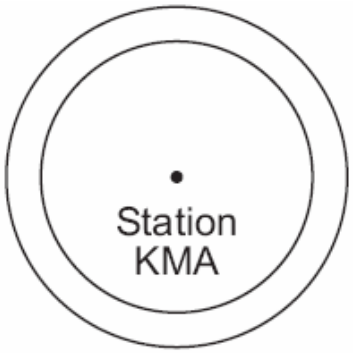

As shown in the accompanying diagram, radio station KMA is increasing its radio listening radius from 40 miles to 50 miles. How many additional square miles of listening area, to the *nearest tenth*, will the radio station gain?

554.

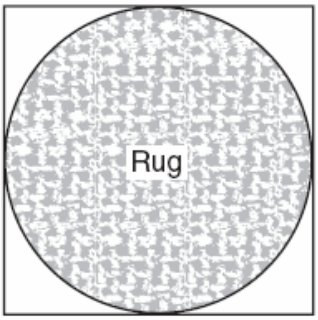

Virginia has a circular rug on her square living room floor, as represented in the accompanying diagram. If her entire living room floor measures 100 square feet, what is the area of the part of the floor covered by the rug?

555.

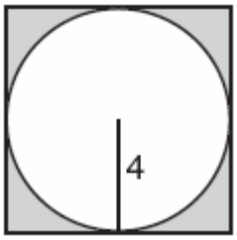

In the accompanying diagram, a circle with radius 4 is inscribed in a square.

What is the area of the shaded region?

[A] $16-8\boldsymbol{p}$ [B] $64-16\boldsymbol{p}$

[C] $16-16\boldsymbol{p}$ [D] $64\boldsymbol{p}-8\boldsymbol{p}$

556.

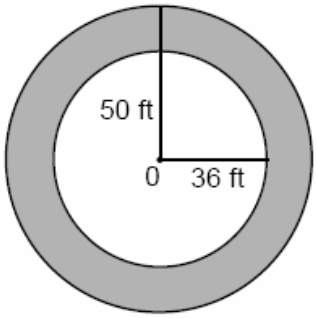

If asphalt pavement costs \$0.78 per square foot, determine, to the *nearest cent*, the cost of paving the shaded circular road with center O , an outside radius of 50 feet, and an inner radius of 36 feet, as shown in the accompanying diagram.

557.

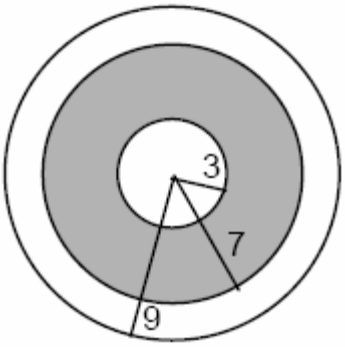

A target shown in the accompanying diagram consists of three circles with the same center. The radii of the circles have lengths of 3 inches, 7 inches, and 9 inches.

a What is the area of the shaded region to the *nearest tenth of a square inch*?

b To the *nearest percent*, what percent of the target is shaded?

SOLIDS

CLASSIFY

558. Which piece of paper can be folded into a pyramid?

[A]

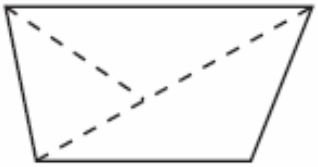

[B]

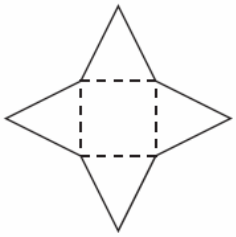

[C]

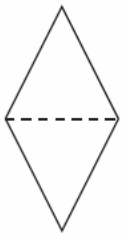

[D]

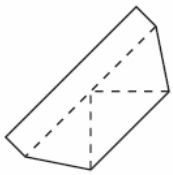

559.

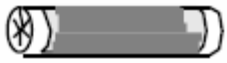

A roll of candy is shown in the accompanying diagram.

The shape of the candy is best described as a

[A] cylinder [B] pyramid

[C] cone [D] rectangular solid

560.

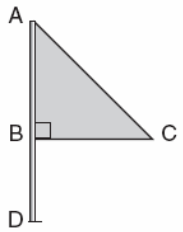

Triangle ABC represents a metal flag on pole AD, as shown in the accompanying diagram. On a windy day the triangle spins around the pole so fast that it looks like a three-dimensional shape.

Which shape would the spinning flag create?

[A] sphere [B] pyramid

[C] cone [D] right circular cylinder

VOLUME

561. A box in the shape of a cube has a volume of 64 cubic inches. What is the length of a side of the box?

[A] 16 *in* [B] 4 *in*

[C] 8 *in* [D] $21.\overline{3}$ *in*

562. Which diagram represents the figure with the greatest volume?

[A]

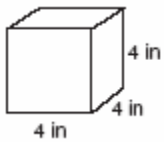

[B]

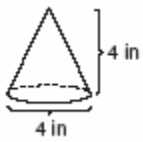

[C]

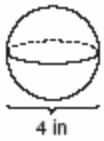

[D]

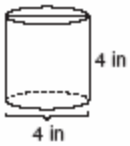

563. The volume of a cube is 64 cubic inches. Its total surface area, in square inches, is

[A] 576 [B] 96 [C] 48 [D] 16

564.

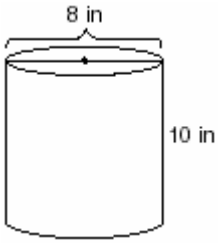

A storage container in the shape of a right circular cylinder is shown in the accompanying diagram.

What is the volume of this container, to the *nearest hundredth*?

[A] 502.65 in^3 [B] 251.33 in^3

[C] 125.66 in^3 [D] 56.55 in^3

565. A cardboard box has length x - 2, width x + 1, and height 2x.
a Write an expression, in terms of x, to represent the volume of the box.
b If x = 8 centimeters, what is the number of cubic centimeters in the volume of the box?

566.

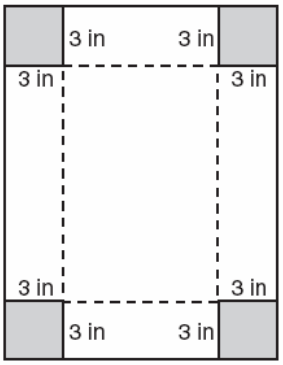

Deborah built a box by cutting 3-inch squares from the corners of a rectangular sheet of cardboard, as shown in the accompanying diagram, and then folding the sides up. The volume of the box is 150 cubic inches, and the longer side of the box is 5 inches more than the shorter side. Find the number of inches in the shorter side of the *original* sheet of cardboard.

567. The volume of a rectangular pool is 1,080 cubic meters. Its length, width, and depth are in the ratio 10:4:1. Find the number of meters in each of the three dimensions of the pool.

568. A fish tank with a rectangular base has a volume of 3,360 cubic inches. The length and width of the tank are 14 inches and 12 inches, respectively. Find the height, in inches, of the tank.

569. The dimensions of a brick, in inches, are 2 by 4 by 8. How many such bricks are needed to have a total volume of exactly 1 cubic foot?

570. Tina's preschool has a set of cardboard building blocks, each of which measures 9 inches by 9 inches by 4 inches. How many of these blocks will Tina need to build a wall 4 inches thick, 3 feet high, and 12 feet long?

571. Tamika has a hard rubber ball whose circumference measures 13 inches. She wants to box it for a gift but can only find cube-shaped boxes of sides 3 inches, 4 inches, 5 inches, or 6 inches. What is the *smallest* box that the ball will fit into with the top on?

572.

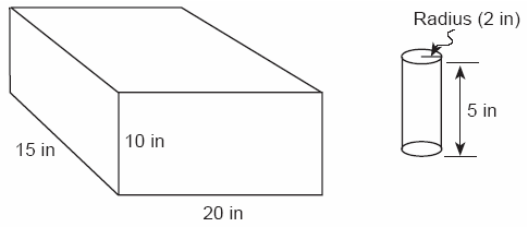

In the accompanying diagram, a rectangular container with the dimensions 10 inches by 15 inches by 20 inches is to be filled with water, using a cylindrical cup whose radius is 2 inches and whose height is 5 inches. What is the maximum number of full cups of water that can be placed into the container without the water overflowing the container?

573.

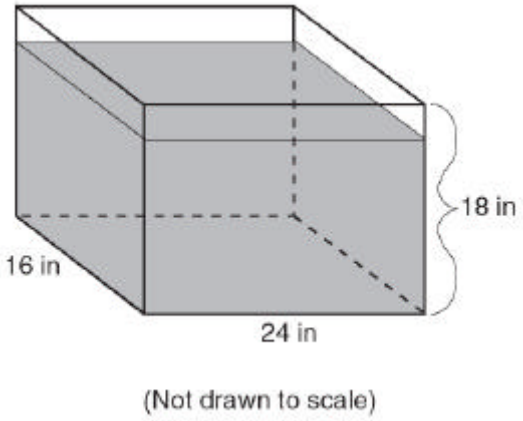

As shown in the accompanying diagram, the length, width, and height of Richard's fish tank are 24 inches, 16 inches, and 18 inches, respectively. Richard is filling his fish tank with water from a hose at the rate of 500 cubic inches per minute. How long will it take, to the *nearest minute*, to fill the tank to a depth of 15 inches?

TRANSFORMATIONS

TRANSLATIONS

574. The image of point (3,-5) under the translation that shifts (x,y) to (x-1,y-3) is

[A] (2,-8) [B] (-4,8)

[C] (-3,15) [D] (2,8)

575.

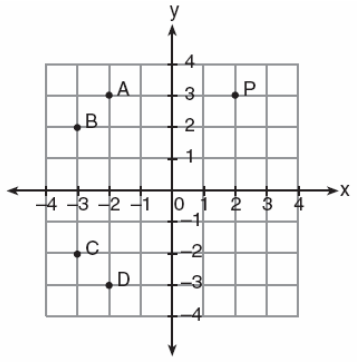

In the accompanying graph, if point P has coordinates (a,b), which point has coordinates (-b,a)?

[A] B [B] A [C] C [D] D

576.

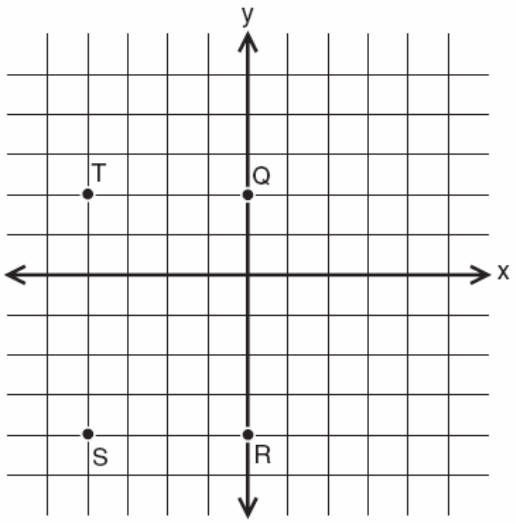

If x = -2 and y = -1, which point on the accompanying set of axes represents the translation $(x, y) \rightarrow (x+2, y-3)$?

[A] R [B] S [C] T [D] Q

577. What is the image of point (2,5) under the translation that shifts (x,y) to (x + 3, y - 2)?

[A] (0,3) [B] (5,8)

[C] (0,8) [D] (5,3)

578. What is the image of (x,y) after a translation of 3 units right and 7 units down?

[A] (x + 3,y + 7) [B] (x - 3,y + 7)

[C] (x + 3,y - 7) [D] (x - 3,y - 7)

579. A translation moves P(3,5) to P'(6,1). What are the coordinates of the image of point (-3,-5) under the same translation?

[A] (-6,-9) [B] (0,-9)

[C] (-5,-3) [D] (-6,-1)

580. What are the coordinates of P', the image of P (-4, 0) under the translation (x - 3, y + 6)?

[A] (-7,6) [B] (7,-6)

[C] (1,6) [D] (2,-3)

DILATIONS

581. Triangle A'B'C' is the image of Δ ABC under a dilation such that A'B' = 3AB. Triangles ABC and A'B'C' are

[A] similar but not congruent

[B] congruent but not similar

[C] neither congruent nor similar

[D] both congruent and similar

582.

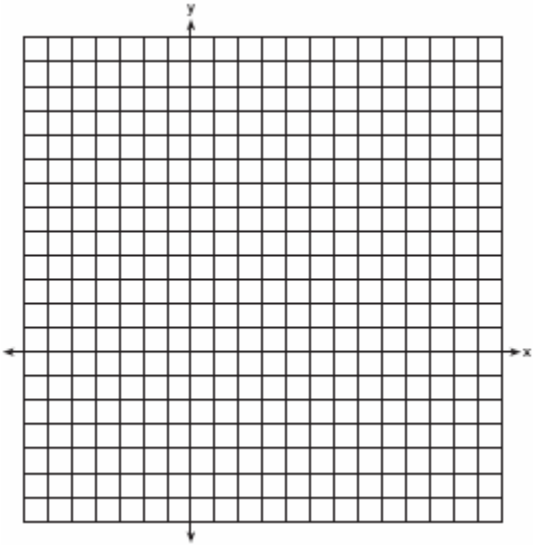

On the accompanying set of axes, graph ΔABC with coordinates A(-1,2), B(0,6), and C(5,4). Then graph $\Delta A'B'C'$, the image of ΔABC after a dilation of 2.

583.

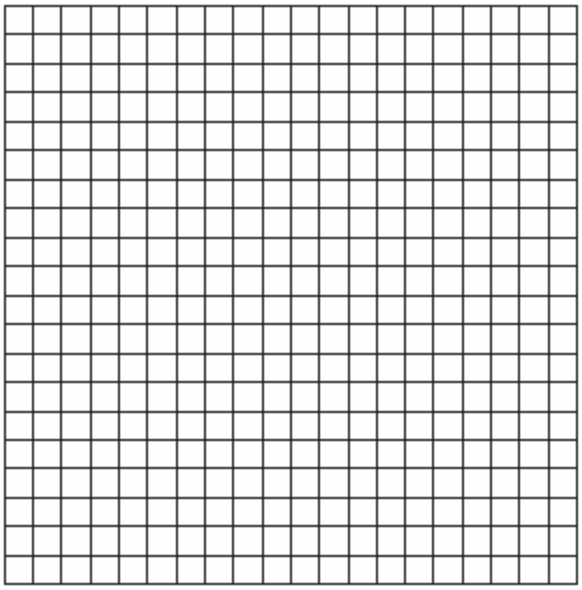

The coordinates of the endpoints of $\overline{AB}$ are A(2,6) and B(4,2). Is the image $\overline{A''B''}$ the same if it is reflected in the x-axis, then dilated by $\frac{1}{2}$ as the image is if it is dilated by $\frac{1}{2}$, then reflected in the x-axis? Justify your answer.

REFLECTIONS

584.

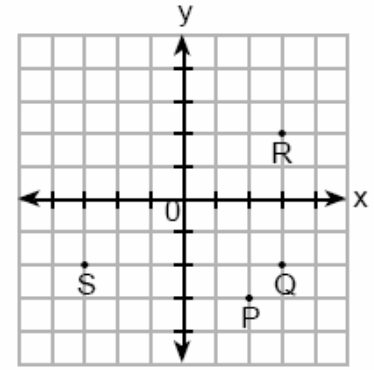

If x = -3 and y = 2, which point on the accompanying graph represents (-x,-y)?

[A] P [B] Q [C] S [D] R

585. What is the image of point (-3,-1) under a reflection in the origin?

[A] (3, 1) [B] (-1, -3)

[C] (-3, 1) [D] (1, 3)

586. When the point (2,-5) is reflected in the x-axis, what are the coordinates of its image?

[A] (5, 2) [B] (2, 5)

[C] (-5, 2) [D] (-2, 5)

587.

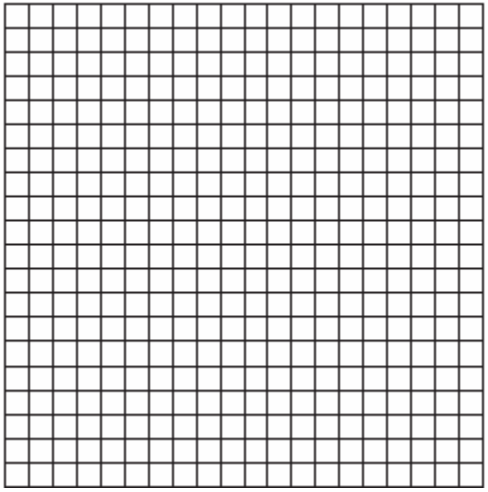

Triangle SUN has coordinates S(0,6), U(3,5), and N(3,0). On the accompanying grid, draw and label ΔSUN. Then, graph and state the coordinates of $\Delta S'U'N'$, the image of ΔSUN after a reflection in the y-axis.

588.

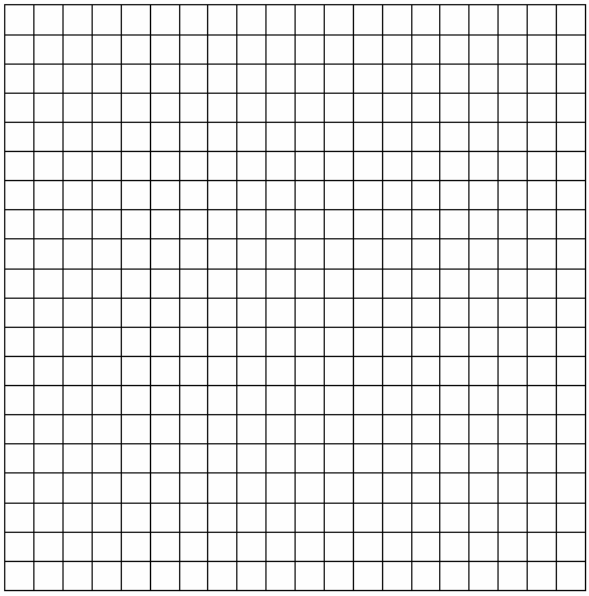

The coordinates of the endpoints of $\overline{AB}$ are A(0,2) and B(4,6). Graph and state the coordinates of A' and B', the images of A and B after $\overline{AB}$ is reflected in the x-axis.

589.

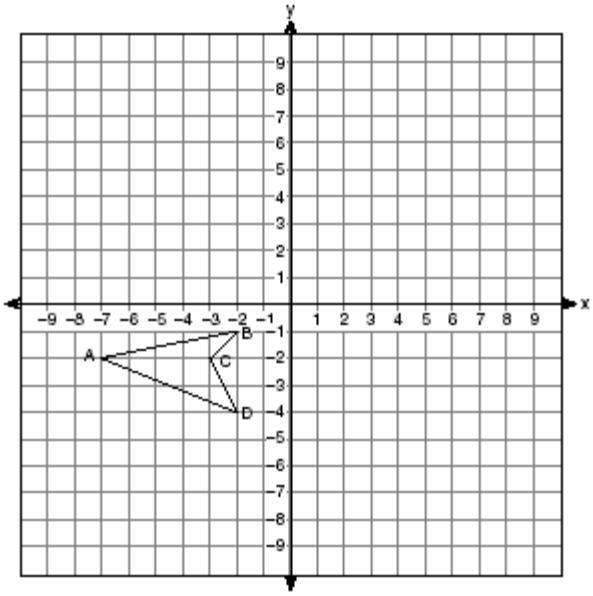

On the accompanying set of axes, draw the reflection of ABCD in the *y*-axis. Label and state the coordinates of the reflected figure.

TRANSFORMATIONS

590.

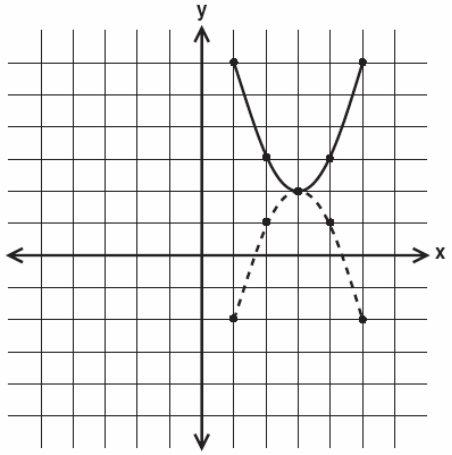

In the accompanying diagram, which transformation changes the solid-line parabola to the dotted-line parabola?

[A] line reflection, only

[B] translation [C] rotation, only

[D] line reflection or rotation

591. Which transformation does not always produce an image that is congruent to the original figure?

[A] rotation [B] translation

[C] dilation [D] reflection

592.

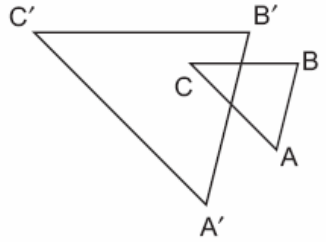

In the accompanying diagram, ΔABC is similar to but not congruent to $\Delta A'B'C'$. Which transformation is represented by $\Delta A'B'C'$?

[A] rotation [B] translation

[C] dilation [D] reflection

593.

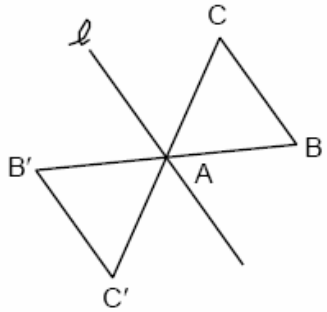

The transformation of ΔABC to $\Delta AB'C'$ is shown in the accompanying diagram.

This transformation is an example of a

[A] line reflection in point ℓ

[B] rotation about point A

[C] translation [D] dilation

594.

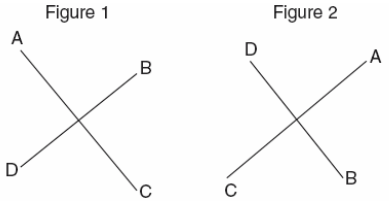

The accompanying diagram shows a transformation.

Which transformation performed on figure 1 resulted in figure 2?

[A] reflection [B] translation

[C] rotation [D] dilation

595.

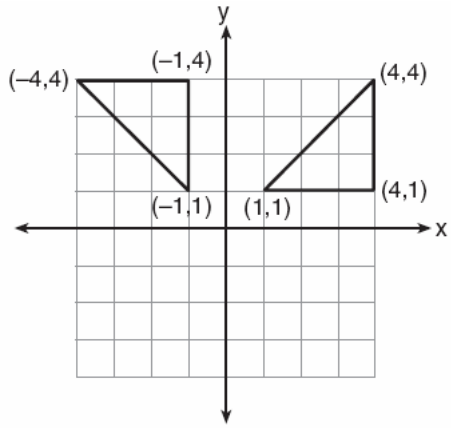

Which type of transformation is illustrated in the accompanying diagram?

[A] translation [B] rotation

[C] dilation [D] reflection

596.

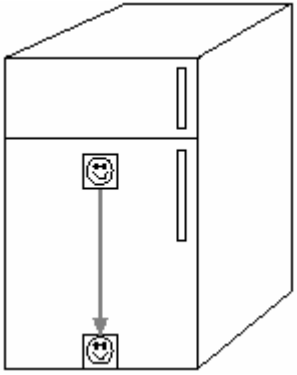

A picture held by a magnet to a refrigerator slides to the bottom of the refrigerator, as shown in the accompanying diagram.

This change of position is an example of a

[A] translation [B] reflection

[C] dilation [D] rotation

SYMMETRY

597. Which letter has point symmetry?

[A] H [B] W [C] A [D] B

598. Which letter below has point symmetry, but does not have line symmetry?

[A] X [B] H [C] S [D] T

599. Which letter below has point symmetry, but does not have line symmetry?

[A] H [B] A [C] E [D] N

600. Which shape does *not* have rotational symmetry?

[A] regular pentagon [B] square

[C] circle [D] trapezoid

601. Which graph is symmetric with respect to the y-axis?

[A]

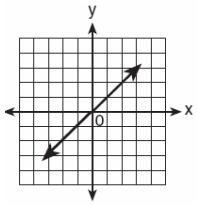

[B]

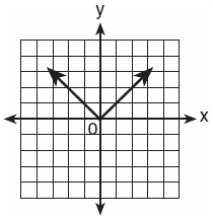

[C]

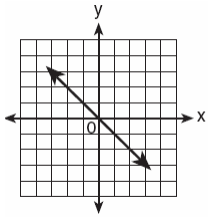

[D]

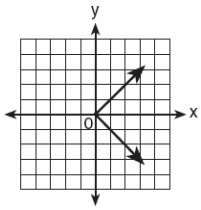

602. Helen is using a capital H in an art design. The H has

[A] only two points of symmetry

[B] two lines of symmetry and two points of symmetry

[C] two lines of symmetry and only one point of symmetry

[D] only one line of symmetry

603. Which diagram shows a dotted line that is *not* a line of symmetry?

[A] 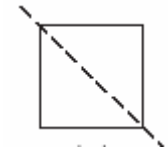

[B] 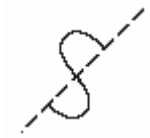

[C] 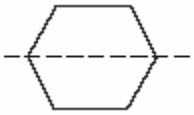

[D] 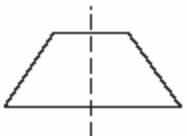

604. Which geometric figure has one and only one line of symmetry?

[A] 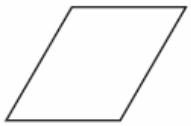
Rhombus

[B] 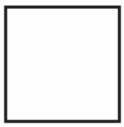
Square

[C] 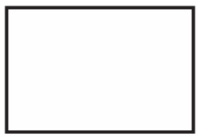
Rectangle

[D] 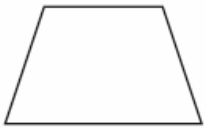
Isosceles trapezoid

605.

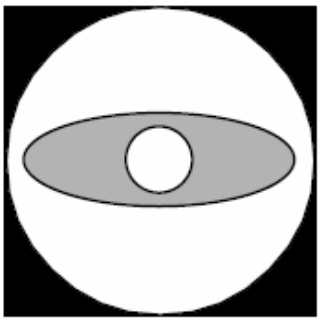

Draw all the symmetry lines on the accompanying figure.

LOGIC

REASONING

606. What is the smallest integer greater than 1 that is both the square of an integer and the cube of an integer?

[A] 36 [B] 9 [C] 64 [D] 8

607. Stan was trying to guess Melanie's age. She told him her age was an even number and a multiple of three. What could be Melanie's age?

[A] 10 [B] 12 [C] 15 [D] 16

608. Seth is thinking of a number between 20 and 30. The number is prime and not more than 2 away from a perfect square. What is the number?

609. Frank, George, and Hernando are a plumber, a cabinet maker, and an electrician, though not necessarily in that order. Each can do all work appropriate to his own field, but no work in other fields. Frank was not able to install a new electric line in his home. Hernando was not able to make cabinets. George is also a building contractor who hired one of the other people to do his electrical work. Which statement must be true?

[A] George is a cabinet maker.

[B] Hernando is an electrician.

[C] Frank is a plumber.

[D] Frank is an electrician.

610. John, Dan, Karen, and Beth went to a costume ball. They chose to go as Anthony and Cleopatra, and Romeo and Juliet. John got the costumes for Romeo and Cleopatra, but not his own costume. Dan saw the costumes for Juliet and himself. Karen went as Anthony. Beth drove two of her friends, who were dressed as Anthony and Cleopatra, to the ball. What costume did John wear?

611. At a school costume party, seven girls wore masks and nine boys did not. If there were 15 boys at the party and 20 students did not wear masks, what was the total number of students at the party?

[A] 33 [B] 42 [C] 35 [D] 30

612. Mary says, "The number I am thinking of is divisible by 2 or it is divisible by 3." Mary's statement is false if the number she is thinking of is

[A] 15 [B] 6 [C] 8 [D] 11

613. Given the true statements: "Jason goes shopping or he goes to the movies" and "Jason does not go to the movies." Which statement must also be true?

[A] Jason does not go shopping.

[B] Jason does not go shopping and he does not go to the movies.

[C] Jason goes shopping.

[D] Jason stays home.

614. The statement "x is *not* the square of an integer and x is a multiple of 3" is true when x is equal to

[A] 36 [B] 18 [C] 9 [D] 32

615. The statement "If x is divisible by 8, then it is divisible by 6" is false if x equals

[A] 32 [B] 14 [C] 48 [D] 6

616. The statement "If x is prime, then it is odd" is false when x equals

[A] 1 [B] 4 [C] 2 [D] 3

617. Given the true statement "John is not handsome" and the false statement "John is handsome or smart." Determine the truth value for the statement "John is smart."

618. Bob and Ray are describing the same number. Bob says, "The number is a positive even integer less than or equal to 20." Ray says, "The number is divisible by 4." If Bob's statement is true and Ray's statement is false, what are all the possible numbers?

619. Mark says, "The number I see is odd." Jan says, "That same number is prime." The teacher says, "Mark is correct or Jan is correct." Some integers would make the teacher's statement true while other integers would make it false. Give and explain one example of when the teacher's statement is true. Give and explain one example of when the teacher's statement is false.

CONTRAPOSITIVE

620. What is the contrapositive of the statement "If I study, then I pass the test"?

[A] If I pass the test, then I study.

[B] I pass the test if I study.

[C] If I do not pass the test, then I do not study.

[D] If I do not study, then I do not pass the test.

621. Which statement is logically equivalent to "If it is Saturday, then I am not in school"?

[A] If it is not Saturday, then I am in school.

[B] If I am in school, then it is not Saturday.

[C] If it is Saturday, then I am in school.

[D] If I am not in school, then it is Saturday.

622. Which statement is logically equivalent to "If a triangle is an isosceles triangle, then it has two congruent sides"?

[A] If a triangle does not have two congruent sides, then it is not an isosceles triangle.

[B] If a triangle is not an isosceles triangle, then it has two congruent sides.

[C] If a triangle is an isosceles triangle, then it does not have two congruent sides.

[D] If a triangle does not have two congruent sides, then it is an isosceles triangle.

623. Which statement is logically equivalent to "If I did not eat, then I am hungry"?

[A] If I am not hungry, then I did eat.

[B] If I am hungry, then I did eat.

[C] If I am not hungry, then I did not eat.

[D] If I did not eat, then I am not hungry.

624. Which statement is logically equivalent to "If I eat, then I live"?

[A] I live if and only if I eat.

[B] If I do not live, then I do not eat.

[C] If I eat, then I do not live.

[D] If I live, then I eat.

625. Which statement is logically equivalent to "If the team has a good pitcher, then the team has a good season"?

[A] If the team has a good season, then the team has a good pitcher.

[B] The team has a good pitcher and the team does not have a good season.

[C] If the team does not have a good pitcher, then the team does not have a good season.

[D] If the team does not have a good season, then the team does not have a good pitcher.

626. Given the true statement: "If a person is eligible to vote, then that person is a citizen." Which statement must also be true?

[A] Morgan has never voted; therefore, he is not a citizen.

[B] Marie is not eligible to vote; therefore, she is not a citizen.

[C] Kayla is not a citizen; therefore, she is not eligible to vote.

[D] Juan is a citizen; therefore, he is eligible to vote.

627. Which statement is logically equivalent to the statement "If you are an elephant, then you do not forget"?

[A] If you are an elephant, then you forget.

[B] If you do not forget, then you are an elephant.

[C] If you do not forget, then you are not an elephant.

[D] If you forget, then you are not an elephant.

CONVERSE

628. Which statement is the converse of "If the sum of two angles is 180°, then the angles are supplementary"?

[A] If the sum of two angles is not 180°, then the angles are not supplementary.

[B] If the sum of two angles is not 180°, then the angles are supplementary.

[C] If two angles are not supplementary, then their sum is not 180°.

[D] If two angles are supplementary, then their sum is 180°.

629. What is the converse of the statement "If it is sunny, I will go swimming"?

[A] I will go swimming if and only if it is sunny.

[B] If it is not sunny, I will not go swimming.

[C] If I do not go swimming, then it is not sunny.

[D] If I go swimming, it is sunny.

630. Which statement is the converse of "If it is a 300 ZX, then it is a car"?

[A] If it is not a car, then it is not a 300 ZX.

[B] If it is a car, then it is not a 300 ZX.

[C] If it is a car, then it is a 300 ZX.

[D] If it is not a 300 ZX, then it is not a car.

631. What is true about the statement "If two angles are right angles, the angles have equal measure " and its converse "If two angles have equal measure then the two angles are right angles"?

[A] Both the statement and its converse are false.

[B] The statement is true but its converse is false.

[C] The statement is false but its converse is true.

[D] Both the statement and its converse are true.

632. Given the statement: "If two sides of a triangle are congruent, then the angles opposite these sides are congruent."

Given the converse of the statement: "If two angles of a triangle are congruent, then the sides opposite these angles are congruent."

What is true about this statement and its converse?

[A] Both the statement and its converse are true.

[B] The statement is false but its converse is true.

[C] Neither the statement nor its converse is true.

[D] The statement is true but its converse is false.

633. What is the converse of the statement "If it is Sunday, then I do not go to school"?

[A] If it is not Sunday, then I go to school.

[B] If I do not go to school, then it is Sunday.

[C] If it is not Sunday, then I do not go to school.

[D] If I go to school, then it is not Sunday.

634. Given the statement: "If two lines are cut by a transversal so that the corresponding angles are congruent, then the lines are parallel." What is true about the statement and its converse?

[A] The statement and its converse are both false.

[B] The statement and its converse are both true.

[C] The statement is false, but its converse is true.

[D] The statement is true, but its converse is false.

INVERSE

635. What is the inverse of the statement "If Mike did his homework, then he will pass this test"?

[A] If Mike did not do his homework, then he will not pass this test.

[B] If Mike does not pass this test, then he did not do his homework.

[C] If Mike passes this test, then he did his homework.

[D] If Mike does not pass this test, then he only did half his homework.

636. What is the inverse of the statement "If Julie works hard, then she succeeds"?

[A] If Julie succeeds, then she works hard.

[B] If Julie does not work hard, then she does not succeed.

[C] If Julie works hard, then she does not succeed.

[D] If Julie does not succeed, then she does not work hard.

637. What is the inverse of the statement "If it is sunny, I will play baseball"?

[A] If it is not sunny, I will not play baseball.

[B] If I do not play baseball, then it is not sunny.

[C] If I play baseball, then it is sunny.

[D] I will play baseball if and only if it is sunny.

638. What is the inverse of the statement “If I do not buy a ticket, then I do not go to the concert”?

[A] If I go to the concert, then I buy a ticket.

[B] If I buy a ticket, then I go to the concert.

[C] If I buy a ticket, then I do not go to the concert.

[D] If I do not go to the concert, then I do not buy a ticket.

LOCUS

639. The distance between parallel lines ℓ and m is 12 units. Point A is on line ℓ. How many points are equidistant from lines ℓ and m and 8 units from point A.

[A] 1 [B] 4 [C] 2 [D] 3

640. In the coordinate plane, what is the total number of points 5 units from the origin and equidistant from both the x- and y-axes?

[A] 0 [B] 1 [C] 2 [D] 4

641. What is the total number of points equidistant from two intersecting straight roads and also 300 feet from the traffic light at the center of the intersection?

[A] 1 [B] 2 [C] 4 [D] 0

642. How many points are equidistant from two parallel lines and also equidistant from two points on one of the lines?

[A] 3 [B] 1 [C] 4 [D] 2

643.

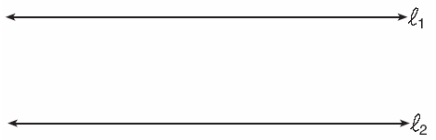

In the accompanying diagram, line ℓ_1 is parallel to line ℓ_2.

Which term describes the locus of all points that are equidistant from line ℓ_1 and ℓ_2?

[A] line [B] point

[C] rectangle [D] circle

644. The locus of points equidistant from two sides of an acute scalene triangle is

[A] a median [B] the third side

[C] an altitude [D] an angle bisector

645. If point P lies on line ℓ, which diagram represents the locus of points 3 centimeters from point P?

[A]

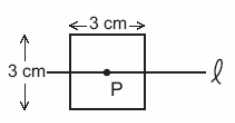

[B]

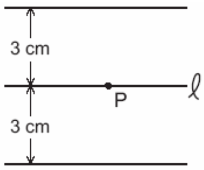

[C]

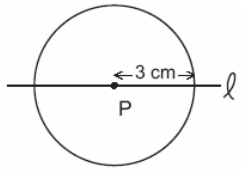

[D]

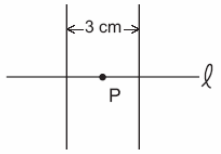

646. A treasure map shows a treasure hidden in a park near a tree and a statue. The map indicates that the tree and the statue are 10 feet apart. The treasure is buried 7 feet from the base of the tree and also 5 feet from the base of the statue. How many places are possible locations for the treasure to be buried? Draw a diagram of the treasure map, and indicate with an X *each* possible location of the treasure.

647.

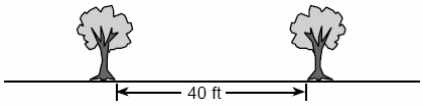

Maria's backyard has two trees that are 40 feet apart, as shown in the accompanying diagram. She wants to place lampposts so that the posts are 30 feet from both of the trees. Draw a sketch to show where the lampposts could be placed in relation to the trees . How many locations for the lampposts are possible?

648.

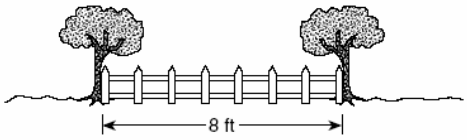

Steve has a treasure map, represented in the accompanying diagram, that shows two trees 8 feet apart and a straight fence connecting them. The map states that treasure is buried 3 feet from the fence and equidistant from the two trees.

a Sketch a diagram to show all the places where the treasure could be buried. Clearly indicate in your diagram where the treasure could be buried.

b What is the distance between the treasure and one of the trees?

649.

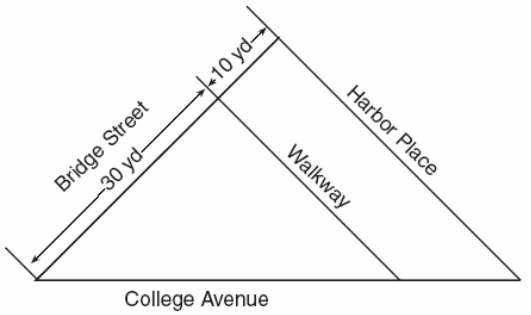

A triangular park is formed by the intersection of three streets, Bridge Street, Harbor Place, and College Avenue, as shown in the accompanying diagram. A walkway parallel to Harbor Place goes through the park. A time capsule has been buried in the park in a location that is equidistant from Bridge Street and College Avenue and 5 yards from the walkway. Indicate on the diagram with an X *each* possible location where the time capsule could be buried.

650. Point P is located on $\overline{AB}$.
a Describe the locus of points that are
(1) 3 units from $\overline{AB}$
(2) 5 units from point P
b How many points satisfy both conditions in part a?